HIGHBROW 05

STANDARD EIGHT 2015

MATHEMATICS

Time: 2 HOURS

READ THESE INSTRUCTIONS CAREFULLY

1. You have been given this question booklet and a separate answer sheet. The question booklet contains 50 questions.
2. Do any necessary rough work in this booklet.
3. When you have chosen your answer, mark it on the **ANSWER SHEET**, not in the question paper.

HOW TO USE THE ANSWER SHEET

4. Use an ordinary pencil only.
5. Make sure that you have written on the answer sheet.

YOUR INDEX NUMBER
YOUR NAME
NAME OF YOUR SCHOOL

6. By drawing a **dark line** inside the correct numbered boxes mark your full Index Number (i.e. School Code Number and the three-figure Candidate's Number) in the grid near the top of the answer sheet.
7. Do not make any marks outside the boxes.
8. Keep your answer sheet as clean as possible and **DO NOT FOLD IT.**
9. For each of the Questions 1 - 50 four answers are given. The answers are lettered A, B, C, D in each case only **ONE** of the four answers is correct. Choose the correct answer.
10. On the answer sheet show the correct answer by drawing a **dark line** inside the box in which the letter you have chosen is written.

Example

In the question Booklet:

39. What is the square root of $2^7/_{81}$?

A. $^9/_{13}$
B. $1^2/_3$
C. $1^4/_9$
D. $1^3/_9$

The correct answer is **C.**

37 [A] [B] [C] [D] 38 [A] [B] [C] [D] 39 [A] [B] [C] [D] 40 [A] [B] [C] [D]

In the set of boxes numbered **39**, the box with letter **C** printed in it is marked.

11. Your **dark line MUST BE** within the box.
12. For each question **ONLY ONE** box is to be marked in each set of four boxes.

This question paper consists of 7 printed pages.

Email: stega.printers@gmail.com

Powered by: www.eeducationgroup.com

1. Write seven million , four hundred and two thousand and five thousands in symbols

A. 7402000.005

B. 7402000.5000

C. 74020005000

D. 7042000.005

2. What is the total value of digit 1 obtained after working out: 0.420714÷ 0.7 ?

A. 0.0001

B. 0.001

C. 0.01

D. 0.1

3. Salat was admitted in Nairobi hospital on 8th June 2012 and discharged on 11th November 2012. For how many days was he in the hospital ?

A. 158

B. 157

C. 156

D. 155

4. What is the sum of the next two numbers in the pattern below? 4, 6, 12, 22, 36,_____, _____

A. 128

B. 134

C. 126

D. 130

5. The table below shows the attendance of pupils in a certain class in one week?

Day	MON	TUE	WED	THUR	FRI
No. Of Pupils	46	41	46	45	42

If the class has 50 pupils altogether, what was the average number of pupils absent during the week?

A. 44

B. 10

C. 6

D. 30

6. The diagonal of a rectangular plot of land measures 150m while the width measure 120m . What is the perimeter of the plot?

A. 540m

B. 90m

C. 480m

D. 420m

7.

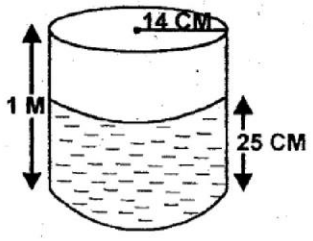

The figure drawn below shows a container filled with water to the level shown. How many **more** decilitres of water are required to fill the container?

A. 462 dl

B. 46200 dl

C. 46.2 dl

D. 154 dl

8. The sum of three consecutive numbers is 84. Find the square of the largest number.

A. 784

B. 841

C. 729

D. 29

9. A bicycle wheel has a radius of 42 cm. If it made 200 revolutions, what distance did it cover in metres?

A. 264m

B. 52800m

C. 24400m

D. 528m

10. An empty pick up weighs 1.6 tonnes. It weighs 8.1 tonnes when loaded with 50kg bags of cement. How many bags of cement are on the lorry?

A. 130

B. 152

C. 150

D. 132

11. Work out:- $\frac{16+24\div 6 \times 12-4}{2 \times 36\div 6}$

A. 4

B. 5

C. $6^1/_3$

D. 64

12. 12 men can do a piece of work in 9 days. How many more men are needed to do the same piece of work in 6 days?

A. 18

B. 7

C. 6

D. 8

13.

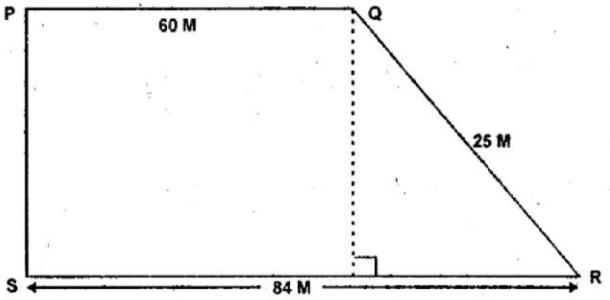

Find the area of the figure below in hectares

A. 0.18 ha

B. 0.504 ha

C. 0.24 ha

D. 0.0504 ha

14. By selling a T.V for sh 27000, a trader makes a 10% loss. At what price should he sell the T.V to make a profit of 10%

A. sh 24300

B. sh 33000

C. sh 30,000

D. sh 29700

15. A section of a road 7.5 km long was drawn on a map. If its length on the map is 5cm, what is the scale used?

A. 1:1500000

B. 1:15000000

C. 1:150000

D. 1:15000

16. The mass of Terry was 120kg. He fell sick and the mass decreased by 10%. A week later it decreased by another 10%. What was his final mass?

A. 96 kg

B. 108 kg

C. 97 kg

D. 97.2 kg

17. Kamunyu left his home at 8.45 am and drove towards a town which was 14.4 km away. He reached the town at 9.05 a.m. What was his average speed in m/s?

A. 12 m/s

B. $1^1/_2$ m/s

C. $12^1/_2$ m/s

D. $10^2/_5$ m/s

18. The height of an isosceles triangle is 7cm. Each of the two equal sides measures 25cm. What is the area of the triangle?

A. $336cm^2$

B. $168cm^2$

C. $84cm^2$

D. $175cm^2$

19.

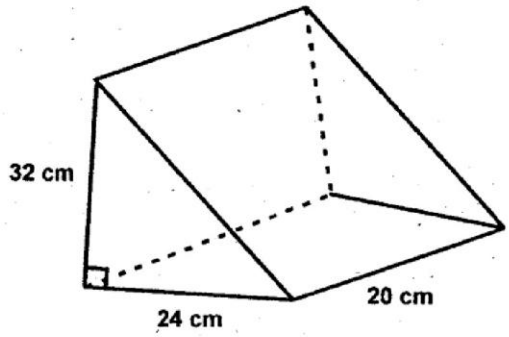

Calculate the total surfae area of the figure below.

A. $2208cm^2$

B. $1248\ cm^2$

C. $2304cm^2$

D. $2688cm^2$

20. A factory packed a total of 18944 packets of washing powder. Out of these, 5048 were $^1/_4$ packets, 4820 were 1kg packets, 4921 were $^1/_2$ kg packets. 2 kg packets were 785 less than 1kg packets while the rest were 5kg packets. How many kg packets were there?

A. 120

B. 1200

C. 18824

D. 3370

21. What is the value of $^3/_5(3^3/_4 + 2^1/_2) - ^3/_8 \div ^1/_4$?

A. $2^1/_4$

B. $14\ ^5/_8$

C. $1^1/_4$

D. $13^1/_2$

22. James borrowed sh 20000 from a bank that charged simple interest at the rate of $12^1/_2$% p.a. If he paid the money after 18 months, how much money did he pay to the bank altogether?

A. sh 3750

B. sh 45000

C. sh 23750

D. sh 23600

23. Ken and John shared some money in the ratio 4:5 respectively. John got sh 36 more than Ken How much money did Ken get?

A. sh 180

B. sh 4

C. sh 144

D. sh 324

24. Draw triangle ABC where AB=7cm, BC=6cm and angle ABC = 70^0. Draw a circle to taouch the verticles of the triangle. What is the diameter of the circle?

A. 6.5 cm

B. 7.6 cm

C. 8.2 cm

D. 5.4 cm

25. Mwakio bought the following items from a shop:-

2 packets of unga @ sh 47.00

2 kg of cooking fat for sh 560

$1^1/_2$ kg of rice @ sh 66.00

2 kg of sugar @ sh 65.00

If she paid the items with a one thousand shilling note how much more should she have added the shopkeeper in order to receive a balanced of sh 200?

A. sh 117

B. sh 883

C. sh 93

D. sh 83

26. Otieno slept at 2130 hrs and woke up at 6.05 a.m the following day. For how long did he sleep?

A. 8hrs 35 min

B. 9hrs 35 min

C. 15 hrs 25 min

D. 3 hrs 25 min

27. Work out the value of K in:

$$\frac{3k + 4}{2} - ^1/_2 = 3$$

A. $^1/_2$

B. 1

C. 4

D. 5

28.

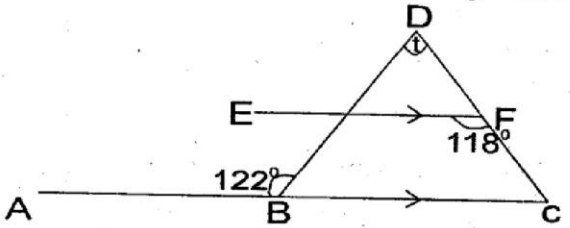

In the figure below, line ABC is a straight line, EF is parallel to BC. Angle DBA=122^0. While angle EFC =118^0. Find the value of the angle marked t.

A. 44^0

B. 60^0

C. 58^0

D. 62^0

29. Which of the following groups of numbers is made up of prime numbers only?

A. 51, 87, 43, 31

B. 97, 91, 79, 67

C. 5, 7, 11, 57

D. 53, 61, 71, 83

30.

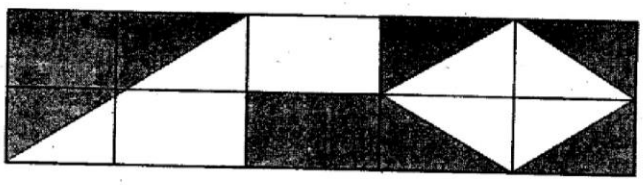

What percentage of the figure below is shaded?

A. 50%

B. 30%

C. 75%

D. 25%

31. Write $3^1/_2$ as a ratio in the simplest form

A. 7:2

B. 2:7

C. 7:200

D. 200:7

32. What is the square root of 0.021904?

A. 1.48

B. 0.148

C. 148

D. 0. 0148

33. What is the value of 43.47 ÷ 6 correct to 2 decimal places?

A. 7.25

B. 7.24

C. 7.20

D. 7.30

34. The angles of a triangle are :4 (p+5^0),10p and 6 (p-5^0). What kind of triangle is it?

A. Right angled

B. Isosceles

C. Equilateral

D. Scalene

35.

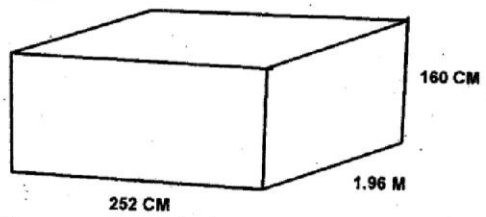

The diagram below is a wooden box used for packing circular tins. The tins have a diameter of 0.28m and a height of 0.4m

How many such tins can be packed in the box?

A. 360

B. 225

C. 522

D. 252

36. The table below shows the sizes of shoes and the number of pairs sold in a shop in one day.

Size of shoe	2	3	4	5	6
No. Of Pairs Sold	8	12	16	22	6

Which size of shoes had the modal size?

A. 6

B. 5

C. 4

D. 22

37. A rope 1584 cm long goes round a cylindrical tank exactly nine times. What is the diameter of the tank?

A. 28cm

B. 72cm

C. 56cm

D.504cm

38.

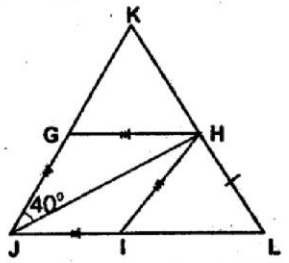

In the figure below GHIJ is a rhombus. Line JH is a diagonal, line HI= line HL while < GJH= 40^0

What is the size of < GKH?

A.60^0

B. 80^0

C. 40^0

D.20^0

39. A farmer harvested 10080 bags of potatoes in 2014. This was a 20% decrease in harvest from the harvest for 2013. How many bags of potatoes had he harvested in 2013?

A. 2016

B. 8064

C.12600

D.12096

40. The hire -purchase price of a bicycle is sh 5400. Ian bought it by paying a deposit of sh 2000. He paid the rest in instalments of sh 340 each starting in the month of May. In which month was the last instalment paid?

A. February

B. December

C. March

D. January

41. $^4/_5$ of a number is 15 more than three-quarter of it. What is the number?

A. 400

B. 100

C.300

D.200

42. Two and half tonnes of sugar was packed in small packets each weighing 500g. How many packets were used?

A. 200

B. 5000

C. 50

D. 500

43. Kariuki's house is 12.6 m long and 9m wide. He is to cover the flour with tiles 18cm by 15 cm each. How many tiles does he need?

A. 4200

B. 2100

C. 420

D. 42

44. The mean age of 54 pupils in a certain class is 13 years. When the mass of their class teacher is included, the mean age becomes $13^2/_5$ years. What is the class teacher's age?

$36 \div 4 + 6 \times 4 \div 2 = ?$

A. 55 yrs

B. $21\frac{1}{2}$ yrs

C. $18\frac{1}{5}$ yrs

D. 35 yrs

45.

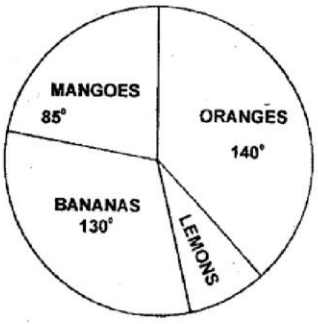

The pie chart below shows the number of fruits that were sold by a cetain grocer in Kigumo market

If the grocer sold 45 lemons, how many **more** oranges than bananas were sold?

A. 165

B. 10

C. 30

D. 90

46. Work out $4t + 4 - t + 2 < 7$

A. $t. > 3$

B. $t < 3$

C. $t < \frac{1}{3}$

D. $t > \frac{1}{3}$

47. Construct triangle ABC in which BC= 9cm and ABC $= 45^0$ and angle BCA $= 60^0$. Measure line AC

A. 5cm

B. 6.6cm

C. 3.3cm

D. 2.9 cm

48. Njoroge spends $\frac{4}{7}$ of his salary on food, $\frac{3}{4}$ of the remainder on rent and the rest on savings. If he saves sh 900, how much does he use on food and rent?

A. sh 7500

B. sh 4800

C. sh 2700

D. sh 8400

49. The temperature of a mass of ice is -14^0c. What will be the reading on the thermometer if there is a rise of 69^0c?

A. 55^0c

B. 83^0c

C. 75^0c

D. 73^0c

50.

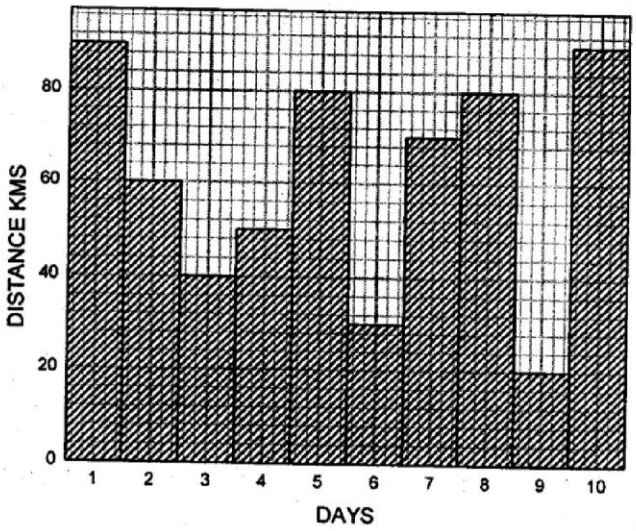

The graph below shows a ten days journey and the distance cycled on each day.

By how many kilometers is the journey made in the last four days more than the journey made in the first four days?

A. 500 km

B. 610 km

C. 400 km

D. 20 km

Study the map of Rapenda Area and answer questions 1 to 7.

RAPENDA AREA

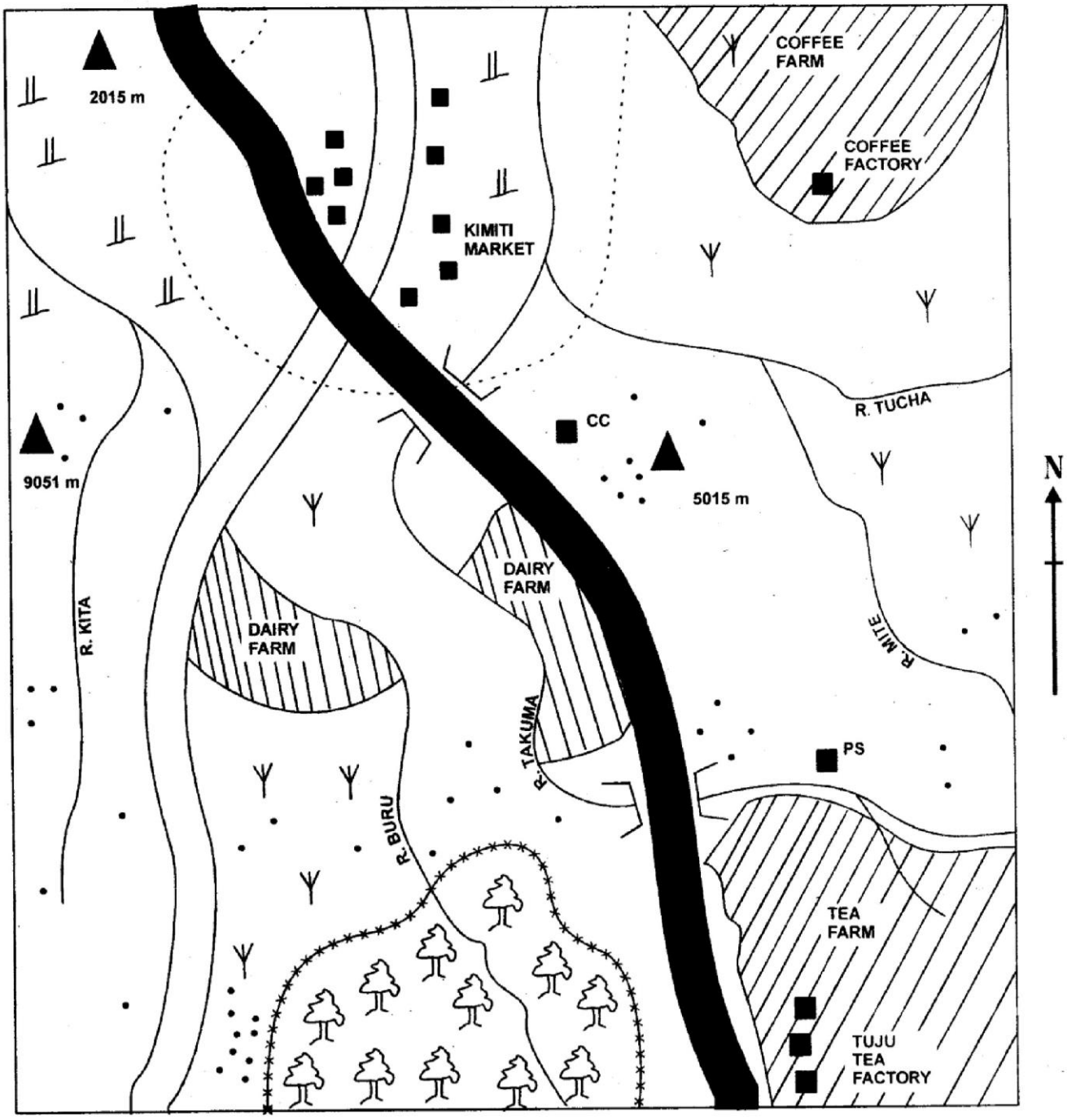

KEY

■	PERMANENT BUILDINGS		FOREST
•	SETTLEMENT	▲	HILL
- - - - -	URBAN COUNCIL		TARMAC ROAD
	FOREST BOUNDARY		MURRAM ROAD
	SCRUB	PS	POLICE STATION
	WOODLAND	CC	CHIEF'S CAMP

1. The highest point in Rapenda area is found to the
A. West
B. North west
C. North East
D. Central

2. What is the direction of the tea factory from Kimiti market?
A. South East
B. South West
C. North East
D. North West

3. The main economic activity in South Eastern part of Rapenda area is?
A. cash crop farming
B. beef farming
C. mining
D. fishing

4. The type of soil in the North Eastern part of Rapenda area is
A. Alluvial
B. Sandy
C. Loamy
D. Volcanic

5. What evidence in the map shows North western part of Rapenda area receives low rainfall?
A. Existence of settlements
B. presence of hills
C. presence of scrub vegetation
D. existence of forests

6. Which one of the following breed of animals are most likely to be found in the dairy farm in Rapenda area?
A. Guernsey
B. Zebu
C. Sahiwal
D. Boran

7. What evidence on the map shows that there is likely to be security in Rapenda area?
A. Chief camp
B. Settlement
C. Police station
D. Rivers

8. Which one of the following communities in Kenya compromise of Highland Nilotes only?

A	B
Turkana Iteso Pokomo	Dawida Ameru Abagusii
C	**D**
Marakwet Sabaot Tugen	Agikuyu Rendile Somalia

9. In which month is the sun in the Southern Hemisphere?
A. March
B. December
C. September
D. June

10. Which one of the following mountains was formed as a result of folding?
A. Mount Elgon
B. Mount kilimanjaro
C. Ruwenzori mountains
D. Cape Ranges

11. Which one of the following rivers does NOT form a boundary between two countries?
A. River Zambezi
B. River Kagera
C. River Tana
D. River Ruvuma

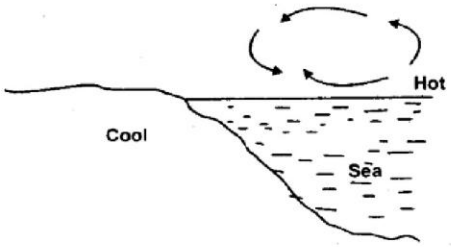

Study the diagram below and use it to answer questions 12

12. The diagram above illustrates the formation of a
A. Land breeze
B. Sea breeze
C. Ocean cool currents
D. Warm ocean currents

13. Which one of the following African countries was the last to attain independence?
A. Ghana
B. Zimbabwe
C. Kenya
D. Tanzania

14. French beans are exported from Kenya to the markets in Britain mainly through
A. water transport
B. air transport
C. railway transport
D. road transport

15. Which one of the following groups of commodities did the Maasai obtain from the Akamba during the pre-colonial days?
A. red ochre and skins
B. hoes and grains
C. milk and honey
D. wood carvings and grains

16. In Kenya external enemies are prevented from entry by
A. National Youth Service
B. Prisons Department
C. National Police
D. Kenya Defence Forces

17. The process that formed most mountains in Eastern Africa is ?
A. Faulting
B. Folding
C. Volcanicity
D. Erosion

18. Among the Ameru, people who were initiated together formed
A. a clan
B. a sub- tribe
C. a generation
D. an age set

19. The political party that led Ghana to independence was formed in the year _____
A. 1951
B. 1949
C. 1948
D. 1961

20. The cheapest method of preserving fish is by use of
A. salt
B. ice
C. fire
D. sun

21. Sheet erosion can best be controlled by
A. crop rotation
B. mulching
C. planting grass
D. building gabbions

22. Which one of the following cash crops is commonly grown in South Sudan?
A. cloves
B. cocoa
C. sugar cane
D. tea

23. Which one of the following statements is true about beef farming in Kenya? Beef farmers
A. carry it along the river Tana valley
B. use natural pasture to feed their animals

C. A sling and two stones
D. A sling and one stone

67. King Solomon was against God's will by
A. signing treaties with foreign countries
B. marrying many wives
C. building the Temple of God
D. allowing the worship of foreign gods in Israel

68. Which main lesson do we learn from the incidence when Gideon went to fight Midianites with only 300 men?
A. we should be proud of ourself
B. God works with many people
C. God doesn't work with the number
D. we should depend on our own abilities

69. Who among the following prophets prophesied that Jesus will be born by a virgin lady?
A. Isaiah
B. Micah
C. Ezekiel
D. Jeremiah

70. The main lesson christians learn from the announcement of the birth of Jesus and John the Baptist is that they should
A. be prayerful
B. be humble before God
C. be ready to do God's work
D. Trust in God power

71. King Herod wanted to kill baby Jesus because
A. Jesus was born in a poor Bethlehem
B. Jesus was born in a poor family
C. He feared that Jesus would become famous
D. Feared that Jesus would be a well known person

72. From the parable of the pharisees and the tax collector christians learns to
A. be persistent in prayer
B. be prayerful
C. use their wealth wisely
D. be humble and genuine when praying

73. The son of man is the Lord of the Sabbath. (Luke 6:5) These words were spoken by Jesus when He
A. calmed the storm
B. healed a paralysed man
C. visited Mary and Martha at Bethany
D. healed a woman with the flow of blood

74. Jesus turned water into wine at Cana of Galilee mainly because
A. he was told by His mother
B. people were hungry
C. he had started his ministry
D. he wanted to be famous

75. The main reason why Jesus was rejected by the Jewish people was
A. eating with unclean hands
B. He mixed freely with sinners
C. He healed on the Sabbath
D. He claimed to be Messiah

76. Jesus asked his disciples to pray on Mt Olive because he wanted them to
A. stay awake
B. avoid falling into temptation
C. save him from his enemies
D. go with him to Pilate

77. The disciples received the Holy spirit on the day of the Pentecost, at _____
A. Galilee
B. Jerusalem
C. Judea
D. Bethlehem

78. During the stoning of Stephen, _____ approved his death
A. Paul and Silas
B. Barnabas

C. Saul
D. Jews

79. During the conversion of Saul, the persecuter, he was on his way to _____
A. Jerusalem
B. Damascus
C. Jericho
D. Mesopotamia

80. According to St Paul's teaching, a christian should love his wife as much as:
A. Christ loved the church
B. He loves his friend
C. His wife loves him
D. Christ loves the world

81. In Traditional African Communities, people showed that God is holy mainly by
A punishing offenders
B. worshipping him
C. telling stories about Him
D. obeying religious specialists

82. Which one of the following teachings from the creation stories is found in both Christians and Traditional African Communities? Human beings
A. were created on the Sixth day
B. were created in the image of God
C. should take care of creation
D. are God

83. Shedding blood during initiation in some Traditional African Communities meant
A. strong and healthy
B. being ready to lead
C. being separated
D. being united to the ancestors

84. The main reason why people shared things in Traditional African Communities was because they wanted to
A. become famous
B. show concern
C. show unity
D. obey ancestors

85. Which of the following activities by Christians today is an example of the gifts of holy spirit?
A. reading the bible
B. collecting offerings
C. cleaning the church
D. singing in the choir

86. As Christians, which one of the following is the best advice to a person living with HIV/AIDS?
A. Avoid sharing food
B. Do not donate blood
C. Do not greet others
D. Avoid sitting close to others

87. Boaz, a standard seven pupil finds two Std three pupils fighting on their way home. As a christian, what should Boaz do?
A. stop them from fighting
B. leave them fighting
C. report to the teacher
D. tell them to go home

88. Carol your friend is given money to buy a pen but she plans to buy sweets instead. As a christian, what is the best advice to give her?
A. buy sweets and share
B. buy sweets another time
C. share the money with the friends
D. follow the instructions given

89. Okoyo a class 6 pupil finds out that his friend Emondo has not been doing her morning duties. As a christian, what should Okoyo do about it?
A. report to class teacher
B. report her to her parents
C. tell her to be responsible
D. do the work for her

90. The main reason why christian missionaries came to Kenya was to
A. introduce Western Education
B. stop slave trade
C. spread the word of God
D. stop female circumcision

C. uses fodder crops mainly to feed their livestock
D. own small pieces of land

24. In Kenya, parliamentary sessions are officially opened by
A. The speaker of the National Assembly
B. The speaker of the senate
C. The clerk of the senate
D. The head of the state

25. The largest inland port in Eastern Africa is _____
A. Mombasa
B. Dare salaam
C. Kisumu
D. Bukoba

26. For one to qualify to vie for membership of the County Assembly, one must be
A. Twenty one years and above
B. Eighteen years and above
C. Thirty five years and below
D. Fifty five years and below

27. Which one of the following factors influence the climate of a place?
A. High population
B. Food crops
C. Prevailing winds
D. Permanent rivers

28. The main function of the school commitee in Kenya's public primary schools is to
A. employ all the teachers
B. promote hard working teachers
C. expel indisciplined learners
D. maintain the tradition of the school

29. The Nandi rebellion in Kenya was led by
A. Lenana
B. Samoei
C. Kimnyole
D. Mukite

30. Which one of the following is a characteristic of Mediteranean climate of Africa?
A. The area receives rainfall in Summer
B. The area receives rainfall in Winter
C. The area has high temperatures all the year round
D. A lot of rain falls in the afternoon

31. If the time in Kajiado 60°E is 3.00 am, what is the longitude of Masaka if the time there is 1.00am?

A. 15°E
B. 15°W
C. 30°E
D. 30 W

32. Which one of the following is a responsibility of children in a home?
A. playing all the time
B. caring for the parents
C. providing the basic family needs
D. Helping in the house chores

33. Which one of the following countries in Africa is not a member of COMESA?
A. Malawi
B. Tanzania
C. Uganda
D. Ethiopia

34.

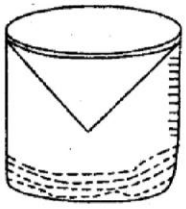

The diagram below shows a weather measuring instrument

The instrument shown is marked in units called
A. Millilitres
B. Millimeters
C. Litres

D. Degrees celcius

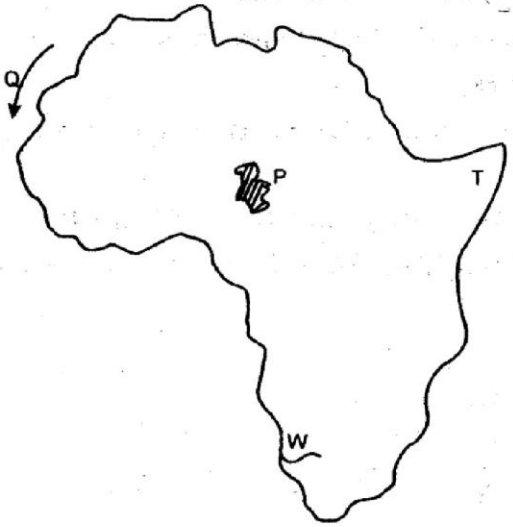

Use the map of Africa below to answer questions 35 to 38

35. The true statement about the lake marked P is that
A. it is the source of river Nile
B. it is found in the floor of the Rift Valley
C. it is a home of flamingoes
D. it was formed through down warping

36. The ocean current marked Q
A. causes high rainfall in the North Western part of Africa
B. raises temperature in the mediterranean lands
C. is a cool ocean current
D. is a warm ocean current

37. Which one of the following types of climate is experienced in the area marked T?
A. Mediterranean climate
B. Desert climate
C. Equatorial climate
D. Savana climate

38. The river marked W is
A. Limpopo
B. Zambezi
C. Orange
D. Cunene

39. Which one of the following horticultural crops is mainly grown for export in the Mwea Tebere irrigation scheme?
A. Onions
B. French beans
C. Pineapple
D. Tomatoes

40. The lake Victoria basin in Eastern Africa have high population density because
A. the soils are fertile
B. there is enough land for settlements
C. there is reliable rainfall
D. there is a warm climate

41. The main reason why bananas are widely grown in Central Uganda is that it is
A. grown as a fodder crop
B. the people's staple food
C. exported to earn foreign exchange
D. cheap to produce

42. The main source of revenue for the National Government in Kenya is
A. income tax
B. loan
C. Excise duty
D. grants

43. Which one of the following courts in Kenya is the lowest?
A. High court
B. Supreme court
C. Court of appeal
D. Chief Magistrates Court

44.

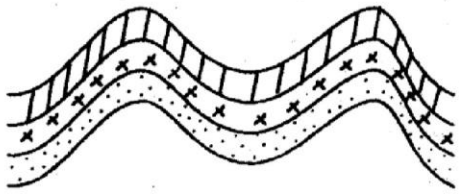

The diagram below represents a type of a mountain.

The type of mountain represented in the diagram above was formed as a result of

A. Erosion

B. Faulting

C. Folding

D. Volcanicity

45. Which one of the following statements about a clan in the Maasai traditional society is true?

A. They were founded by women

B. They were formed by people who were initiated almost at the same time

C. They were made up of famous rain makers

D. They created kinship in the society

46. Which one of the following factors mainly determines the location of a cement manufacturing industry?

A. nearness to raw material

B. nearness to the market

C. availability of transport

D. availabilty of labour

47. Which one of the following is NOT a contribution of minerals to the economy of Kenya?

A. Provides employment

B. Leads to growth of towns

C. Leads to growth of slums

D. Leads to provision of good transport and communication

48. A duty performed by the Ameru council of elders during the pre colonial period was

A. leading hunting expeditions

B. controlling trade

C. distributing land to clan members

D. organising marriage ceremonies

49. Which one of the following factors mainly explains why the Marakwet migrated from their original homeland into Kenya?

A. population pressure

B. search for pasture

C. search for fertile lands

D. spirit of adventure

50. Which one of the following is elected to represent a county in the legislative arm of government?

A. member of parliament

B. governor

C. member of county assembly

D. senator

51. Which one of the following methods is used to mine Soda ash in Lake Magadi in Kenya

A. deep shaft method

B. evaporation

C. dredging

D. open cast

52. Which among the following crops was introduced by the Europeans into Kenya?

A. millet

B. tea

C. sorghum

D. arrow roots

53. The type of soil erosion commonly experienced on flat ground is _____

A. splash erosion

B. gulley erosion

C. rill erosion

D. sheet erosion

54. Which one of the following Africa Traditional Societies lived in small group of families before the coming of the Europeans?

A. The San

B. The Khoikhoi

C. Soninke

D. Abawanga

55. The method of colonial administration used by the portuguese in Mozambique was

A. direct rule
B. paternalism
C. indirect rule
D. assimilation

56. Trees with numerous climbing plants is a characteristic of natural vegetation found in the
A. Savana climate
B. Mediterranean climate
C. Equatorial climate
D. Mountain climate

57. Who among the following African traditional leaders resisted the establishement of German Colonial rule?
A. Lewanika
B. Chief Mkwawa
C. Koitalel
D. Kabaka Mwanga

58. Which one of the following leaders was a founder member of the East African Community in 1967?
A. Hail Sellassie
B. Julius Nyerere
C. Daniel Moi
D. Oginga Odinga

59. Which one of the following national government officers mainly explains the policy of the government to the citizens?
A. Police officer
B. Attorney General
C. Assistant county commissioner
D. Prison officer

60. The main tourist attraction in Zimbabwe are
A. Shona ruins
B. Gedi ruins
C. Great pyramids
D. Sandy beaches

SECTION A
CHRISTIAN RELIGIOUS EDUCATION

61. From Genesis story of creation, the name 'Eve' means
A. The mother of all human kind
B. unrealiable
C. Man's companion
D. Out of man

62. The main reason why Noah built an ark was to make him able to:-
A. hide his family
B. worship God there
C. fulfil God's wish
D. be righteous and faithful

63. Who among the following people is the father of the jews?
A. Moses
B. Abraham
C. Adam
D. Jacob

64. " I won't, unless you bless me," Jacob answered. "What is your name?" the man asked. "Jacob, "he answered. These words were said to Jacob when he was at
A. Bethel
B. Canaan
C. Desert
D. Peniel

65. God made Israelites to wonder in the wilderness mainly because:-
A. Canaan was very far
B. Israelites were not faithful to God
C. Israelites got tired on their way
D. God wanted to punish them

66. In 1 Samuel 17:40, David killed Goliath using
A. A sling
B. A sling and five stones

SECTION B
ISLAMIC RELIGIOUS EDUCATION

61. Which surah of the Quran promises the prophet (AS) a river in paradise?
A. Maun
B. Quraish
C. Kauthar
D. Fiyl

62. Which angel of Allah (SAW) brought the Quran to the prophet Mohammad (SAW)?
A. Mikail
B. Izrafil
C. Izrail
D. Jibril

63. Which one of the following activities is not associated with Aqiiqah?
A. Praying for the dead
B. Slaughtering an animal
C. Circumcision
D. Naming

64. Who was the wife of Nabii Adam(as)
A. Maryam
B. Hajar
C. Hawa
D. Aisha

65. The mixing of good and bad quality goods is called
A. Ghush
B. Hoarding
C. Interest
D. usury

66. All fardh prayers are compulsory for muslims. the shortest fardh prayer is
A. Asr
B. Dhuhr
C. Fajr
D. Maghrib

67. The attribute of Allah "RAHIM" means
A. Beneficient
B. Merciful
C. Creator
D. Truth

68. In surah Al-Qadr Ruh refers to
A. Malaika
B. Jibril
C. Ridhwan
D. Izrail

69. The verse of throne is found in surah
A. Al-Baqarah
B. Nas
C. Falaq
D. Al-Ikhlas

70. In which month do we have laitalul Qadr?
A. Ramadhan
B. Rajab
C. Swafar
D.Yasin

71. The main source of Islamic law is the
A. Quran
B. Sunnah
C. Hadith
D. Ijma

72. _____ was the first successor to the prophet
A. Abubakar
B. Umar
C. Ali
D. Uthman

73. The attendant of Nabii Musa(AS) was_____
A. Khidhr
B. Harun
C. Yushaa
D. Isa

74. Eid ul Fitri is celebrated in the month of_____
A, Shawwal
B. Rajab
C. Swafar
D. Shaban

75. Which surah is recited in every prayer?
A. Falaq
B. Fatiha
C. An Nas
D. Lahab

76. Who was the first person to receive guidance from God?
A. Adam
B. Yunus
C. Nuh
D. Ibrahim

77. Ashura takes place on the _____ of muharram
A. 1st
B. 10th
C. 27th
D. 25th

78. The attribute mentioned in surah Ikhlas is_____
A. Judge
B. Powerful
C. Forgiving
D. Eternal

79. The prophet preached islam secretly for _____ years
A. 5
B. 4
c. 2
D. 3

80. Which holy book was revealed to Daud
A. Taurat
B. Quran
C. Zabur
D. Inji

81. Abulahab was_____of the prophet
A. An uncle
B. Acousin
C. Father
D. Brother

82. Yathrib is one of the names of the city of_____
A. Mecca
B. Medina
C. Yemen
D. Egypt

83. _____ means the day of clamour
A. Zilzalah
B. Lahab
C. Al- Qaariah
D. Al-kauthar

84. How many goats are slaughtered during the Aqiqa of a baby girl?
A. Two
B. Three
C. One
D. Four

85. The night of power is better than _____ months
A. 100
B. 500
C. 1000
D. 1500

86. The Qibla of muslims is in_____
A. Makka
B. Maedina
C. Palestine
D. Syria

87. The angel who brings rain is called _____
A. Mikail
B. Jibril
C. Ridhwan
D. Israil

88. We ask Allah's protection in surah _____
A.Nasr
B. Falaq
C. Ikhlas
D. Kauthar

89. Tawakul mean _____
A. Fear of Allah
B. Belief in Allah
C. Trust in Allah
D. Pray to Allah

90. Which islamic month come just before Rajab?
A. Jamadhul
B. Shaban
C. Safar
D. Shawal

1. Fertilization in human beings takes place in the?
A. uterus
B. ovary
C. oviduct
D. cervix

2. A patient had the following signs and symptoms:
(i). servere stomachache
(ii). feeling weak and dizzy
(iii). violent vomiting
(iv). Diarrhoea
Which of the following diseases was he suffering from?
A. Malaria
B. Cholera
C. Bilharzia
D. Typhoid

3. Which one of the following simple tools has the position of the load, effort and fulcrum in the same positions as a spade?
A. wheel barrow
B. claw hammer
C. spiral stairs
D. fishing rod

4. Which of the following pairs of liquids can be separated by decanting?
A. Water and spirit
B. Alcohol and water
C. Ink and paraffin
D. Diesel and petrol

5. Which component of air can be used in the preservation of soft drinks?
A. Carbon dioxide
B. Oxygen
C. Rare gases
D. Nitrogen

6. The following are adaptive characteristis of mammals. Which one is NOT?
A. Presence of a horny pad on the upper jaw in some herbivores
B. Shedding off of teeth to allow the permanent ones to grow
C. Presence of diastema in herbivores
D. Molars with ridged surfaces

7.

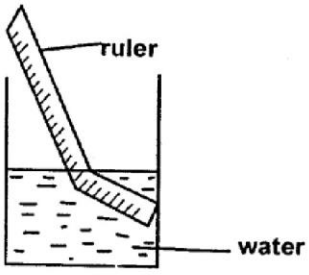

A pupil put a plastic ruler in a glass of water as shown below:

The ruler appeared bent because
A. of refraction of light
B. light does not need a medium of transmission
C. air is heavier than water
D. light is split into several colours

8. Which one of the following is **NOT** a sexually transmitted Infection?
A. Gonorrhoea
B. Syphilis
C. Chancroid
D. Bilharzia

9. Which one of the following shows the correct order of development of a fertilised egg?
A. Zygote ⟶ Foetus ⟶ Embryo ⟶ Baby

B. Embryo → Zygote → Foetus → Baby
C. Zygote → Embryo → Foetus → Baby
D. Foetus → Zygote → Embryo → Baby

10. Which one of the following practices will **NOT** pollute the air?
A. Tobacco smoking
B. Emission from vehicles exhaust pipes
C. Burning vegetation cover
D. Controlling weeds by use of herbicides

11. Which of the following is NOT a sign of unhealthy crops?
A. Stunted growth
B. Low yields
C. Curled leaves
D. Discoloured leaves

12. The **BEST** meal for a lactating mother should be
A. rich in fibre and water only
B. fried and not steamed or boiled
C. more of carbohydrates than proteins
D. rich in calcium and phosphorus

13. Which of the following practises **cannot** help in conserving soil?
A. Ploughing across the contours
B. Planting trees on hilly areas
C. Digging of terraces
D. Applying mulches

14. Which one of the following groups of animals have moist skin, breathe by means of lungs and lays eggs in water?
A. Tilapia, salamander,lizard
B. Frog, newt, toad
C. Chameleon, lizard,trout
D. Spiny-ant eater, tilapia lizard

15. Acid rain is usually formed when rain water mixes with
A. Carbon monoxide and Sulphur monoxide
B. Sulphur monoxide and Carbon monoxide
C. Sulpur dioxide and Carbon dioxide
D. Sulpher dioxide and Carbon monoxide

16. The rollers used when moving a heavy load help in
A. making the load more streamlined
B. reducing the amount of work to be done
C. increasing the surface in contact
D. reducing the force that opposes motion

17. Which one of the following adaptations helps both birds and fish in movement?
A. webbed feet
B. good eye sight
C. streamlined body
D. presence of fins

18.

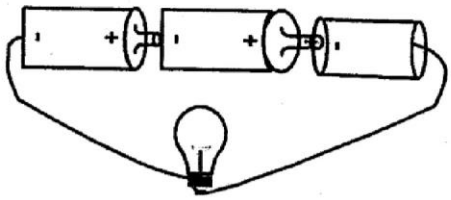

Below is a diagram of a simple circuit

Which one of the following statements is **true** about the circuit?
A. The bulb did not light
B. The bulb lit dimly
C. The bulb blew up
D. The bulb kept blinking

19. Which one of the following is **NOT** advisable while handling electricity?

A. Fitting of lighting arresters on tall buildings

B. Do not overload sockets

C. Switching off lights with dry hands

D. Inserting wires in the sockets

20. Which one of the following is **NOT** a commended way of controlling crop pests?

A. Scaring

B. Hand picking

C. Poisoning

D. Prunning

21. Blood that flows into the right auricle of the heart is carried by the

A. aorta

B. venacava

C. pulmonary artery

D. pulmonary vein

22. A pupil dropped pieces of paper above an open fire. Which of the following statements is **TRUE** about what was observed?

A. The papers fell in the open fire and got burned

B. Convectional currents in the air blew them upwards

C. Radiation of heat carried the papers away

D. The weight of cold air helped in blowing the papers upwards

23. Clouds which have flat bases are also known to be

A. moutainous

B. dark grey

C. rain bearing

D. lying low in the sky

24. Which is the sixth planet in the solar system?

A. Uranus

B. Pluto

C. Neptune

D. Saturn

25. Which one of the following is a social effect of drug abuse?

A. Poor health of the unborn

B. Loss of consciousness

C. Dropping out of school

D. Impaired judgement

26. Which of the following is a disadvantage of friction?

A. Wearing out surfaces

B. Helps in sharpening

C. Makes movement possible

D. Enables us to clean surface

27.

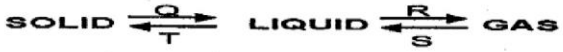

The diagram below shows change of state in matter

Which pair represents proceses that occur due to an increase in temperature?

A. Q and R

B. R and S

C. S and T

D. T and Q

28.

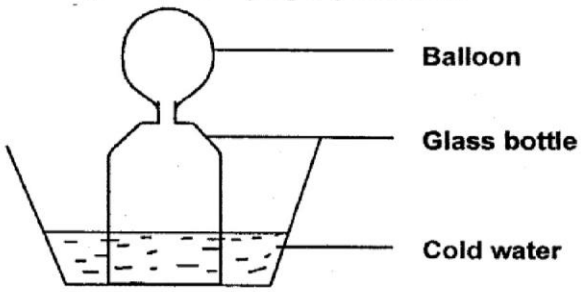

The diagram shows an experiment done to investigate a certain property of matter

Which of the following properties of matter was being investigated?

A. Solids contract on coolings

B. Liquids expand when heated

C. Matter exchanges its state when cooled

D. Gases decrease in volume when cooled

29. Which one of the following livestock parasites affects the brain of sheep?

A. Lungworm

B. Roundworm

C. Liverfluke

D. Tapeworm

30. The following are disadvantages of hard water EXCEPT

A. wasting soap during laundry

B. discolouring the inside of kettles

C. discolouring white garments

D. providing additional minerals to the body

31. Animals depend on plants

A. for protection

B. for manure

C. for support

D. for oxygen

32. Plants that grow in wet areas have all the following adaptations **except**

A. Flexible stems

B. Thin cuticles on the leaves

C. Waxy shiny leaves

D. Folded leaves

33. Which one of the following is the third stage in the process of birth?

A. Widening of the cervix

B. Contraction of the uterine walls

C. Breaking of the amnion sac

D. Release of the after birth

34. To conserve energy by using it sparingly, one should do all the following **except**

A. switch off lights when not in use

B. share transport to the same destination

C. use an improved jiko for cooking

D. construction of smooth road net-work

35. The fall of an object is caused by

A. gravity

B. volume

C. presence

D. mass

36.

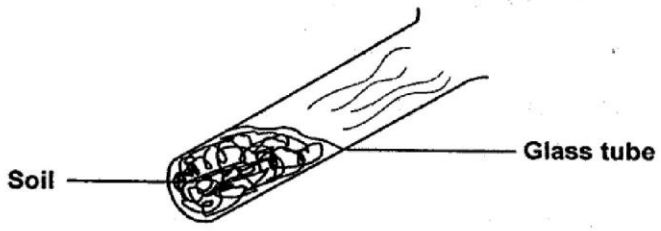

The diagram below represents an investigation on soil

The set up was heated gently for sometime. Which one of the following components of soil was being investigated?

A. Air in soil

B. Living things in soil

C. Organic matter in soil

D. Moisture in soil

37. Which one of the following is NOT a source of electricity?

A. Batteries

B. solar panels

C. bicycle dynamos

D. water dam

38. Which one of the following is NOT a factor influencing soil erosion?

A. Slope of the land

B. Type of soil

C. Amount of rainfall

D. Flowing waters

39. Which one of the following animals does **NOT** reproduce by laying eggs?

A. Shark

B. Salamandar

C. Whale

D. Ostrich

40. Hard water can easily be made soft by

A. adding table salt

B. leaving in the sun to evaporate

C. boiling then leaving to cool down

D. mixing with water from other sources

41.

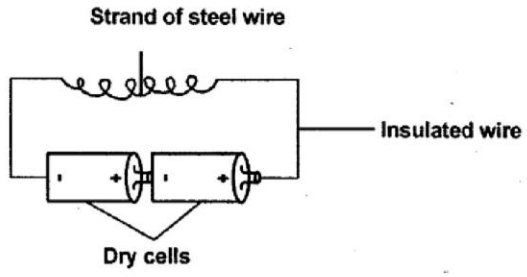

The diagram below represents an investigation on energy.

The pupils must have been investigating

A. transformation of energy in an electromagnet

B. the simple lighting process of a bulb

C. ways of conserving electric energy

D. ways of generating electricity using dry cells

42. A child who easily becomes dizzy, gets tired easily, has white palms and nails should be feed on

A. proteins such as bean and eggs

B. carbohydrates such as cereals

C. foods rich in iron

D. fibre and water to help in digestion of food

43. How many incisors does a child have on the upper jaw?

A. Two

B. Three

C. Four

D. Six

44. Which one of the following is **NOT** a common communicable disease?

A. Tetanus

B. Tuberculosis

C. Malaria

D. Cholera

45. Which of the following components of blood is **correctly** matched with its functions

A. White blood cells - helps in clotting

B. Red blood cells- transports hormones in the body

C. Plasma - transports food nutrients

D. Platelets - transports oxygen in the body

46. An air and a liquid thermometerswere put in the same place on a hot day. Which one of the following shows what happened?

	Air Thermometer	Liquid Thermometer
A.	Level of water rose	Level of water dropped
B.	Level of water dropped	Level of water rose
C.	No change to the level	Level dropped then rose
D.	Level rose then dropped	No changes to the level

47. The following are advantages of using organic manures. Which one is **NOT**? They

A. are bulk to transport

B. improve the soil structure

C. benefit the soil for a long time

D. help to restore the lost nutrients in the soil

48. Which of the following happens last during germination?

A. Growth of the shoot

B. Bursting of testa

C. Growth of the radicle

D. Absorption of water

49. Where does fertilisation take place in green flowering plants?

A.Flowers

B. Stigma

C. Ovules

D. Ovary

50. Which one of the following factors does NOT affect floating and sinking?

A. Shape

B. Size

C. Material

D. Weight

Read the passage below. It contains blank spaces 1-15. Choose the best answer from the choices given.

Recent fire __1__, mostly in Nairobi, have brought back the endless debate __2__ Kenyans disaster preparedness. Since the year __3__, the Kenya National Disaster Operational Centre, says that there have been several fire related cases which have destroyed close to thousands of household __4__. The organisation __5__ coordinates response to disaster confirmed the above.

The Kenya Red Cross __6__ the other hand has documented __7__ fires in the Nairobi surburbs alone. __8__, the body's regional disaster revealed to the media that the number could be __9__ because fires that the immediate community manages to __10__ are never reported, as are their damages.

This month alone, __11__ houses in Watewa area and Kapiti plains have gone up in smoke. The __12__ case has happened twice leaving in __13__ wake two fatalities. Upendo neighbourhood is another on the list of the __14__. Yet quite __15__, people are quick to fault electrical systems. So, what is our level of fighting fires?

1.	A. incidence	B. incidents	C. accidents	D. incedent
2.	A.in	B. for	C. about	D. on
3.	A. began	B. begun	C. had began	D. has begun
4.	A. goods	B. properties	C. property	D.goodies
5.	A. who	B. whose	C. that	D. which
6.	A. in	B. by	C. on	D. as
7.	A. twenty six	B. twenty -six	C. twenty sixth	D. twentysix
8.	A. However	B. Moreover	C. Nevertheless	D. Furthermore
9.	A. more high	B. higher	C. more higher	D. highest
10.	A. put up	B. put on	C. put off	D. put out
11.	A. any	B. enough	C. some	D. most
12.	A. latter	B. later	C. late	D. latest
13.	A. it	B. its'	C. it's	D. its
14.	A. infested	B. affected	C. effected	D. infected
15.	A. rarely	B. hardly	C. seldom	D. often

For questions 16 and 17, choose the correctly punctuated sentence

16. A. Mwatha asked me if I had bought lunch.
B. Mwatha asked, have you bought lunch?.
C. Mwatha asked me "If I had bought lunch?.
D. Mwatha asked me whether bought lunch.

17. A. "Whose pen is this"? he asked.
B. Its a cold day today.
C. Peter and I are good friends.
D. The dog ran into it's kennel.

For questions 18 and 19 choose the correct question tag to complete

18. Let's write neatly, _____?
A. isn't it
B. would we
C. shall we
D. is it

19. Everybody must be responsible, _____?
A. must they
B. must'nt they
C. must not
D. mustn't they

For questions 20 and 21, complete with a suitable ending.

20. Jayden doesn't like sweets _____.
A. either do I
B. neither do I
C. and so am I
D. neither don't I

21. Waihuini likes bananas, _____.
A. do I so
B. I so do
C. so do I
D. me two

For question 22 and 23, choose the word which means the same as the underlined word.

22. Our spelling drill team <u>beat</u> all the other teams.
A. won
B. overcome
C. defeated
D. humiliated

23. The meeting has been <u>deferred</u> due to unavoidable circumstances
A.brought forward
B. cancelled
C. postponed
D. held

For questions 24 and 25, choose the correct word to replace the underlined words.

24. My uncle <u>deals in</u> scarp metal.
A. tackles
B. smuggles
C. herds
D. buys and sells

25. Our vehicle <u>broke down</u> and stalled halfway into the journey.
A. collapsed
B. fainted
C. lost consciousness
D. failed

Read the passage and answer questions 26-38.

It is clear that most of our politicians are not pursuing the public interest and need to be checked. That is why Kenyans should keep close watch and ensure that the new constitution is implemented fully. They must say "NO" in word and deed, to anyone who is trying to sabotage the process. Most importantly, the commission must lead and ensure timely proper implementation of the new laws. It must use its authority boldly to ensure that the progress remains on track. It must safeguard the interest of Kenyans and rid the process of confusion and partisan grandstanding

.

The youth also have a key role to play here as an agent of change. They should come out as a civic voice. The new laws hold a bright future for young people. Therefore their involvement and that of other civil society groups is paramount. Young people must be at the forefront in opposing any attempt by the politicians to sabotage the implementation of the new constitution.

As young people we have the responsibility to push for the realization of the new laws and ensure the change that Kenyans voted for in the referendum is realised. Young people voted overwhelmingly for the new constitution. By doing so, they demonstrated that they were tired of the old order and wanted change. Most Kenyans believe that the new constitution will provide an opportunity for them to forge a better future together if properly implemented, the new constitution provides an opportunity to fight corruption, impunity, ethnicity and poverty which for years have impeded our growth and development.

It should not be lost on us that the process of implementing the new constitution is not the reserve of politicians and parliamentary committees. Kenyans must not relinguish their role and allow the politicians to control the process. Kenyan politicians have vested interest that threaten public good, therefore they cannot be trusted to be committed to the entrenchment of the culture of constitutionalism. A significant number of politicians are beneficiaries of the old order and are afraid that the new constitution dispensation will rob them of the privileges they enjoy.

They must not be given a free hand to cause confusion and derail the implementation of the new constitution. Indeed members of parliament need to realise that they are the people's agents and must therefore do a good job. Politicians have a responsibility to carry out the wishes of their bosses - the citizens. Kenyans want to enjoy the fruits of the new constitution they chose.

26. From the first sentence, it is clear that most politicians
A. are selfish
B. are seeking the public interest
C. are keeping close watch to the public
D. are active in public

27. The words ' need to be checked' means
A. the constitution needs to be checked
B. Kenyans need to be keen on actions of politicians
C. Kenyans need to be aware of the old constitution
D. the politicians should be aware of public actions

28. The word 'sabotage' as used in the passage mean?
A. addressing the process
B. deliberately spoiling
C. implementing fully
D. watch carefully

29. Which one of the following is to lead in the implementation of the new laws?
A. Politicians
B. The constitution
C.The commission
D. The public

30. Three of the following could interfere with the process of implementing the new laws except:
A. partisan grandstanding
B. confusion of parliamentarians
C. safe guarding it by the public
D. sabotage by the leaders

31. Who are the beneficiaries of the full implementation of the new constitution as mentioned in the third paragraph?
A. Civil society groups
B. Youth
C. Parliamentarians
D. Agents

32. Who among the following voted in large numbers for the new constitution according to the passage?
A. Politicians
B. Public
C. The youth
D. Civil society

33. Three of the following can be trusted with the implementation of the new constitution except?
A. Politicians
B. Civil Society
C. Youth
D. Public

34. Who among the following are referred to as the people's agents?
A. Youth
B. Parliamentarians
C. Civil society
D. The government

35. The new constitution will help us fight three of the following EXCEPT
A. inequality
B. sabotage
C. impunity
D. poverty

36. The words overwhelming as used in the passage means
A. quickly
B. full implementation
C. in large numbers
D. sparingly

37. From the passage choosing the new constitution may be referred to as
A. constitutionalism
B. constitutional dispensation
C. constitutional implementation
D. referendum

38. Which of the following would be the best title for the passage?
A. The politicians
B The Kenyan laws
C. The Constitution Implementation
D. The Constitution process

Read the following passage carefully and then answer questions 39 - 50.

A recent expose about a slum in Mombasa whose residents have been exposed to lead poisoning shocked the nation. According to the investigative piece, effluent from a metal refinery in the slums is likely to have affected thousands of people.

Lead is a highly toxic metal which if ingested or inhaled even in small amounts, can cause serious health problems to both children and adults. Children, especially those under six years, are more vulnerable because it leads to slow growth and learning difficulties.

Lead poisoning occurs when the metal builds up in the body, often over a period of months or years. Once in the system, lead is deposited in the bones and teeth. The main sources of lead poisoning are occupational, hobbies and environmental. Occupational exposure comes from construction, steel welding, bridge reconstruction workers, firing range instructors and cleaners, painters, scrap metal recyclers, auto repairers and cable handlers.

Hobbies such as casting bullets or target shooting at firing ranges, lead soldering, auto repair, stained glass making, glazed pottery making and ceramic ware. Lead exposure can occur through inhalation of fumes or dust that is laden with lead residue. Lead can also be ingested through contaminated hands, food, water, clothing and even cigarettes. There are some simple precautions that one can take to protect against lead exposure.

As employers, be responsible for the safety of your workers. As an individual or worker, know contractual arrangement and responsibilities towards your own health. Frequent testing is necessary for those whose occupation may expose them to lead.

Where lead poisoning has been diagnosed the immediate course of action is to discontinue exposure either through protective clothing or if it is a hazard then relocating from the source. Also don't forget that lead particles or dust can be brought into the home via work clothes and equipment. This is called "take home" lead and it can harm anyone who is exposed.

Avoid eating roadside food items as most of these foods are already exposed or contaminated with lead from the fumes from passing vehicles.

39. Where was the expose according to the first sentence? In a
A. city
B. town
C. shanty
D. villages

40. What shocked the nation?
A. poisoning
B. lead emission
C. unusual poisoning
D. a metal refinery

41. The cause of the problem might have been.
A. effluent from a metal refinery
B. dirt in the slums
C. ingesting dirty food
D. hobbies like casting bullets

42. According to the passage when can lead be poisonous?
A. when eaten in small amounts
B. when touched in small amounts
C. when used in small amounts
D. when sprayed in small amounts

43. How does lead affect children under six years?
A. It leads to stunted growth and learning difficulties
B. It leads to learning difficulties only
C. It leads to weak bones
D. It leads to weak teeth

44. Which part of the body is the lead poison deposited?
A. tongue
B. bones
C. skin
D. eyes

45. Which of the following is an environmental source of lead poisoning?
A. Pottery making
B. Painters
C. Dust full of lead fumes
D. Auto-repair

46. The writer advises the following to employees except?
A. frequent testing
B. be responsible for ones health
C. discontinue exposure
D. avoid vehicles

47. The phrase 'take home' as used in the passage implies that
A. one can carry the poison back home via their clothes
B. some gifts employees carry home
C. contaminated foods that we carry home
D. the equipment we use at home is poisonous

48. "..... If it is a hazard then relocating is a solution means
A. to move to a new place
B. to change clothes
C. to change eating habits by avoiding roadside foods
D. to be responsible

49. The synonym for the word 'via' as used in the passage is
A. by
B. with
C. through
D. together

50. The best proverb to summarise the passage above would be
A. Still waters run deep
B. Prevention is better than cure
C. Once bitten twice shy
D. A bird in hand is worth two in the bush

Chagua jibu lifaalo zaidi kujazia mapengo 1-15

Mila na ___1___ zilizopitwa na ___2___ zinafaa kutupiliwa ___3___ na kuzikwa ___4___ kaburi la , ___5___ , ___6___ wa mabinti ni dondo ___7___ katika jamii kadha zinazoishi katika maeneo ___8___ humu nchini. Kusema ___9___ ni jambo la kukera na kukereketa kuona mambo haya yakifanyika katika karne hii

	A	B	C	D
1.	tamasha	tambiko	kafara	tamaduni
2.	njeo	nyakati	saa	wakaa
3.	bali	ndidiya	umbali	mbali
4.	kwa	kwenye	mwenye	katikati
5.	ghafiri	fhafla	mava	mahafali
6.	kukeketwa	kuketa	ukeketaji	ukete
7.	ndogo	ndogu	sugu	kuu
8.	kanie	kauka	kaukau	pane
9.	yakini	mithili	mithaki	yumkini

___10___ wanapopelekwa ___11___ hukutana na kisu cha ___12___ ilihali nao magashi hupelekwa ___13___ ambako hushauriwa na masomo na ___14___ ambao huwafunza kuhusu ___15___ za nyumbani.

	A	B	C	D
10.	wavule	wavuli	wavyele	maghashi
11.	uwanjani	pembeni	unyagoni	jandoni
12.	gariba	ngariba	nyakanguzi	shahibu
13.	nyakanga	unyagoni	kungwini	ufuoni
14.	makungwi	wari	weledi	dalali
15.	marubo	mawazo	ukungo	kunga

16. Jibu kwa maamkuzi sahihi
Profesa Wangari Mathai alipewa mkono wa _____ kwa kushinda tuzo ya Mobel
A. Jahani
B. Tanzia
C. Tahania
D. Faraja

17. Bainisha matumizi ya 'ki'
Kijoka kilikiuma kijiti cha kijumba cha kienyeji.
A. udongo, kielelezi, ngeli
B. ngeli, udongo, kielezi
C. udongo, ngeli, kielezi
D. ngeli, kielezi, udogo

18. Wanawake walioolewa na mume mmoja hivi tana mkemwenza ilhali sisi huwaita
A. mhavile
B. mitara
C. watawa
D. vinyere

19. Kikembe cha fisi ni kikuto nacho cha popo ni
A. kipopo
B. kidue
C. kipura
D. kipongea

20. Semi iliyopigiwa mstari ina maana gani?
Maswali tuliyofanya yalikuwa mswaki
A. yalikuwa mazito
B. yalikosa majibu
C. yalikuwa magumu
D. yalikuwa rahisi

21. Chagua orogha yeneye vivumishi vya sifa ambishi
A. Nadhifu, sita bora
B. Jeme, hariri, kubwa
C. imani, zuri, saba
D. cheka, upendo, safi

22. kanusha sentensi hii: Kusoma kwake kungefaa
A.kusoma kwake kusingefaa
B. kutosoma kwake kusingefaa
C. kusoma kwake hakufai
D. kutosoma kwake kusingefaa

23. Mahali maalum ambapo vyungu na matafali huchomewa huitwaje?
A. meko
B. choto
C. joko
D. jirafu

24. 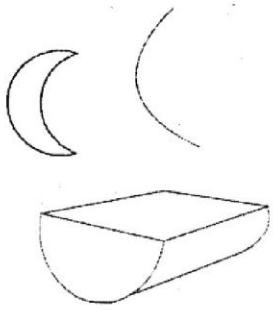
Maumbo hayani
A. haram, kistari, hori
B. haram, tao, mche
C. hilali, tao, kihori
D. hilali, upinde, mche mraba

25. Vidole vya mguu huitwaje?
A. viganja
B. vitanga
C. viano
D. vitengele

26. Ukiona amabari na zinduna I papo
Kivumbishi kilichopigiwa mstari ni kiambishi cha aina gani?
A. kimilikishi
B. kivumishi
C. kihusishi
D. kiwakilishi

27. Wanafunzi walisoma vitabu vichache
maneno yaliyopigwa mistari ni'
A. Nomino, kielezi
B. Kitenzi kivumishi
C. Kitenzi, sifa
D. Kitenzi kivumishi idadi

28. Mtoto ambaye angali tumboni na bado hajazaliwa huitwaje?_____
A. kimwana
B. mwanaserere
C. kiduchu
D. kijusi

29. Chagua sentensi inayoonyesha 'ka' ya kusudi?
A. Alienda msikitini na akasali
B. Alisoma, akalaja kanywa na akalala
C. walikaa, wakaenda zao wakasahaulika
D. Aliadhibiwa na wa wazazi akatoroka

30. Maradhi ya watoto ya kutokuwa na afya njema kutokana na kukosa lishe au chakula bora ni___
A. Surua
B. Unyafuzi
C. ukosadisha
D. Waba

Soma habari hii kisha ujibu maswali 31-40

Mapinduzi yaliyotokea nchini Burundi ambapo jeshi lilitangaza kumpindua Rais Pierr Nkurunziza ni ya kushtua na hata kusikitisha. Lakini kutokana na nia ya kuendelea kukwamilia madaraka, rais huyo aliyetaka kuchaguliwa kwa awamu ya tatu kinyume na katiba ya nchi yake, wanajeshi hawakuwa na budi ila kumwondoa. Bw Nkurunziza alijaribu kujitetea kwamba ingawa katiba ya Burudi inakataza mtu kuwania uraisi zaidi ya vipindi viwili, kipindi cha kwanza alifanya kuteuliwa tu.

Madai yake yaliwakera watu wengi wanaoheshimu demokrasia. Msimamo wa Bw Nkurunziza umeonekana kujitokeza hata humu nchini, ambapo viongozi wamekuwa wakisisitiza kutaka kukwamia maklakani, hata baada ya kuhusishwa katika maovu ya aina mbalimbali. Kwa mfano Raisi Uhuru Kenyatta alipowalilisha orodha ya watu wanaoshukiwa kuhusika na ufisadi, magavana walijitokeza na kutangaza kwamba hawako tayari kujiuzulu.

Walionelea heri wachunguzwe wakiwa mamlakani, huku wakidai kwamba katiba haitoi nafasi ya wao kuchukua hatua kama hiyo. Inavyofahamika ni kuwa mshukiwa yeyote wa ufisadi ambaye alichaguliwa na wananchi anapaswa kukaa kando na kuruhusu uchunguzi usioegemea upande wowote ufanywe. Kuendelea kukaa uongozini na kujipiga kifua kwamba mtu haendi popote kunatoa picha mbaya. Hata kuna wakati baadhi ya wanasiasa humu nchini walisikika wakisema ni heri wafe kuliko kujiuzulu.

Tunapojifunza kutokana na ukaidi wa Bw Nkurunziza, tunamwomba Rais Uhuru Kenyatta na viongozi wengine wa Afrika Mashariki wanaokutana nchini Tanzania, wamshauri ajivue mamlaka na kukubali uamuzi wa jeshi la nchi yake.

Burundi inafahamika kwa historia ya mwaka 1993 ambapo rais wake Melchior Ndadaye alikumbana na jaribio la kupinduliwa na alipokaidi hatua ya jeshi, akauawa.

31. Rais Nkurunziza alipinduliwa, hivi ni kusema kuwa?

A. alijiondoa uongozini

B. alingatuliwa kutoka mamlakani

C. alijingatua kutoka uongozini

D. alikaidi mapinduzi

32. Sababu za kupinduliwa kwa rais huyu ni?_____

A. ukosefu wa utawala bora

B. kutaka kuendelea kuongoza katika awamu ya pili

C. kukosa kusitisha uongozi uongozi wake baada ya awamu zake kuisha

D. kukosa kukithi haja za watu wake

33. Kiongozi huyu Nkurunziza anajitetea kwa madai kuwa?

A. hakupewa muda wa kutosha

B. muda wake haukuwa umeisha

C. alikuwa kiongozi wa kudumu

D. katika awamu ya kwanza aliteuliwa

34. Viongozi humu nchini wana mazoea gani?

A. ya kwamia uongozini

B. kukubali kushindwa

C. kutokwania uongozini

D. ya uongozi mzuri

35. Kulingana na habari hii Magarana walionelea ni heri?

A. wajiondoe katika kazi

B. wafungiliwe mashtaka

C. wachunguzwe wakiwa mamlakani

D. wasichunguzwe wala kushtakiwa

36. Semi kujipiga kifure ina maana ya? _____.

A. kujipendelea zaidi

B. kujidai mbele za watu

C. kutishia maisha

D. kuwa na gere

37. Kisawe cha neneo ufisadi kinahusisha haya ytoe isipokuwa?

A. Chirimiri

B. Chauchau

C. Utapeli

D. Kuzuka mbuyu

38. Raisi Nkurunziza aliondolewa mamlakani na nani?

A. Wananchi wake

B. viongozi ambao walimchukia

C. wananjeshi wa nchi jirani

D. wanajeshi wa nchi aliyoongoza

39. Swala la viongozi pupinduliwa nchini Burundi

A. halijawahi kutokea kamwe

B. hutokea mara kwa mara

C.lime wahi kutokea tena hapo awali

D. huwa ni jambo la kawaida

40. Habari hii inaelezea kuhusu

A. Raisi wa Burundi

B. Historia ya inchi ya Burundi

C. Viongozi wa kiimla nchini Burundi

D. Mapinduzi ya serikali ya Burundi

Soma habari hii kisha ujibu maswali 41-50

Pamoja na hadhi na umaarufu wa kiswahili, bado lugha hii inakumbana na matatizo makubwa ya dhana na matumizi sahihi. Bado kuna baadhi ya watu wanaonasibisha Kiswahili na dini ya Kiislamu na hili limekuwa ni tatizo kubwa miongoni mwa watuiaji wake. Pia kuna upinzani mkubwa kutoka katika lugha ambazo zimekwisha kujitanua katika dunia kama vile Kiingerza, Kifaransa, Kihispania, Kijerumani, Kichina, Kireno na Kiarabu. Watumiaji au watu wenye asili ya lugha hizo wanakipiga vita Kiswahili wakihofia kuwa wasipofanya hivyo kitazimeza lugha zao.

Kudharauliwa kwa lugha ya Kiswahili na kupigiwa chapuo kwa lugha za kigeni kwamba ndizo pekee zinazofaa kutumiwa katika shughuli mbalimbali za kiuchumi kwa kuwa zina hadhi ni changamoto kubwa. Kuna kasumba mbaya na mtazamo hasi kuhusu Kiswahili ambao unawafanya Wakenya kukitukuza na kushabikia zaidi Kiingereza ni sawa na lugha nyingine tu. Huku tukichunguza nafasi ya Kiswahili katika mfumo wa elimu nchini Kenya, ni vyema tukumbuke kuwa mfumo wa elimu wa nchi yoyote inayotegemea lugha ya kigeni hasa lugha ya waliokuwa watawala wao wa kikoloni huendeleza maadili ya kigeni na utegemezi.

Ingawa kwa sababu ya utandawazi, lugha huathiriana duniani kote, lugha za kigeni katika mfumo wa elimu hunuia kuendeleza mila na desturi za kigeni ambazo nyingi yazo haziambatani wala kulingana na matarajio na mahitaji ya kimaendeleo ya nchi kama ya kenya. Kwa hivyo, ni muhimu kwa wataalamu, watafiti na wasomi wa lugha ya Kiswahili kujaribu kuipa nafasi inayostahiki lugha hii katika mfumo wetu wa elimu. Njia mojawapo ya kufanikisha malengo ya elimu katika nchi yoyote ile iwayo.

Kucheleweshwa kwa maamuzi ya sera ya kukipa hadhi Kiswahili kuwa lugha ya kufundishia na lugha funzwa inayotahiniwa katika nyanja zote za elimu ni pigo kubwa linalorudisha nyuma maendeleo ya Kiswahili. hali ya Wakenya kuwa nyuma katika kufanya tafiti mbalimbali kuhusu vipengele muhimu vya fasihi na isimu katika Kiswahili ili kuona ni jinsi gani tunaweza kufunguka kiakili na kufahamu umuhimu wa kuwa na lugha ya Kiswahili ni pingamizi nyingine. Uchumi mdogo wa nchi yetu

41. Kwa mujibu wa makala haya Kiswahili kinakumbwa na matatizo makubwa ya?
A. lugha nyingi pinzani
B. mawazo kuhusu matumizi sahili
C. waja wanaotumia lugha kivolaya
D. lugha za msimba

42. Watu wengi husababisha lugha ya Kiswahili na?
A. lugha ya kiarabu
B. lugha za kibantu
C: dini ya kiislamu
D. wafuasi wa dini ya kiislamu

43. Lugha duniani ambazo tayari zimekwisha jitamua ni zote hizi isipokuwa?
A. kifaranja
B. kihabeshi
C. kijerumani
D. kireno

44. Wanaokipinga Kiswahili ni wale ambao?
A. hawakielewi Kiswahili
B. wanao lazimika kuzungumza lugha hii
C. wasioelewa sheria na kanuni zake
D. wenye kiherehere kuwa lugha zao zitamezwa

45. Mtazamo hasi kuhusu Kiswahili ni?
A. ule wenye dhana aali
B. ule wenye dhana mbi
C. usio na dhana mbaya
D. husiano unaoleweka na wengi

46. Lugha ya kigeni katika mfumo wa elimu
A. husaidia wengine katika nchi ile
B. huboresha elimu kwa wakazi
C. huendeleza mila na desturi za ughaibuni
D. huleta maendeleo ya kielimu

47. Ni kina nani wanaoshauriwa na mwandishi kuhusika katika kukipa Kiswahili nafasi inayostahiki?
A. wenyeji, wageni na wakoloni
B. watafiti, wageni na wenyeji
C. watalamu, watafiti na wasomi
D. wasomi, wageni na wazalendo

48. Kiswahili hutumika katika shughuli hizi zote isipokuwa?
A. kuimba wimbo wa taifa
B. bungeni
C. mahakamani
D. katika somo la kingenge

49. Mwandishi analalamika kuwa wakenya hawafanyi nini kuhusiana na lugha?
A. hawafanyi utafiti
B. hawakizungumzi Kiswahili
C. huchanganya lugha ya Kiswahili na za Kigeni
D. hukibaronga Kiswahili

50. Makala haya yameeleza kuhusu
A. Lugha rasmi duniani
B. Lugha za Kigeni
C. Uwezekano wa kiswahili kutwezwa
D. Nafasi ya lugha ya Kiswahili nchini na ulimwenguni

Below is an ending of a story. Complete it in your own words and make it as interesting as possible.

..... I learnt that truly hardwork pays.

Andika insha itakayomalizia kwa maneno haya.

.....kwa kweli huo ulikuwa moto wa kuotea mbali.

STEGA HIGHBROW 05

KCPE FIFTH TRIAL

STD 8 MARKING SCHEME 2015

ENGLISH		KISWAHILI		MATHS		SCIENCE		SOCIAL STUDIES			I.R.E
1. B	31. B	1. D	31. B	1. A	31. C	1. C	31. D	1. A	31. C	61. D	61. C
2. D	32. C	2. D	32. C	2. B	32. B	2. B	32. D	2. A	32. D	62. C	62. D
3. A	33. A	3. D	33. D	3. C	33. A	3. D	33. C	3. A	33. B	63. B	63. A
4. A	34. B	4. B	34. A	4. D	34. D	4. C	34. C	4. D	34. B	64. D	64. C
5. C	35. B	5. B	35. C	5. C	35. D	5. A	35. A	5. C	35. D	65. B	65. A
6. C	36. C	6. A	36. B	6. D	36. B	6. B	36. C	6. A	36. C	66. D	66. C
7. B	37. D	7. C	37. C	7. A	37. C	7. A	37. D	7. C	37. B	67. D	67. B
8. A	38. C	8. A	38. C	8. B	38. D	8. D	38. D	8. C	38. C	68. C	68. B
9. B	39. C	9. A	39. C	9. D	39. C	9. C	39. C	9. B	39. B	69. A	69. A
10. D	40. C	10. B	40. D	10. A	40. A	10. C	40. C	10. D	40. C	70. B	70. A
11. C	41. A	11. D	41. B	11. B	41. C	11. B	41. B	11. C	41. B	71. D	71. A
12. A	42. A	12. B	42. C	12. C	42. B	12. D	42. C	12. A	42. A	72. D	72. A
13. D	43. A	13. B	43. B	13. D	43. A	13. A	43. C	13. B	43. D	73. B	73. C
14. B	44. B	14. A	44. A	14. B	44. D	14. B	44. A	14. B	44. C	74. C	74. A
15. D	45. C	15. D	45. B	15. C	45. D	15. C	45. C	15. D	45. D	75. D	75. B
16. A	46. D	16. C	46. C	16. D	46. C	16. D	46. B	16. D	46. A	76. B	76. A
17. C	47. A	17. C	47. C	17. A	47. B	17. C	47. A	17. C	47. C	77. B	77. B
18. C	48. A	18. A	48. D	18. B	48. A	18. B	48. A	18. D	48. C	78. C	78. D
19. D	49. C	19. D	49. A	19. D	49. A	19. D	49. D	19. B	49. B	79. B	79. D
20. B	50. B	20. D	50. D	20. A	50. D	20. B	50. B	20. D	50. D	80. A	80. C
21. C		21. A		21. A		21. B		21. C	51. C	81. D	81. A
22. C		22. D		22. C		22. B		22. C	52. B	82. C	82. B
23. C		23. C		23. C		23. A		23. B	53. D	83. D	83. C
24. D		24. C		24. B		24. D		24. D	54. A	84. C	84. C
25. D		25. C		25. D		25. C		25. C	55. D	85. D	85. C
26. A		26. C		26. A		26. A		26. B	56. C	86. B	86. A
27. B		27. D		27. B		27. A		27. C	57. B	87. A	87. A
28. B		28. D		28. B		28. D		28. D	58. B	88. D	88. B
29. C		29. A		29. D		29. A		29. B	59. C	89. C	89. C
30. C		30. B		30. A		30. D		30. B	60. A	90. C	90. B

A COMPOSITION MARKING SCHEME

MARKING CRITERION

1. The composition will be assessed according to the following guidelines.
   - The maximum mark will be 40 and the minimum mark 01
   - Does the script show that the candidate can communicate accurately, fluently and imaginatively in English?

Accuracy (8 marks)

a) Correct tenses and agreement of verbs (4 marks) b) Accurate use of vocabulary (4 marks)

(16) c) Following a sequence (4 marks) d) Correct punctuation (4 marks)

Fluency (8 marks)

a) Words in the correct order (4 marks) b) Sentence connection and paragraphs (4 marks)

c) Correct spelling (4 marks) d) Ideas developed in logical sequence (4 marks)

Imagination (8 marks)

a) Unusual but appropriate use of words and phrases (4 marks)

b) Variety of structure (4 marks)

NB: Please, teachers are requested to scrutinize this marking scheme before use, it is worth