Powered by: www.eeducationgroup.com

D.He wanted to be an engineer

37. The writers advice is_____

A.Anybody can drive a big car and lead a good life

B.Most of us from poor families are doomed

C.Unless you help yourself no one can help you more

D.Change can make us rich

38. The best proverb to summarise the above passage is

A.Dishonesty does not pay

B.Where there is a will there is a way

C.Absence make the heart grow fonder

D.Nothing succeeds without success

Read the following passage and answer questions 39-50

Mother tongue is a spice of culture. It blends people together from generation to generation. It is the glue that blends that great grand father to great grandchild. For eons, it has been a Childs first language that which they learnt from their mothers as she crooned and rocked them asleep , a language passed to her too from he parents who learnt it from their parents and on down the family trail. It has been a mark of identity. All people, all nations and all tribes of the world have their languages as birthrights for identity learning and reasoning above a host of other factors. People in a culture are defined by their language. This is what makes a group ethnic and destined from other groups.

Mother tongue also spearheads a cmid's ability to learn other languages. A child acquires verbal skills that are needed in secondary language acquisition. It is also a spring board upon which a child acquires artistic skills, becomes a creative, interactive, social and intelligent. This sets a child free not to become a slave of others by being dependant on them to the level of imitating their culture. Language has functioned as a tool through intangible cultural hard large has been preserved and passed on from generations to another. Our children have a right to know about our shared African-ness

However, something is happening and those age-old gems handed down to us by our ancestors with modernization and mixed marriages beginning to take centre stage. They are slowly but surely being eroded by tide of language confusion. Mother tongue is losing its significance and being taken over by corruption of itself Kiswahili and English in the form of Sheng. Parents in mixed marriages find it a dilemma to teach their children a primary language. This is because a parent has to speak a language they both understand and which in most cases in Kenya are Kiswahili and English. Some parents send their children to rural areas over school holidays hoping that they can learn their local language but their children only acquire a few words which they may forget when schools open.

Children from such marriages grow up without a primary language and due to this this, children might feel isolated. This could result in the children not willing or appreciating their mother tongue since it has not been cultivated in them by their parents. This is a way that jeopardizes the continuity of mother tongue as when children of mixed marriages grow up and marry. Their children will most likely grow up without a primary language and the cycle will continue. Is there need to teach our children their ethnic culture and tradition in a society which the world has become global village or taken them back our indigenous cultures which are so different from others? Would it not divide future generations rather than help bridge ethnic lines, culture and tradition in every society when taught genuinely and with sincere motives which plays a big role in bringing understanding among the people world over? That is why at the united nations general assembly and other major international forums, major languages are used (English, French, German) considering that all languages are based on culture and tradition.

Powered by: www.eeducationgroup.com

THE DIGITAL PROVE NATIONAL K.C.P.E TESTING 2015

"The concept of excellence"

STD 8

DPIS-90201200130

MATHEMATICS

THE NEWLIGHT

Time : 2 Hours

READ THE INSTRUCTIONS CAREFULLY. (Instructions to candidates)

1. You have been given this question booklet and a separate answer sheet. The question booklet contains 50 questions
2. Do any necessary rough work in this booklet
3. When you have chosen your answer, mark it on the ANSWER SHEET, not in this question booklet

HOW TO USE THE ANSWER SHEET

4. Use only an ordinary pencil
5. Make sure that you have written on the answer sheet
   YOUR INDEX NUMBER
   YOUR NAME
   NAME OF YOUR SCHOOL
6. By drawing a dark line inside the correct numbered boxes mark your full Index Number (i.e School Code Number and the three figure Candidate's Number) in the grid near the top of the answer sheet
7. Do not make any marks outside the boxes
8. Keep the sheet as clean as possible and do not fold it
9. For each of the questions 1 - 50 four answers are given. The answers are lettered A,B,C and D. In each case ONE of the four answers is correct. Choose the correct answer
10. On the answer sheet the correct answer is to be shown by drawing a dark line inside the box in which the letter you have chosen is written

Example

In the Question Booklet

39. Find the value of $\frac{7.48}{2.2 \times 0.05}$

A. 6.8 B. 680

C. 68 D. 0.068

The correct answer is C

On the answer sheet

[A] [B] [C] [D] [A] [B] [C] [D] [A] [B] [C] [D] [A] [B] [C] [D]

In the set of boxes numbers 39, the box with the letter C printed in it is marked

11. Your dark line MUST be within the box
12. For each question ONLY ONE box is to be marked in each set of four boxes

This Question Paper consits of 6 printed pages

2015 DIGITAL PROVE INVESTMENT KENYA
Cell: 0716 052 864 / 0724867452
EMAIL :digitalpinvestment@gmail.com

1. What is 799471 rounded off to the nearest hundred thousand?

A. 799000

B. 700000

C. 800471

D. 800000

2. Find the sum of 196 and 172 then divide the result by 1000

A. 303

B. 3.68

C. 0.368

D. 0.0368

3. The scales of a right-angled triangle are (8x -7)cm (4x -8) and (3x +6) cm, if the perimeter is 36cm, find the length of the hypotenuse?

A. 17cm

B. 9cm

C. 12cm

D. 13cm

4. Kimunge tea factory sold 3.5 tonnes of processed tea in the month of January. If the tea was packed in 5kg packets. How many packets were sold?

A. 7000

B. 700

C. 70

D. 170

5. Which number is exactly between 407 and 501.

A. 474

B. 464

C. 484

D. 454

6. what is the approximate height of your classroom door ?

A. 2000cm

B. 20cm

C. 20cm

D. 0.2cm

7. Construct triangle PQR where PQ = 8cm angle PQR = 50° line QR = 6CM. find the measure of line PR.

A. 6.8cm

B. 5.2cm

C. 7.3

D. 6.0cm

8. 70 bananas were put into boxes some boxes had 11 in them and some had 12. How many boxes had 12 of them

A. 6

B. 2

C. 4

D. 3

9. In a hall there are 36 tables .Each table had 12 chairs round it.There were two more extra chairs on 12 tables.If every occupant paid ksh. 25,how much money was collected?

A. sh.4200

B. sh.3600

C. sh.1925

D. sh.14800

10.

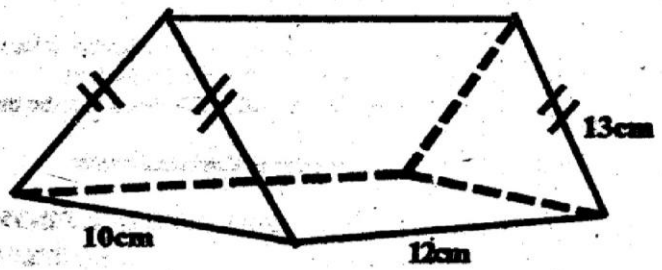

Calculate the surface area of the figure below.

A. 1560cm²

B. 552cm²

C. 492cm²

D. 720cm²

11.

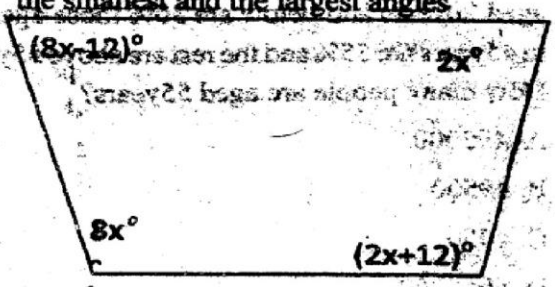

In the figure below find the difference between the smallest and the largest angles

A. 96°

B. 104°

C. 84°

D. 108°

12.

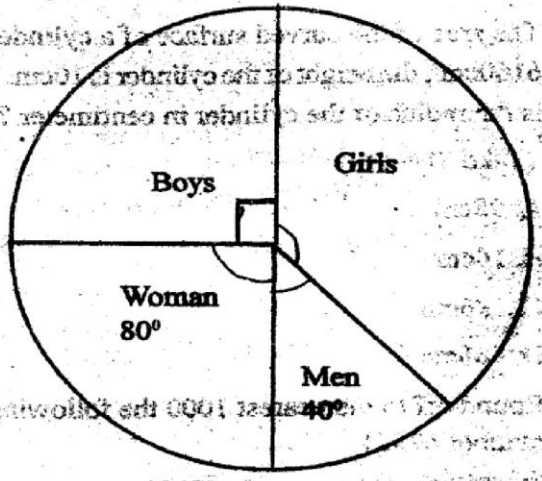

The population of a village is represented by the pie chart below.

If there were 300 Girls ,how many more boys than men were there ?

A.80 B.100

C.50 D.180

13. What is the value of $\frac{3^2(5^2 - 4^2) - 3^2}{4^2 - 2^2}$

A. 36 B. 6

C. 9 D. 3

14.

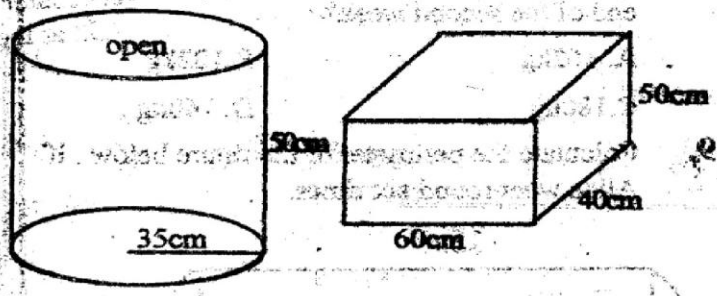

What is the difference in surface area of the two containers shown below?

A. 2450cm² B. 3900cm²

C. 12400cm² D. 14850cm²

15. A sales lady earns a basic salary of shs 17500. For any sale above 50,000, she is given a commission of 2 ½ %. In one month she sold goods worth 650,000. How much was her total earnings that month?

A. Shs 15000

B. Shs 32500

C. Shs 16250

D. Shs 33750

16. Calculate the marked price if Jane paid shs 4500 for a radio after getting a 10% discount

A. Shs 4950

B. Shs 500

C. Shs 45000

D. Shs 5000

17.

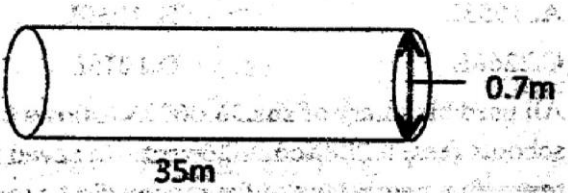

The figure below shows a water pipe of diameter 0.7m and length 35m

Calculate the surface area of the pipe?

A. 53.9m² B. 154m²

C.77m² D. 385m²

Powered by: www.eeducationgroup.com

18. Mohammed weighed 200kg after some sickness his weight decreased by 10%. Two weeks later he lost further 10%. What was his weight at the end of the second week?

A. 162kg B.182kg

C.180kg D. 160kg

19.

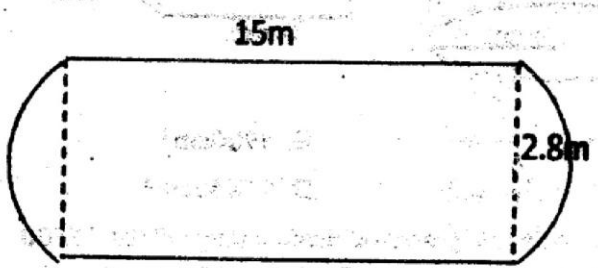

Calculate the perimeter of the figure below . If Alice went round six times.

A. 32.8 B. 232.8m

C.38.8km D. 47.8m

20. Ken's salary increased by $^1/_4$.In what ratio did his salary increase?

A.4:1 B.1:4

C.4:5 D.5:4

21.

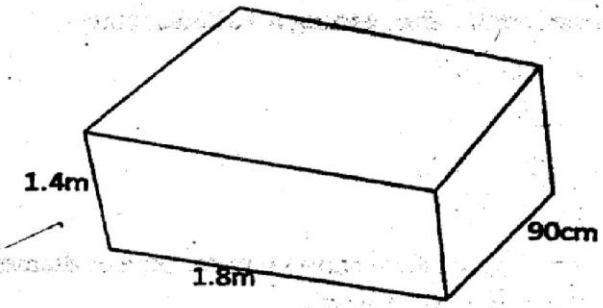

A rectangular tank shown in the figure is filled with water upto 0.75m. how much more water is needed to fill the tank completely in litres.

A. 1053L B. 1250L

C.2268L D.1215L

22. Ali used his salary of shs.36,000 as follows 0.22 schools fees, 0.28 food, 0.36 rent. He saved the rest .What percentage of the money did he save?

A. 0.86%

B. 14%

C.86%

D. 0.14%

23. In a country there are 33,000,000 people. Those aged 20years and below are 30% those aged 21 to 45years are 55% and the rest are above 55years. How many people are aged 55years?

A. 495000

B. 49500

C. 4950

D. 4950000

24. Calculate the perimeter of a square garden whose area is 6724m²

A. 82m

B. 288m

C.328m

D. 72m

25. The area of the curved surface of a cylinder is 6160cm², the height of the cylinder is 10cm. What is the radius of the cylinder in centimeter ?

(Take $\Pi = {}^{22}/_7$)

A. 98cm

B. 14cm

C. 196cm

D. 968cm

26. Round off to the nearest 1000 the following number 67351.

A. 67000 B. 67350

C. 68000 D. 67300

27. Work out $^7/_8$ of ($^4/_5$)+ $^1/_2$) ÷ $^1/_4$

A. $^{97}/_{320}$ B. $2\,^7/_{10}$

C. $4\,^{11}/_{20}$ D. $4\,^4/_5$

28. Find the value of $\sqrt{2^1/_4 \div 2\,^7/_9 \times (^2/_5)^2}$?

A. $9/_{25}$ B. $1\,^1/_9$

C. $1\,^1/_5$ D. $^2/_3$

29. Find the sum of all prime numbers between 20 and 40 ?

A. 159 B.120

C. 146 D. 83

30. Which one of the following groups of the measurements represents the length of a right-angled triangle?

A..7cm, 12cm, 13cm

B.5cm, 4cm, 25cm

C.3cm, 4cm, 25cm

D.12cm, 16cm, 20cm

31. The temperature of milk from a fridge was 20°C below 0°C. It was heated at the rate of 2°C per minutes. What was the reading after a quarter of an hour?

A.30°C

B. 10°C

C. 50°C

D. -35°C

32. In a film show , $^1/_5$ of the attendant were boys while $^1/_4$ were girls.Two fifth of the remainder were men and the rest were women. What fraction of the total attendant were women?

A. $^{11}/_{20}$

B.$^{11}/_{50}$

C. $^3/_{20}$

D. $^{33}/_{100}$

33. 10 men can dig a piece of land in 60hours. How many more men would be required to do the same work in 12 hours?

A. 10

B. 50

C. 40

D. 60

34. A quadrilateral whose area is 960cm² has the same area with a triangle whose height is 30cm. what is the length of the triangle?

A. 32cm

B. 64cm

C.30cm

D. 15cm

35. On a map whose scale is 1:10000 a piece of land is represented by a rectangle measuring 6cm by 4cm. what is the actual size of land in hectares?

A. 24h

B. 240h

C. 2400h

D. 24000h

36. The cash price for a double bed is shs 9600. By hire purchase it would cost 10% more. Jane paid a deposit of shs 4000 and she paid the balance in installments for 7 months. How much was the monthly installments

A. Shs 10400

B. Shs 4000

C. Shs 5600

D. Shs 800

37. Solve the inequality $2X - 7 > 11$.Which set below as the correct pair for the values of X ?

A. 10 and 8

B. 11 and 2

C. 13 and 12

D. 2 and 4

38. A cylindrical tank of radius 35cm has 231000cm³ of water. What is the depth of the water

A. 45cm

B. 60cm

C. 30cm

D. 15cm

39. A speeding car crossed a 60m long bridge in 4 seconds. What was the speed of the car in m/s

A. 90 m/s

B. 150 m/s

C. 32 m/s

D. 15 m/s

40. Grapes costs twice as much per Kg as apples .3Kg of apples and 2 Kg of grapes costs Sh.420 .Find the price of 1 Kg of apples ?

A. sh.120 B. sh. 180

C. sh. 60 D. sh.6

41. What is the next number in the pattern

18, 11, 7, 4 _____

A. 3 B. 2

C. 0 D. 1

42. Atwoli gave $^1/_4$ of a sugarcane,Njoro to $^1/_3$ and $^1/_5$ to nyaboke and remained with 48 cm of the sugarcane .How long was the sugarcane in metres ?

A. 2.21m B. 1.44m

C. 48m D. 0.6m

43. A bicycle wheel has a diameter of 42cm.it makes 100 revolutions. What distance did the wheel cover in cm?

A. 1.76cm B. 17.6cm

C. 176cm D. 17600cm

44. Amina rearranged the digits of the number 56.4218 to form the largest number possible.Which digit will be in thousandths value?

A. 8 B. 4

C. 2 D. 6

45.

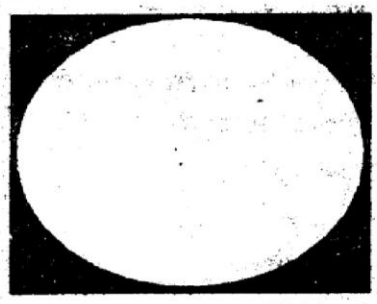

The perimeter of the square below is 80cm.Taking π= 3.14,calculate the area of the shaded region?

A. 400cm² B. 1600cm²

C. 314cm² D. 86cm²

46.

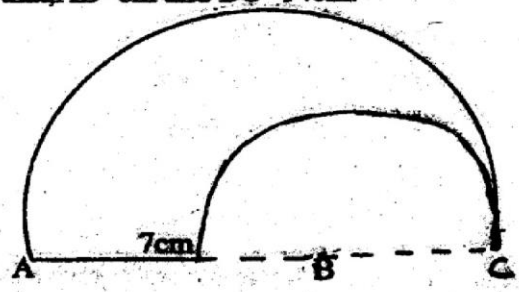

Calculate the perimeter of the figure below, given that,AB=7cm and BC=14cm.

A. 106cm B. 62cm

C. 55cm D. 87cm

47. An architect planned the foundation of a well whose radius was 7m.If he placed pegs at 4m regular intervals, how many pegs were used ?

A.11 B. 12

C. 44 D. 10

48.

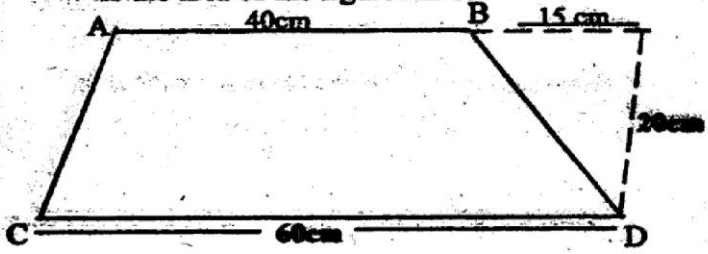

In the figure below AB is parallel to DC . what is the area of the figure ABCD

A. 1000cm² B. 750cm²

C. 1050cm² D. 300cm²

49. Trees were planted at an interval of 2m apart on both sides of a road that stretches 5km. how many trees were planted

A. 2501 B. 5002

C. 5000 D. 2500

50.

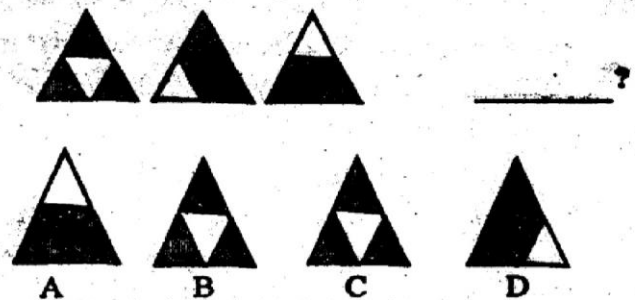

Find the next triangle

1.

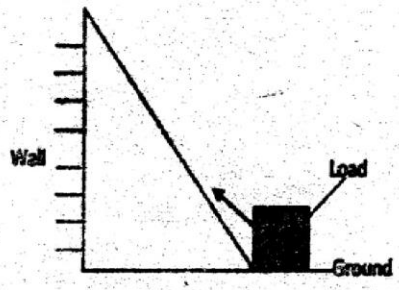

The diagram below is an example of a _____

A. Winch
B. Lever
C. Inclined plane
D. Pulley

2. The last teeth to be shed in young children have
A. One root and chisel shaped
B. Two roots and used for grinding
C. One root and used for tearing
D. Three roots and used for chewing

3. Which of the following is the largest component of blood?
A. Red blood cells
B. Platelets
C. Plasma
D. White blood

4. Which one of the following is not an immediate sign of ill health in livestocks?
A. Loss of weight
B. Rough coat
C. Blood in stool
D. Coughing

5. Which one of the following methods of food preservation does not work by removing water?
A. Drying
B. Smoking
C. Salting
D. Freezing

6.

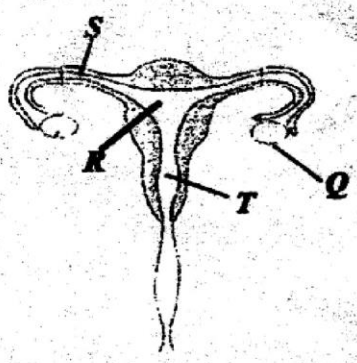

A zygote is formed at place labeled

A. T
B. Q
C. R
D. S

7. Most of water and mineral salts are absorbed in_____
A. Ileum
B. Colon
C. Rectum
D. Stomach

8.

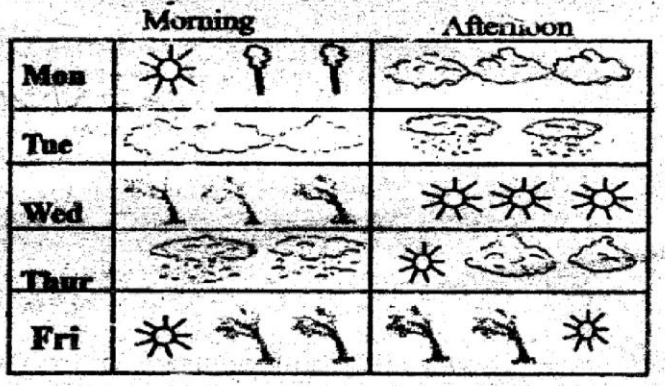

The chart below represents a weather record
Which statement is true about the weather chart

A. Windy morning caused a sunny afternoon
B. Cloudy morning made a cloudy afternoon
C. A rainy morning was followed by a windy afternoon
D. The best day for laundry was Thursday

9. Std 5 pupils put hot water in wooden container, metallic container, plastic container and in polythene paper bag. They tested the temperature of the water after four hours. What was their correct conclusion ?
A. The water in metal container was the hottest
B. The water in plastic container was the coldest
C. Water in the metallic container was the coldest
D. Water in the wooden container had increased in amount

10. Which one of the following levers uses the same principle as pliers?

A.wheelbarrow

B.Crowbar

C.Fishing rod

D.Bottle opener

11.

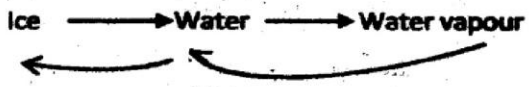

The following processes take place due to changes of temperature in the environment?

The process that represents sweating of the body when it is very hot is _____

A.Ice ⟶ water

B.Water ⟶ water vapour

C.Water ⟶ Vapour water

D.Water ⟶ ice

12. Which statement is true,soil with the very fine particles _____

A.Is good for modeling

B.Has the best drainage

C.Is good for constructing houses

D.Is good for crop like tea and coffee

13. Which one of the following is not a cause of water pollution?

A. Floods

B. Animals wastes

C. Releasing treated sewage in rivers

D. Use of excess farm chemicals

14. The property of soil that is not physical is

A .Fertility

B. Texture

C. Colour

D. Particles

15. Which component of blood is used to transport urea and excess salts in the body?

A. Platelets

B. Red blood cells

C. Plasma

D.White blood cells

16. From which chamber of the human heart is blood pumped to the lungs?

A.Right ventricle

B. Left auricle

C.Left ventricle

D .Right auricle

17. An electrical circuit has the following except?

A.Bulb

B. Plug

C.Wire

D. Source of power

18. Which one of the following consists only substances that have no definite shape but have definite volume?

A.Nitrogen, oxygen, water vapour

B.Stone, kerosene, carbon dioxide

C.Oil, toothpaste, glue

D.Clay, flour, cement

19.

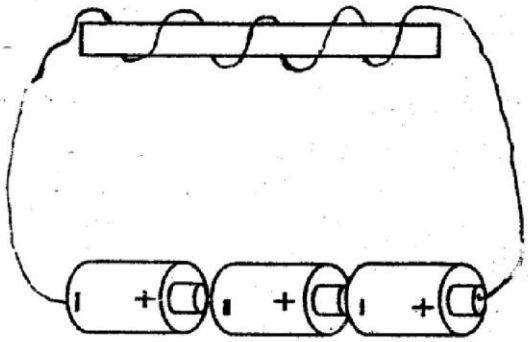

The diagram below shows a circuit that can be used to make a temporary magnet. The energy transformation at P is_____

A.Chemical ⟶ electrical

B.Heat ⟶ magnet

C.Electrical ⟶ chemical

D.Electrical ⟶ magnet

20. The following are safety measures when dealing with electricity except ?

A.Avoid touching switches with wet hands

B.Do not overload sockets

C.Fit a house with lightening arrestor

D.Sockets should not be poked with nails or wires

Powered by: www.eeducationgroup.com

21. Which one of the following pairs of machines belongs to the same group as a ladder?
A.Claw hammer and fishing rod
B.Road winding up a hill and crowbar
C.A screw and a stair case
D.A ramp and coal case

22. The S.T.I that can cause madness and paralysis in severe cases is_____.
A.Syphilis
B.chancroid
C.genital herpes
D.gonorrhoea

23. The stamen of a flower is made up of:
A.style and the ovules
B.stigma and style
C.anthers and the stigma
D.filaments and anthers

24. Which plant below can be classified in the same class with puffballs?
A.Moss
B.Cedar
C.Maize
D.Ringworm

25. The component of air in the atmosphere that is not constant in amount is _____
A.Oxygen
B.Rare gases
C.Water vapour
D.Dust particles

26. Which drug below is classified as one of the narcotic drugs and prohibited in Kenya?
A.Caffeine
B.Cocaine
C.Nicotine
D.Alcohol

27. Which one of the following is an advantage of hard water.
A.Saves soap during washing.
B.Lather easily with soap
C.Suitable for drinking
D.Form scum with soap.

28. Which plant below uses a part of air to manufacture its nutrients?
A.Maize
B.Green grams
C.Coconut
D.Oxalis

29. Somebody diagnosed to have scurvy is advised by the doctor to eat foods like -
A.Beef
B.Green leafy vegetables
C.Cooked bananas
D.Bone soup and milk

30. The force that opposes motion is necessary when ?
A.writing
B.sking
C.engine is working
D.rotating wheelbarrows wheel

31. Pulleys makes work easier because they _____
A.Reduces friction
B.Increase force
C.Use gravity
D.Reduces the weight

32. Which one of the following animals gives birth to a litter?
A.Goat
B.Elephant
C.Lizard
D.Pig

33.

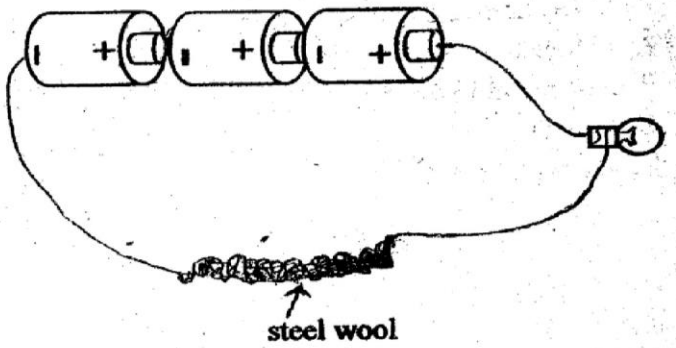

The following experiment was carried out by class 7 pupils. Study it and answer the question 34.

What was the pupil's observation?

A. The bulb lit

B. The steel wool burnt

C. The bulb burnt

D. Current did not move

34. The main reason why a rain gauge funnel is placed 30cm above the ground is_____

A.To collect rain drops

B.To avoid evaporation

C.To be seen clearly

D.To make it firm

35.

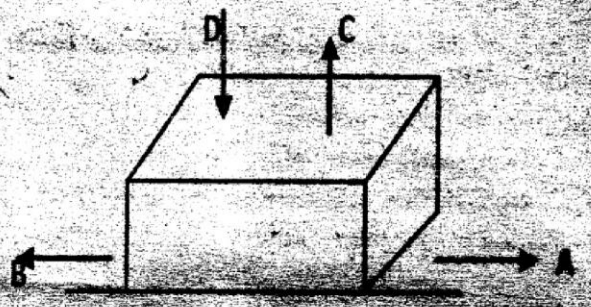

A block of wood was pushed in the direction shown by arrow

Identify the force acting on position B is _____

A.Gravitational force

B.Weight

C.Friction

D.Inertia

36. The gas represented by letter X in the process below is

Water + X $\xrightarrow{\text{Sunlight}}$ Food + Oxygen gas

A.Carbon dioxide

B.Nitrogen

C.Rare gases

D.Sulphur gas

37. When men were digging a pit latrine, they noticed that soil was arranged in layers. This is called

A.capillarity

B.drainage

C.profile

D.texture

38. Which one of the following does not determine the pitch of sound produced by string instruments?

A.Length of wire

B.Force of plucking

C.Tension of the wire

D.Thickness of the wire

39. Which one of the following variables need not be the same when comparing capillarity in different types of soils?

A.Amount of water used

B.Time allowed for the experiment

C.Amount of each type of soil

D.Diameter of the tubes used

40. According to the immunization schedule of an infants, which pair of diseases is immunized against at the age of 9 months after birth?

A.Tuberculosis and polio

B.Tetanus and whooping cough

C.Measles and yellow fever

D.Diphtheria and polio

41. Why do a parachute drops slowly to the grounds?

A.its large surface area is resisted by the air

B.more air passes over it than under it

C.vertical winds hold it up

D.it is lighter than air.

42. Which one of the following is not a cause of water pollution?

A.Floods

B.Human and animal wastes

C.Releasing treated sewage into rivers

D.Uses of excess farm chemicals

43. Which one of the following ways of improving soil fertility will take the longest time for plants to get nutrients?
A.Green Manure
B.Compound fertilizer
C.Farm yard manure
D.Compost manure

44. Which one is the correct order of the planets?
A.Mars, earth, Jupiter, Saturn
B.Earth , mars, Jupiter, Saturn
C.Jupiter, mars, Uranus, earth
D.Earth, Jupiter, mars, Uranus

45. Which one of the following blood vessels is correctly matched with the type of blood they carry?

	With Oxygen	Without oxygen
A.	Aorta	pulmonary vein
B.	Venacava	pulmonary artery
C.	Pulmonary vein	Venacava
D.	Pulmonary artery	Aorta

46. Which of the following is not true about incubation stage of HIV and AIDS?
A. A person can infect others
B. The virus cannot be detected
C. A person looks healthy
D. No visible signs of HIV/AIDS

47. In which one of the following practices is water re-used?
A.Storing water in a tank to use in dry season
B.Using dirty water from the kitchen to water flowers
C.Collecting rain water from roofs for use in the house
D.Turning off taps when not in use

48. Which of the following statements is true about C.A.N fertilizers,_____
A.Is an organic fertilizer
B.Is a compound fertilizer
C.Has more than one major nutrient
D.Has only one major nutrient

49. The following makes work easier by increasing effort distance except ?
A.Screw
B.Ramp
C.Pulley
D.Ladder

50. Which of the following groups contains fibres crops only?
A.Coconut, sisal, cotton
B.Cotton, sunflowers, tea
C.Cotton, coffee, palm trees
D.Sisal, cotton, palm trees

PREP EXAMS AVAILABLE IN ALL THE BOOKSHOPS COUNTRYWIDE

Powered by: www.eeducationgroup.com

Read the Following Passage. It Contains Blank Spaces Numbered 1-15. Choose the Best Answer from the Choices Given

It is easy to_____1_____ about crossing a river. When I look _____2_____ the line on the map_____3_____ represents that river I crossed, I am amazed that _____4_____ a small thing should once have caused ____5_____ such great fear. _____6_____ that day I prepared to enter the river. _____7_____ my gun between my teeth and with a prayer _____8_____ God shipped into the __ 9____ waters. I swam in a wild way of ___10_____ beginner. The _____11_____ was not strong and the water was ____12_____ warm. I seemed to move _____13_____ slowly and I was cold with fear. The middle of the river suddenly _____14_____ and my chest hit against a mild-bend. I thought it was a crocodile and in my confusion the pistol dropped from my mouth and ____15_____

1.A.argue	B.discuss	C.say	D.talk
2.A.at	B.for	C.on	D.over
3.A.when	B.who	C.which	D.those
4.A.such	B.that	C.like	D.so
5.A.my	B.myself	C.me	D.i
6.A.in	B.at	C.on	D.and
7.A.hold	B.held	C.holding	D.took
8.A.in	B.to	C.for	D.with
9.A.madly	B.mild	C.mad	D.muddy
10.A.other	B.a	C.the	D.an
11.A.fountain	B.storm	C.current	D.wind
12.A.moderately	B.moderation	C.moderating	D.moderate
13.A.too	B.quite	C.so	D.very
14.A.shallowed	B.narrowed	C.widened	D.deepened
15.A.escaped	B.disappeared	C.fled	D.vanished

For question 16 to 18 choose the word that means the opposite of the underlined word

16. You cannot find Ngugi's latest novel in the bookshop.

A. recent B. last

C. oldest D. newest

17. They visit their elderly parents frequently.

A. often B. rarely

C. regularly D. soon

18. The driver suddenly halted the vehicle.

A. started B. moved

C. stopped D. drove

For questions 19 and 20 select the word that means the same as the underlined word.

19. Mary has no relatives except an ageing grandparents.

A. only B. besides

C. also D. yet

20. The countries immediate to Sudan will receive relief food.

A. adjacent B. friendly

C. neighbouring D. next

For questions 21 and 22 arrange the sentences to make a sensible paragraph

Powered by: www.eeducationgroup.com

21. i). The rain pounded day and night and everybody thought they won't stop

ii). Mukami gave birth on the way and the baby was named Wambura

iii) When the rain started, Mukami was nine months pregnant

iv) On her delivery day, her friends couldn't cross river Omo

A.ii i iv iii B. iii ii iv i

C. iii ii i iv D. iii i iv ii

22. i) All the pupils kept quite and waited for him to speak

ii) The headteacher stood on a stone at the front of the assembly ground

iii) Good morning, "he said" we shall close the school immediately after lunch"

iv) He swept his eyes across the whole school and cleared his throat

A. ii i vi iii B. iii iv ii i

C. ii iv i iii D. iii ii iv i

For questions 23-25 choose the sentence that means the same as the given one

23. **Had you described the route properly I wouldn't have lost the way.**

A.If you had not described the route well I would have lost the way.

B.It was useless of you to describe the route because I lost the way

C.You described the route clearly but I lost the way

D.I lost the way because you did not describe the route well.

24. Joan is not prouder than her sister.

A.Joan isn't prouder than her sister

B.Her sister is as proud as Joan

C.Joan is prouder than her sister

D.Compared with her sister, Joan isn't proud

25. The old man said, " My son is not in now"

A.My son is not in the old man said

B.The old man cried that his son was in

C.The old man said that his son wasn't in then

D.The old man said that her son wasn't

Read the following passage and answer questions 26-38

I am a fourth child in the family of eight. When I was in class three I learnt that my mother had committed suicide right after I was born. All along I had assumed that my step mother was my birth mother. Life as a step child was difficult. However I had one elder brother who was my role model. He introduced me to drama, debate and scouts. Little did I know that my brother was facing a struggle of his own. He was often sad asking himself why our mother hated us so much that she had to kill herself.

Negative thoughts are like a seed. If you think negatively you will harvest the fruit which will be negative action. By the time he was in form four, my older brother's thoughts depressed him so much that he too committed suicide.

At the same time another tragedy was brewing. As a child I had wanted to be an engineer. I admired the profession because my elder brother was studying engineering. But then he got involved in drugs which affected him to a point that he became maniac depressive and eventually went crazy.

All this happened when I was in form 2 and it affected my studies. Twice I was last in class however during my lowest time I decided that it was up to me to take control of my life. I decided that my life was mine and not my mother's or my brother's. I decided to work hard and live my life in a way that would inspire others. My handwriting used to be awful. I realized that teachers have a lot of papers to mark which means that neatly written papers have higher chances of being read. I did not want to fail because of bad handwriting so I decided to change. From that day on, my marks improved because teachers could read what I wrote. If you can change your handwriting you can change your life. You change your life by making a decision to do so.

TURN OVER

Powered by: www.eeducationgroup.com

I started to put more effort in school and that time I moved from position 42-6th in the class. This earned me an award as the most improved student. I worked extra hard to make sure that I was always in top 5 in class and remained there for the rest of my school life. I passed my exams and joined university to study fine arts. We wish to lead successful lives to drive a big car and live in a good house. Unfortunately, most of us think that because we come from poor families we are doomed unless someone rescues us. The truth is, no one can help you more than you can help yourself. If you want to see things change, it's up to you to take a step and do something and this must start now!

26. From the first paragraph we can conclude that?

A.The writer is the only child

B.The writer caused his mothers death

C.The writer cannot recall how his mother looked like

D.The writer was an orphan

27. "Role model" as used in the passage means

A.Mentor B.One who guides

C.An elder person D.Ring leader

28. The writers step mother must have been?

A.Difficult B.Kind

C.Ruthless D.Considerate

29. According to the second paragraph what made the writers brother always sad?

A.His mothers death

B.Self guilt

C.A struggle of his own

D.Asking himself why his mother hated them so much

30. What does the writer say about negative thoughts?

A.They should be encouraged

B.They are healthy

C.They are like a seed

D.They produce negative actions

31. Why did the writer wanted to be an engineer ?

A.His elder brother was an engineer

B.He was inspired by his eldest brother

C.His father was an engineer and earned a lot of money

D.He admired this profession

32. The following tragedies happened to the writer except ?

A.His brother went bananas

B.His elder brother committed suicide

C.His mother committed suicide

D.He was last in class

33. What made the writer perform well in school?

A.He decided he was in control of his life

B.He decided his mother would help him take control of his life

C.He realized his brothers would not help

D.His teachers talked to him

34. What made the writers change his handwriting?

A.He realized that unless he wrote well his work would not be read hence poor results

B.His teacher's advice

C.He was awful

D.Because his teacher had a lot to mark

35. The fact that the writer moved from position 42 to position six shows that ?

A.He had not really decided to change

B.He was not a brilliant boy

C.He made up a decision to change

D.He wanted to be an engineer

36. What made the writer to be successful in his studies

A.He worked extra hard

B.He changed his handwriting

C.He made up a decision to change

Powered by: www.eeducationgroup.com

39. From the first paragraph we can conclude the following except ?

A.Mother tongue forms culture

B.Mother tongue separates one generation from another

C.It joins grandparents and their grandchildren

D.It links people of different generations

40. The word eons as used in the passage means

A.Short B.Sometimes

C.Long D.A while

41. According to the passage mother tongues is

A.A child's first language

B.A child's first language learnt from the mother

C.A language learnt as the child is rocked to sleep

D.A language passed on by grand parents

42. The following are functions of mother tongues except

A.It makes ones identity

B.It is ones birth right

C.It identifies ones culture

D.It identifies ones nationality

43. It Is important for one to identify with a certain mother tongue because?

A.It interferes with the learning of other languages

B. A child acquires skills that needs secondary language acquisition

C.It makes one slave of culture

D.It saves children from being dependant on others.

44. The phrase age-old-gem as used in the passage means

A.Something precious

B.An ancient thing

C.A very beautiful ornaments

D.An ancient precious thing

45. Why is mother tongue loosing its importance

A.Many people have accepted to corrupt the current language

B.Kiswahili and English have been changed to Sheng

C.The modernization of speaking English in urban centres

D.The modernization of mixed marriages

46. Why are children in mixed marriages unable to speak their mother tongue

A.Their parents end up only speaking a language they can both understand

B.Their parents are in a dilemma

C.They send their children in rural areas

D.They refuse to speak their mother tongue

47. The word dilemma used in the passage means

A.Desperate B.Confused

A.Difficult situation B.Impossible situation

48. According to the passage one who cannot speak his/her language or mother tongue

A.gains an identity

B.Loses his identity

C.May feel isolated

D.Appreciate their mother tongue

49. Which of the following statement is true

A.We should not teach culture to our children as the world has become global village

B.We do not need to take our children to old culture

C.Culture and tradition will not bridge ethnic lines

D.Culture and tradition if well taught plays a big role in bringing understanding to different nation

50. The following are major languages of the world except

A.Greek B.French

C.English D.Spanish

Powered by: www.eeducationgroup.com

Soma Kifungu Kisha Ujaze Nafasi 1-15

Hakimu alitoka _____1_____ mwake na _____2_____ mlinzi akatuamuru tusimame.Kesi ya kwanza siku _____3_____ ilihusu _____4_____ aliyeshtakiwa _____5_____ kutojifunga ukanda _____6_____ usalama.Alitozwa _____7_____ ya shilingi elfu tatu.na akaonywa _____8_____ akipatikana tena atapewa _____9_____ kikubwa zaidi.Kesi ya pili ilihusu mzee _____10_____ kwa _____11_____ binti wake wa miaka kumi naminne aliyekua darasa _____12_____ nane.Shaibu _____13_____ aliachiliwa kwa _____14_____ ya shilingi _____15_____ kumi.

1.A.chumba	B.nyumba	C.chumbani	D.ofisi
2.A.hapo	B.mule	C.mumu	D.apo
3.A.hio	B.hiyo	C.hicho	D.hilo
4.A.makanga	B.beste	C.chali	D.utingo
5.A.kwa	B.na	C.juu	D.yenye
6.A.yaB.cha	C.na	D.wa	
7.A.kodi	B.ushuru	C.fidia	D.faini
8.A.kua	B.vyenye	C.kuwa	D.dhidi
9.A.kifugo	B.kifungo	C.kipungo	D.kipugo
10.A.aliyeshtakiwa	B.alioshtakiwa	C.alishtakiwa	D.akashkiwa.
11.A. kumhosa	B.kumuhoza	C.kumuosa	D.kumuoza
12.A.na	B.ya	C.la	D.cha
13.A.huo	B.huyo	C.hiyo	D.hil
14.A.dhanama	B.kodi	C.thamana	D.niaba
15.A.herufu	B.elufu	C.elfu	D.helfu

Kutoka Swali 16-30 Jibu Kulingana Na Maagizo

16. Sentensi gani ambayo ina **kwa** ya kielezi

A. Mwindaji alimwendea swara kwa sirf

B. Alienda ng'ambo kwa ndege

C. Kwa mujibu wa dini kufuru ni dhambi

D. Tubaenda kwake jioni

17. Mmea wa mbuni huzaa_____

A. Kahawa

B. Buni

C. Chai

D. Bibo

18. Changua sentensi ambayo ina kihusishi

A.Gari limeegeshwa nyumbani

B.Gari huegeshwa nyumbani na baba

C.Gari litaegeshwa nyumbani baadaye

D.Gari limeegeshwa nyuma ya nyumba yetu

Powered by: www.eeducationgroup.com

19. Ni methali gani isiyooana na maelezo haya?

Kila mara kitu chochote au jambo lolote ambalo ni lazima liharibike,litaharibika tu hata ukifanya juhudi gani kulikomboa.

A.Udongo upatilize uli maji

B.Sikio la kufa halina dawa

C.Cha kuzama hakina rubani

D.Cha kuvunda hakina ubani

20. A- unganifu imetimikaje kuleta wazo katika sentensi hii? **Gari la baba limeharibika barabarani**

A. Uhusiano

B. Umilikaji

C. Utumiaji

D. Jinsi au namna

21. Tumia kirejeshi **amba sawa sawa katika sentensi** hii

Nyuzi zinazotumiwa na washonaji ni nyeusi.

A.Nyuzi ambae zinazotumiwa na washonaji ni nyeusi

B.Nyuzo ambalo zinazotumiwa na washonaji ni nyeusi

C.Nyuzi ambazo zinatumiwa na washonaji ni nyeusi

D.Nyuzi ambazo zinazotumiwa na washonaji ni nyeusi

22. Ni sentensi gani ambayo iko katika wakati uliopita

A.Mwashigadi hakula wala kunywa chochote

B.Cheptoo ni mtoto mrefu zaidi ya wote shuleni

C.Tutakapofika shuleni tutafanya mazoezi ya kutosha

D.Nywele zisukwazo vizuri hupendeza wadogo na wakubwa

23. Changua kielezi katika sentensi ifuatayo

Juma anaishi magharibi mwa mji wa kitengela

A.Juma anaishi

B.Magharibi mwa

C.Anaishi magharibi

D.Mwa mji

24. Andika katika usemi taarifa " **kwa nini unampiga ndugu yako?**"baba alimwuliza

A.Baba alimwuliza kwa nini unampiga ndugu yako?

B.Baba alitaka kujua kwa nini alikuwa akimpiga ndugu yake.

C.Baba alimuuliza kwa nini alikuwa akimpiga ndugu yake.

D.Baba alitaka kujua kwa nini alimpiga ndugu yake.

25. Ni nini ukubwa wa; mtoto wa mjini alimwita mtu

A.Toto la jijini lililita jitu

B.Jitoto la jijini lililiita jitu

C.Toto la kijijini lililita jitu

D.Kitoto la kijijini kilikiita kijitu

26. Andika kinyume cha; mshindi alipokea zawadi

A. Mshinde alipokonywa zawadi

B. Mshindwa alipokonywa zawadi

C. Washindi walipokea zawadi

D. Mshinde alipokea zawadi

27.

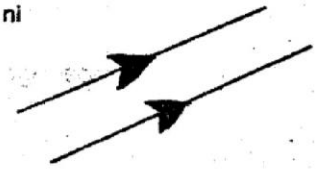

Umbo hili ni

A. Mistari sulubu

B. Mistari mshazari

C. Mistari sambamba

D. Mistari mchinjo

Powered by: www.eeducationgroup.com

28. Wazazi wa mke au mme huitwa hivi isipokuwa

A. Wacheja

B. Wakwe

C. Washenga

D. Wazazo

29. Msimwache mgonjwa nyumbani peke yake_____

A. Akufe

B. Aafe

C. Afe

D. Akakufe

30. Beberu ni kwa mbuzi kama vile fahali ni kwa_____

A. Kipora

B. Dichia

C. Njeku

D.Mbuguma

Soma Tarifa Hii Kasha Ujibu Maswali 3-40

Mkurupuko wa malaria aghalabu hutokea kati ya mwezi wa aprili na juni, muda mfupi baada ya msimu wa mvua. Kwanza wataalamu wa afya wanadai kuwa upo uhusiano baina ya mvua na mkurupuko huo, hakuna masika yasiyokuwa na mbu. Vidimbwi na mabwawa yenye maji yaliyosimama huunda mazingira mazuri ya mbu kudumu.

Aidha vichaka na misitu inayozunguka makazi ya watu vilevile hutokea kuwa mwafaka kwa mbu kulishi. maambukizo ya mbu hukidhiri kadiri wanavyoendelea kuzaana.

Milipuko ya mbu nyingi hutokea kwa sababu ya mabadiliko ya hali ya hewa. Kuongezeka kwa idadi ya watu aidha ni mchango usiofaa kupuuzwa katika tatizo hili. Hivi leo, watu elfu sita unusu wameipa dunia mkono wa buriani. Alhali takribani millioni tisa wamo hatarini ya kuambukizwa maradhi haya. Kwa mujibu wa takwimu zilizotolewa, inaaminika kuwa zaidi ya watu asilimia 20 huugua ukongo huu kila mwaka. Wagonjwa wanaolazwa katika hospitali za umma asilimia 30 yao wanaugua ugonjwa wa malaria

Watu wanaoathirika mno na uele huu ni wanawake wenye himila na watoto wachanga. Idadi kubwa inaashiria kuwa mfumo wa kupambana na malaria ni mbovu au sera zake zina dosari.

Mpaka sasa, hoja inayochakaza kichwa ni,mbona ugonjwa huu huwaua watu wengi lilhali unaweza kutibika? Hii ni ishara kuwa lengo kuu la watalaam wa afya limegonga mwamba .

31. Mwandishi anadokeza kwamba ugonjwa wa malaria _____

A. Una tiba

B. Ni sugu

C. Hauna tiba

D. Huumiza wanawake tu

32. _____limegonga mwamba inamaanisha

A. Limeimarika

B. Limefaulu

C. Limestawishwa

D. Limekosa Kufaulu

Powered by: www.eeducationgroup.com

33. Idadi ya watu wagonjwa wanaclazwa hospitalini za uma ni asilimia?

A. 20 B. 30

C. Nusu D. Milioni

34. Idadi ya watu wanaoweza kuugua ugonjwa huu ni_____

A. Millioni 20 B. Millioni 9

C. Millioni 6 D. Elfu 6 na nusu

35. Idadi ya watu pia_____

A.Husaidia mbu kuzaana

B.Husaidia kuenea kwa malaria

C.Huimarisha matumizi ya dawa

D.Hukua dhidi ya malaria

36. Maambukizi ya malaria houngezeka musimu upi?

A. Kipupwe B. Masika

C. Vuli D. Mcho

37. Mlipuko wa malaria huariza lini?

A.Mwanzo wa mwaka

B.Mwisho wa mwaka

C.Katikati ya mwaka

D.Mwezi karibu mwishoni

38. Habari hii inatuelekeza kwenye msemo upi?

A.Mkono mmoja hauvunji chawa

B.Ibilisi wa mtu ni mtu

C.Kinga ya shinda tiba

D.Ushikwapo shikamana

39. Ni maelezo gani si ya kweli kuhusiana na habari hii?

A. Uwele-dwele

B. Uwele-mawele

C. Maradhi -maradhi

D. Ukongo- ukongo

40. Kwa mujibu wa taarifa hii ni nani wanaoathirika sana na malaria?

A. mamw wajawazito

B. Maskini

C. Wanaoishi misituni

D. Vijana

Soma habari ifuatayo kisha uyajibu maswali 41-50

Mzee Jabali alikuwa bahali wa kupigiwa mfano kijijini kokote. Mzee huyu alikuwa na mali nyingi. Sifa zake za utajiri zilienea na kushamiri kila mahali. Alikuwa na ng'ombe elfu nne wa gredi, matrekita hamsini, mashamba lukuki, majumba si haba ya kifahari , mbali na hayo alimilki ndege chuma tano. Utajiri wake ulilinganishwa na ule wa mfalme Suleimani katika Biblia. Aliweza kumiliki himaya kubwa ya mali. Wakazi wa Kokoto nao walitaabika kwa ukame uliowaathiri kwa kipindi cha miaka miwili mfululizo. Kwa Jabali kulikuwa Paradiso duniani Familia yake iliogelea kwenye bahari la anasa aisee anasa hunasa. Wenzake walikuwa wanene tipwatipwa.

Ukame ulizidi kuingamiza jamii nzima ya Kokoto. Watu walikosa maji na lishe. Wengine waliende kuomba msaada kwa Jabali angalau wapewe chochote cha kushikilia tumbo kwani hamna auni dhalfu, wangefurushwa kutoka kwenye boma la Jabali baada ya askari wake kuamrishwa kutekeleza kitendo hicho.Jambo hili lilikera jumuia ya Kokoto. Wengi walinung'unika huku wengine wakisononeka ndani kwa ndani. Kwa mkwasi huyu ghala zilijaa nafaka na hata kutapika nyingine, mazao yaliozea mashambani na magari kuchakaa na kushika kutu maegeshoni. Jabali hakuwa na huruma hata kidogo. Aliona angeishiwa ikiwa angempa mtu hata tone moja la maji. Hakika ukatili ulimvaa mzee huyu wa watu, ukatili ukawa yeye.

Powered by: www.eeducationgroup.com

Hali ya ukame ilizidi kuwa kero. Wazee kwa viiana walimiminika milimani na misituni kutolea miungu kafara lakini hayo yote yalikuwa kazi bure bakhtata. Watu wallendelea kupoteza uhai, makaburi yakajaa na watu wakakonda mifupa na ngozi. Enzi hizo maahirika ya misaada yalikuwa neno lililotumbukizwa kwenye kamusi kimakosa. Jabali naye akawa mwingi wa mali kupindukia, mali yake yakawa hayahesabiki kamwe, huku "ulimwengu" mzima wa Kokoto ukitekeleza teketeke kwa janga hili. Watoto wa Jabali walikuwa maelfu wallotawala, anasa nayo ikaitikia na kuwapokea kwa mikono miwili. Siku moja mtoto wa Jabali alikuwa akivuta sigara na kwa bahati mbaya ama nzuri moto wa kibiri cha sigareti ukaenea na kusagaa kila mahali na kuacha bama zima likiungua. Mali yote yalipotea, jamii yote ya Jabali ikafa kwani mafuta ya ndege na petrol kwenye stoo vililipuka kwa kasi. Wenzake wallahuhudia kwa umbali huku wakisherehekea maafa ya Jabali na vilio vvake. Baadaye mvua kubwa ilimnesha na kuleta ufaniai mkubwa. Ile baa iondoe baa.

41. Kwa Jabali ghala zilijaa nafaka na hata kutapika nyingine. Mbinu hii huitwaje?

A. Chakula B. Uhalisia

C. Methali D. Nahau

42. Ukatili ulimvaa mzee wa watu.ina maana ya_____

A.Ukatili ulimwepa

B.Ukatili ulimwandama

C.Ukatili ulimkimbia

D.Ukatili ulimtenga

43. Wana Kokoto walikosa nini?_____

A.Maji na amani

B.Mvua na nyasi

C.Maji na chakula

D.Lishe na amani

44. Ni kwali kusema kuwa mzee Jabali alikuwa____

A.Mkono wazi

B.Kichwa baridi

C.Joka la mdimu

D.Mpenda dini

45. Ukame uliwavamia wakazi wa Kokoto kwa muda wa_____

A.Mwongo mmoja

B.Miaka sita

C.Mwongo humusi

D.Miaka minne

46. Ni nini kinyume cha ukame?_____

A. Masika B. Gharika

C. Vuli D. Kiupwe

47. Ni methali gani ambayo Jabali alizika kaburi la sahau?

A.Kumpa ni kumpa akupaye

B.Mpenda ngazi hushuka

C.Akiba haiozi

D.Mwacha mila ni mtumwa

48. Nini usemi upi si sahihi kulingana na ufahamu?

A.Familia ya mzee huyu ilikuwa yenye ukwasi

B.Ukame ulitawala kijiji chote

C.Wakazi wa Kokoto walitaabika

D.Wakazi waliteta mvua nyingi

49. Mzee Jabali alikuwa na tabia gani?_____

A.Za Kuwajali Wenzake

B.Za uakarimu kijijini

C.Za kusaidia maskini

D.Za kutowajali watu

50. Ni methali ipi iliyojitokeza wazi kwa wakazi wa Kokoto?

A.Akili ni mali

B.Mgaagaa na upwa hali wali mkavu

C.Vita vya panzi furaha ya kunguru

D.Baada ya dhiki faraja

Powered by: www.eeducationgroup.com

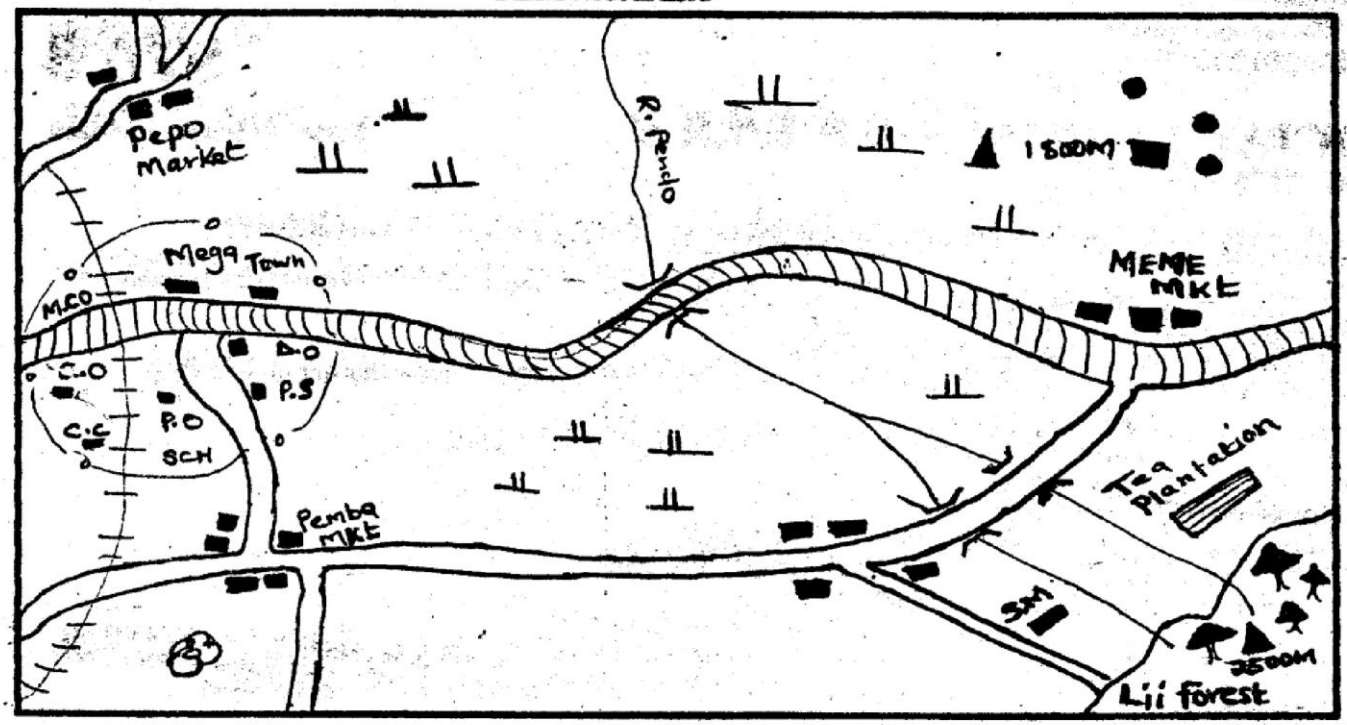

Study the map of PEMWA and answer question 1-7

PEMWA AREA

SCALE 0 1 2 3 4 5 6 7 8 9 10 11 12 KM

KEY

	Tarmac	SCH	School		Forest
			Settlements		Marrum road
	Quarry	M.C.O	Municipal council office	S.M	Saw Mill
	scrub	MRT	Market		Tea Plantation
	River		M.C.O boundary		Permanent building
	Bridge		Hill	C.O	County offices

1. What is the direction of PEPO market from Pemba market
   A.N.W
   B.S.W
   C.N.E
   D.S.W
2. A bus travelled from Pemba market to the junction of Mega town and went back to Pemba market following the tarmac road.How many kilometres did did cover ?
   A.3.5km
   B.7 km
   C.3.4km
   D.6.8km
3. Which of the following activities is carried out in the South east part of Pemwa
   A.mining
   B.fishing
   C.lumbering
   D.pastoralism

Powered by: www.eeducationgroup.com

4. which of the following activities is not carried out in the western part of Pemwa area
A.security
B.recreation
C.education
D.administration

5. The climate of the area around the source of river Pendo is
A.hot and dry
B.hot and wet
C.cool and wet
D.none of the above

6. The source of revenue for pemba municipal council is
A.sale of stamps at the post office
B.collection of fees from the school
C.sale of trade licence to shopkeepers in the market
D.collection of fines at the court house in Mega town

7. A person has set fire to a kiosk in the market within Mega town .Which is the most appropriate action that should be taken by the owner report the incident to
A.the Chief camp
B.the District office
C.the Mayor
D.the Police station

8. In Kenya customary marriages are conducted by
A.clan elders
B.a magistrate
C.councilor
D.a religious leader.

9. Which of the following weather instruments is wrongry matched with the elements of weather it measures
A.barometer - air pressure
B.thermometer -temperature
C.windsock -wind speed
D.hygrometer -amount of moisture in the air

10. The fist morden school in Kenya was established by missionaries at
A.Kisumu
B.Kikuyu
C.Rabai
D.Nairobi

11. The lower Tana project was established in order to
A.improve water transportation
B.promote cash crop farming
C.control soil erosion
D.promote fishing area

12. Below is a list of tourist atraction in Africa
i.Victoria falls
ii.Okavango delta sanctuary
iii.The valley of king
iv.Kruger national park
which one is found in South Africa
A.1
B.2
C.4
D.3

13. Which one of the following communities migrate into Kenya from Southern Sudan
A.Galla
B.Nandi
C.Abakuria
D.Luo

14. Three of the following are rights of children.which one is not
A.right of life
B.right of protection
C.right of insecurity
D.right of education

15. Below is a description of certain mineral mined in Eastern Africa
i.It is used in making ornaments jewellery
ii.It is used in making blades for cutting other metals
iii.It is very hard and used to grind other metals
iv.It is mined using open-cast method
The mineral described above is_____
A.Copper
B.Fluorspar
C.Diamond
D.Gemstones

16. Who amog the following leaders resisted Europeans colonial rule in Africa
A.Lewanika
B.Lenana
C.Samori toure
D.Karuri Wagakure

Powered by: www.eeducationgroup.com

17. Which of these lakes is formed by glacial erosion
A.Kanyamboli
B.Paradise
C.Bogoria
D.Teleki

18. Irrigation farming is important in kenya mainly because
A.it earns foreign exchange
B.create employment
C.boost food production
D.develops infrastructure

19. Which crop requires the following conditions
1.high temperatures between 20°C-28°C
2.high annual rainfall between 1400mm to 2000mm
3.warm dry season
4.gently slopy land
A.surgacane
B.pyrethrum
C.cotton
D.sisal

20. Which one of these is not a traditional method of storing grains
A.gourds
B.huge baskets
C.large clay pots
D.sisal sacks

21. Below are characteristics of vegetation region in Africa
1.trees are tall and ever green
2.trees form a continuous canopy
3.has little or no undergrowth
4.trees mainly hardwood
This vegetation region is
A.tropical grassland
B.desert
C.mediterranean
D.tropical vegitition

22. Settler farming in the white highlands was mainly done for
A.subsistence use
B.commercial purpose
C.industrial use
D.food production

23. Three of the following are service industries .Which one is not.
A.Tourism
B.Banking
C.Shoe polishing
D.Oil refining

24. Which one of the following factors influences negative growth of population
A.Polygamy
B.Early marriage
C.Naming system
D.Increase warfare

25. Mountain vegetation is determined by two major factors .They are _____
A.Altitude and temperature
B.Drainage and latitude
C.Temperature and rainfall
D.Altitude and rainfall

26. The remains of human excation are called
A.Fossils
B.Archeology
C.Evolution
D.Diatoms

27. During a school management committee meeting the headteacher role is to ?
A.Chair the meeting
B.Write the absorption
C.Provide security
D.Take minute of the meeting

28. Which of these is not a traditional farmingmethod
A.Shifting cultivation
B.Bush farrowing
C.Communal farming
D.Ranching

29. Which of these is a problem of slow population growth
A.Unemployment
B.Reduced market for goods and services
C.Poor standard of living
D.Land fragmentation

30. The county government are found under the
A.Ministry of education
B.Ministry of labour
C.Minisry of local government
D.Devolved government

31. The main problem facing our forest today is
A.Cutting down of trees by man
B.Damage of wild animals
C.Pest and diseases
D. Out break of forest fires

32. The main cause of the fall of Old Ghana kingdom was
A.French occupation of west africa
B.Attacks by muslim from the north
C.The kingdom become toq big
D.there were succession dispute

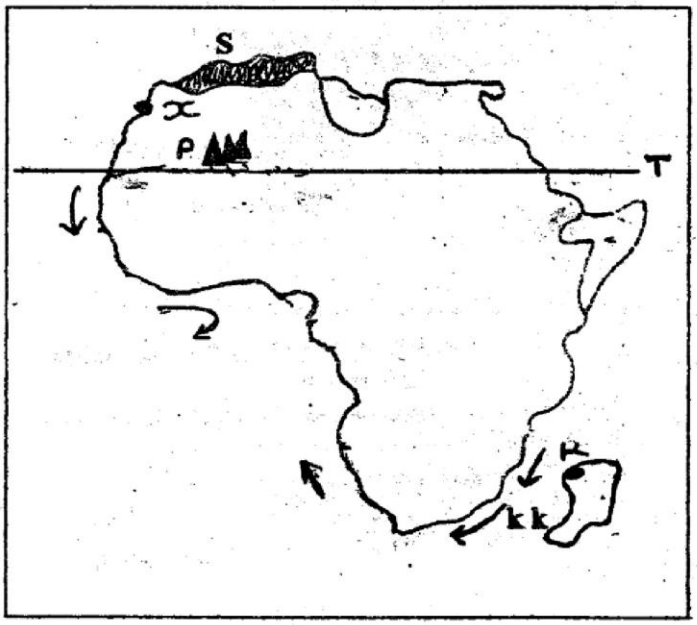

Study the map of Africa below and use it to answer question 33- 37

33. The ocean current marked KK is known as
A.Benguela
B.Canary
C.Agulhas
D.Equatorial guinea

34. The town marked R and X are

A.Antanarivo	Rabat
B.Kismayu	Tripoli
C.Mogadishu	Rabat
D.Asmara	Tunisia

35. The sun is overhead at latitude T in
A.March
B.June
C.September
D.December

36. The mountain marked P is called _____?
A .Tibesti
B.Futa djalon
C.Adamawa
D.Ahaggar

37. The climate shaded and marked S receive rainfall during the
A.Summer
B.Winter
C.Throughout the year
D.Both Summer and Winter

38. Which of the following group of rivers drains in Antlantic ocean
A.Limpopo and Zambezi
B.Nile and Shebele
C.Ruvuma and Orange
D.Orange and Senegal

39. Which one of the following desert is found in Botswana
A.Sahara desert
B.Kalahari desert
C.Namib desert
D.Nubian desert

40. The following are characteristics of a certain type of vegetation
i.It grows in shallow sheltered parts of the sea
ii.found in shallow inlets of water along the coast
iii.grow at the mouth of major river like Tana which vegetation is described above
A.Mangroove forest
B.Tropical rain forest
C.Mountain vegetation
D.Savanna grassland

41. The following are achievement of a certain prominent leader in Africa
i.he lead the war against Israel
ii.he settled land less people in the irrigation schemes
iii.he challenged colonialism in africa
iv.he was founder member of O.A.U
who was he
A.Gamel Abdel Nasser
B.Kwame Nkrumah
C.Julius Nyerere
D.Nelson Mandera

42. Which one is factor which affects population growth
A.War
B.Marriage
C.Urbanization
D.Unemployment

TURN OVER

Powered by: www.eeducationgroup.com

43. The main aim of the formation of African union AU was to
A.improve living standards
B.develop infrastructure
C.Stregthen democracy in African countries
D.promote peace in Africa

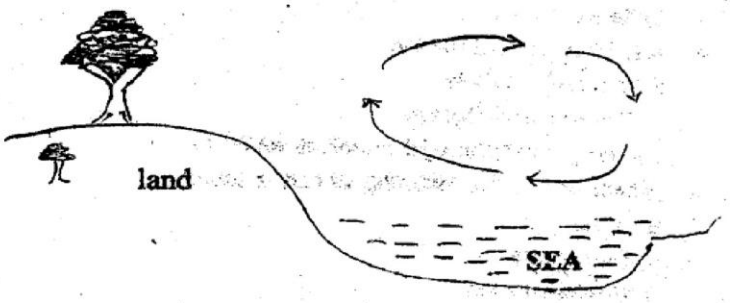

44. The diagram above shows the formation of a_____
A.land breeze
B.convectional rain
C.sea breeze
D.night breeze

45. Which one of the following rivers in Africa has the largest delta.
A.Congo
B.Zambezi
C.Nile
D.Niger

46. Which of the following plateaus is correctly matched with the country it is found

plateau	country found
A.Nyika	Tanzania
B.Bie	Angola
C.Fouta djalon	Chad
D.Tibesti	Sudan

47. Who among the following is the head of a country government
A.Governor
B.Speaker
C.Deputy speaker
D.Senetor

48. .Which one of the following is the main functions of the legislature
A.Discuss the budget
B.Make laws
C.Fight corruption
D.Fight national disasters

49. The best way to cotrol sheet erosion is through___
A.Planting cover crops
.B.Making gabion
C.Contour farming
D.Crop rotation

50. Fish farming is also called_____?
A.Aquaculture
B.Floriculture
C.Agriculture
D.Hatchery

51. Natural forests are mainly made up of hard woods trees,Which group below consist of hardwoods only?
A.Podo,Ceda and Fir
B.Elgon teak,Cypress and eucalyptus
C.Elgon teak, Meru oak and Mvule
D.Camphor,Podo and eucalyptus

52. Which of these is the method that being used in kenya to improve dairy farming.
A.Ranching
B.Restocking
C.cross-breeding
D.stall feeding

53. Most of rivers in Africa are not used for navigation because?
A.Are seasonal
B.Have Crocodile
C.have rapids and water falls
D.have floating vegetation

54. Which one of the following winds bring rains to Democratic Republic of Congo
A.South West moonsoon Wind
B.Trade winds
C.Harmattan winds
D.South east winds

55. Which of the following is not a responsibility of a parent
A.to provide guidance
B.to provide protection
C.to create jobs opportunities
D.to provide shelter

56. Which one of the following is not a member of ECOWAS
A.Togo
B.Egypt
C.Guinea
D.Senegal

57. Below are facts about a certain crop grown in Eastern Africa
i.used to make perfumes
ii.processed to make a mouth wash
iii.require high temperature of 27 through the year
which crop is described above

Powered by: www.eeducationgroup.com

A.Cloves
B.Pyrethrum
C.Coconut
D.rubber

58. which of the following is not an element of a good citizen?
A.Nepotism
B.Loyalty
C.Law abiding
D.Patriotism

59. Atlas mountains are an example of
A.block mountains
B.Fold mountains
C.Volcanic mountains
D.Residual mountains

60. To take a complete revolution, the earth takes_____
A.24 hours
B.365 1/2 days
C.12 hours
D.360 1/2 day

PART II
CHRISTIAN RELIGIOUS EDUCATION

61. According to Genesis chapters on creation , what sin did Adam and Eve commited?
A.Eating the forbiddent fruit
B.Talking to the serpent
C.Disobedience to the creator
D.Refused to listen to God

62. One of the prophet below foretold the birth of Jesus.Who is he?
A.Ezekiel
B.Micah
C.Isaiah
D.Jeremiah

63. Jesus summarized the commandment from the Old Testament as _____
A.Love for friends and relatives only
B.Love allies and God only
C.Love for man and all creatures
D.Love for God and all other people.

64. Which one of the following books was written by Moses?
A.Proverbs
B.Numbers
C.Psalms
C.Judges

65. Which one of the parables below teaches us about forgiveness–
A.The Parable of the prodigal son
B.The Parable of the good Samaritan
C.The Parable of the Fig tree
D.The Parable of the rich men and Lazarus.

66. One of the statements below represents a traditional belief about God .Which one ?
A.God lives in heaven
B.God is trinity
C.God will destroy the world
D.God is a protector

67. Which one of the following will not lead to a happy family life–
A.Impatient
B.selfishness
C.Respect
D.love

68. The name Jesus Means_____
A.Christ of God
B.God with us
C.Emannuel
D.son of God

69. The feast that reminds Jews of their suffering in Egypt is called _____
A.Festivals of shelter
B.Passover
C.Unleavened Bread
D.Chrismas

70. What should a christian do for his country?
A.Attend all national celebrations
B.Obey the law and keep order in his country
C.Help the poor, the sick and the hungry
D.Become a preacher

71. Jesus entered the city of Jerusalem riding a_____
A.Donkey
B.Mule
C.Camel
D.Stallion

72. One of the following is not a fruit of the Holy Spirit
A.Joy
B.Faithfulness
C.Selfishness
D.Love

73. "You created every part of me ,you put me mother's womb" These words are found in the book of _____
A.Acts
B.Genesis
C.Proverbs

TURN OVER

Powered by: www.eeducationgroup.com

D.Psalms

74. Which one of the following was not a rite of passage in the African Tradition Society ?
A.Marriage
B.Initiation
C.Conception
D.Birth and Naming

75. The following are effects of irresponsible sexual behaviour.
A.School drop out
B.Sexual transmitted diseases
C.Un wanted pregnancy
D.Smooth education

76. Ananias and his wife died because _____
A.They were sick
B.They stolen from the church
C.They cheated the Holy spirit
D.They were killed by their enemies

77. The Israelites recieved the Ten Commandments at Mt_____
A.Aravat
B.Olives
C.Moria
D.Sinai

78. The story of Gideon teaches us that _____
A.God loves young people
B.Victory comes from God
C.avoid fighting
D.Gideon was a strong Man

79. Jesus was born in order to _____
A.reconcile us with God
B.Change water into spirit
C.suffer on behalf of Israelites
D.perform miracles

80. I climbed a sycamore tree to see Jesus. Who was I ?
A.Moses
B. Peter
C.Zacchauas
D.Mathew

81. During the day of pentecost _____symbolises the Holy spirit.
A.Water
B.Fire
C.Wine
D.Dove

82. One of the following is a gift of the Holy spirit
A.Peace
B.Faithfulness
C.Wsdom
D.Joy

83. The message preached by John the Baptist was mainly based on ?
A.Jesus
B.Justice
C.Honest
D.Repentance

84. The prophet who was sent to David when he took Uriah's wife was ?
A.Prophet Elijah
B.Prophet Elisha
C.Prophet Nathan
C.Prophet Jeremiah

85. Which of the following is not a reason as to why we celebrate the death and resurrection of Jesus.
A.Christians remember their dead relatives
B.Jesus instructed his followers to celebrate
C.It give christian hope before Death.
D.It assures christians of eternal life

86. The apostles recieved the holy spirit during the day of pentecost in the town of ____
A.Jerusalem
B.Bethan
C.Nazareth
D.Galilee

87. Who is a good friend? One who _____.
A.Will favor you always
B.Gives you what your parent did not
C.Correct you in love
D.Point out your mistakes openly

88. Which statement is true .?
A.Abraham left his home at the age of 75 years
B.Abraham refused to give his life to God
C.Abraham left canaan and went to Haran
D.Abraham left canaan and went UR

89. A tenth of a person's income that is given to God either in form of money or possessions is called _____
A.offering B.sacrifice
C.tithe D.thanksgiving

90. A christian start a new life when he or she?
A.goes to church on sunday
B.Call the name of God
C.is a mature adult
D.believes in God and is baptised

Powered by: www.eeducationgroup.com

THE DIGITAL PROVE NATIONAL EXAMINATION™
2015 CLASS 8 KCPE TESTING MARKING SCHEME

ENGLISH	KISWAHILI	MATHS	SCIENCE	SOCIAL/CRE	
1. D	1.C	1.D	1.C	1.A	51.C
2. A	2.A	2.C	2.B	2.D	52.C
3..C	3.B	3.A	3.C	3.C	53.C
4. A	4.D	4.B	4.A	4.B	54.A
5. C	5.A	5.D	5.D	5.C	55.C
6. C	6.D	6.200cm	6.A	6.C	56.B
7. B	7.D	7.D	7.B	7.D	57.A
8. B	8.C	8.C	8.A	8.A	58.A
9. D	9.B	9.C	9.C	9.C	59.B
10.B	10.A	10.B	10.B	10.C	60.B
11.C	11.D	11.D	11.D	11.B	C.R.E
12.A	12.C	12.D	12.B	12.C	61.C
13.B	13.B	13.B	13.C	13.D	62.C
14.A	14.C	14.A	14.A	14.C	63.D
15.B	15.C	15.B	15.B	15.C	64.B
16 C	16.C	16.D	16.A	16.C	65.A
17.B	17.A	17.C	17.B	17.D	66.C
18.A	18.D	18.A	18.C	18.C	67.A
19.B	19.A	19.B	19.D	19.B	68.D
20.C	20.B	20.D	20.C	20.B	69.B
21.D	21.C	21.A	21.C	21.D	70.B
22.A	22.A	22.B	22.A	22.B	71.D
23.D	23.C	23.D	23.D	23.D	72.C
24.D	24.C	24.C	24.D	24.D	73.D
25.C	25.C	25.C	25.C	25.D	74.C
26.C	26.D	26.A	26.B	26.A	75.D
27.A	27.C	27.C	27.A	27.D	76.C
28.B	28.C	28.A	28.B	28.D	77.D
29.A	29.C	29.B	29.B	29.B	78.B
30.D	30.D	30.B	30.A	30.D	79.A
31.B	31.A	31.B	31.C	31.A	80.C
32.D	32.D	32.D	32.D	32.B	81.B
33.C	33.B	33.C	33.B	33.C	82.D
34.A	34.B	34.B	34.A	34.A	83.D
35.C	35.C	35.A	35.C	35.B	84.C
36.B	36.B	36.D	36.A	36.B	85.A
37.C	37.C	37.C	37.C	37.D	86.A
38.B	38.C	38.B	38.B	38.D	87.D
39.B	39.B	39.D	39.A	39.B	88.A
40.C	40.A	40.C	40.C	40.A	89.C
41.B	41.A	41.A	41.D	41.A	90.D
42.D	42.B	42.B	42.C	42.A	
43.D	43.C	43.C	43.A	43.D	
44.A	44.C	44.C	44.B	44.B	
45.C	45.C	45.D	45.C	45.D	
46.A	46.A	46.B	46.B	46.B	
47.C	47.B	47.A	47.B	47.A	
48.C	48.D	48.A	48.D	48.B	
49.B	49.D	49.B	49.C	49.A	
50.A	50.D	50.D	50.D	50.A	

Powered by: www.eeducationgroup.com

You have been given 40 minutes to write your composition.

The long term holiday was over and I was eager to go back to school.....

Powered by: www.eeducationgroup.com

Umepewa dakika 40. Andika insha ya kusisimua .

Tulipokea matokeo ya mtihani kwa shangwe na vigelegele.....