PRECIOUS STAR EXAM SERIES

STANDARD 8 - YEAR 2015

SOCIAL STUDIES & C. R. E

{001}

Time: 2Hr : 15Min

READ THESE INSRUCTIONS CAREFULLY

1. *You hav been given this question paper and a separate answer shee. the question paper contains 50 questions.*

2. *Do any neccessary rough work in this paper.*

3. *When you have chosen your answer, mark it on the **ANSWER SHEET**,not in this question paper.*

HOW TO USE THE ANSWER SHEET

4. *Use an ordinary pencil only.*

5. *Make sure that you have written on the answer sheet.*

YOUR INDEX NUMBER
YOUR NAME
NAME OF YOUR SCHOOL

6. *By drawing a dark line inside the correct numbered boxes mark your full Index Number (i.e School Code Number and three- figure Candidate's Number) in the grid near the top of the answer sheet.*

7. *Do not make any marks outside the boxes.*

8. *Keep the sheet as clean as possible and **DO NOT FOLD IT.***

9. *For each of the questions 1 - 50 four answers are given. The answers are lettered **A, B, C, D**. In each case only **ONE** of the for answers is correct. Choose the correct answer.*

10. *On the answer sheet the correct answer is to be shown by drawing a dark line inside thde box in which the letter you have choosen is written.*

Example:-
In the Question booklet:

18. Days and night are caused by _____
A. Movement of the sun
B. Movement of the moon
C. Rotation of the earth
D. Revolution of the earth

The correct answer is A (or)
On the answer sheet:
3. [A] [B] [C] [D] 18. [A] [B] ~~[C]~~ [D] 23. [A] [B] [C] [D] 33. [A] [B] [C] [D] 43. [A] [B] [C] [D]

In the second set, the box with letter A printed in it is marked.

11. *Your dark line **MUST** be within the box.*

12. *For each question **ONLY ONE** box is to be marked in each set of four boxes.*

This question paper consists of 6 printed pages.

Candidates should check the question paper to ensure that all the pages are printed as indicated and no questions are missing

TURN OVER

OMENA AREA

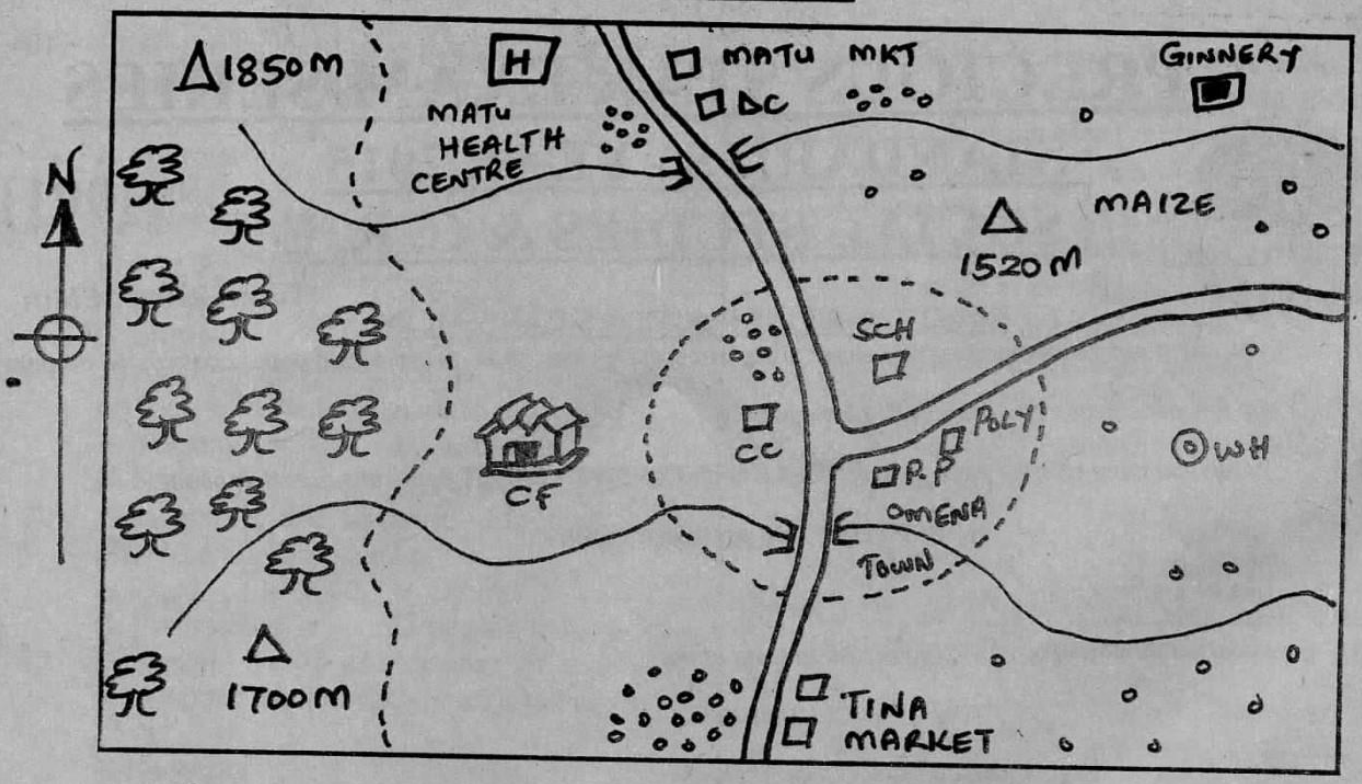

Scale: 1 Centimetre represents 1 kilometre

Key:-

C-C County Commissioner | WH Water Hole | SCH School

D.C District Commissioner | R.P Police Post | CF Coffee factory

Study the map of Omena Area and answer questions 1 - 7.

1. The highest part of Omena area is _____.
   A. North West B. South West
   C. Central D. East
2. The settlement pattern is **mainly** influenced by _____.
   A. road B. river
   C. climate D. economic activities
3. Which of the following crops is **not** grown in Omena area?
   A. Cotton B. Coffee C. Maize D. Rubber
4. The western part of Omena area is **not** inhabited because _____.
   A. it has poor climate
   B. it has poor soils
   C. it is a forest reserve
   D. it experiences insecurity
5. The climate in the Western part is _____.
   A. hot and wet B. hot and dry
   C. cool and wet D. cool and dry
6. The type of soil in North Eastern part is _____.
   A. volcanic soil B. clay soil
   C. alluvial soil D. sandy soil
7. Omena town has grown **mainly** due to _____.
   A. the type of soil B. the road junction
   C. the climate D. the police post

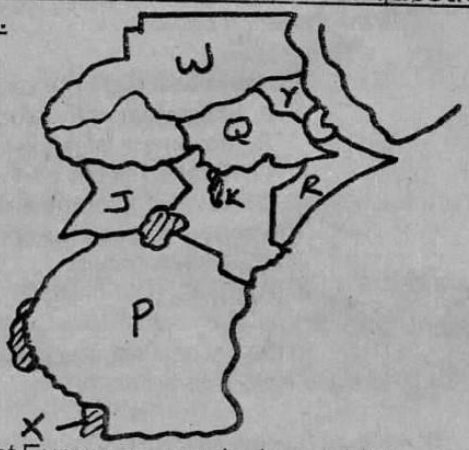

Use the map below to answer questions 8 - 15.

8. The first European country to establish colonial rule in country P was _____.
   A. Britain B. France
   C. Portugal D. Germany
9. The pre-historic site marked K is _____.
   A. Hyrax hills B. Turkana
   C. Koobi Fora D. Olorgesaille

Powered By: www.eeducationgroup.com

10. The country marked **Q** is different from others in Africa because _____.
A. was the only one colonized by French
B. is the only country ruled by a king
C. it is the only country with highlands
D. it is a country where colonial rule was not established

11. The territory marked **R** was colonized by three European countries. The countries were ____.
A. Britain, Germany, France
B. Italy, Portugal, Britain
C. Britain, Italy, France
D. Italy, Britain, Germany

12. Which are the main producing areas of copper in the country marked **J**?
A. Athi river and Bamburi
B. Hima and Tororo
C. Kakira and Luganzi
D. Hima and Kasese

13. In which year did the country marked **Y** gain independence?
A. 1975 B. 1977 C. 1976 D. 1993

14. The country marked **W** have its capital at ___.
A. Darfur B. Addis Ababa
C. Khartoum D. Juba

15. Name the lake marked **X**.
A. Tanganyika B. Kivu
C. Natron D. Malawi

16. Which type of soil is suitable for the growing of rice, cotton and sugarcane?
A. Volcanic soil B. Black cotton soil
C. Loamy soil D. Alluvial soil

17. Which political party led Zanzibar to independence in 1964?
A. The Zanzibar National party
B. Afro-Shirazi party
C. The Zanzibar and Pemba party
D. The Zanzibar peoples party

18. In Kenya, elections are held after every ____.
A. 4 years B. 5 years
C. 10 years D. 12 years

19. Below are contributions of a prominent leader in Africa.
(i) Resisted Italian invasion on his country
(ii) He trained his army in France
(iii) He abolished slavery in his country
(iv) He helped in the formation of O.A.U
The leader described above is _____.
A. Haile Selassie B. Julius Nyerere
C. Nelson Mandela D.GamalAbdel Nasser

20. Which one is not a quality of a good marriage?
A. Love B. Respect
C. Tolerance D. Unfaithfulness

21. Which of the following instruments is correctly matched with the element it measures?
A. Anemometer - Wind direction
B. Barometer - Pressure
C. Thermometer - Humidity
D. Hygrometer - Rainfall

22. The cheapest method of fish preservation is by _____.
A. canning B. freezing
C. deep frying D. sun drying

23. The time in Wajir at 40°E is 8.30a.m. What is the time at Douala 10°E?
A. 6.30a.m B. 9.30a.m
C. 10.30a.m D. 6.30p.m

24. Banking, insurance, hotel and catering fall under a category of industries known as ____ industries.
A. tertiary B. assembling
C. processing D. manufacturing

25. Which country in Africa is still ruled by a king?
A. Libya B. Egypt
C. Ethiopia D. Swaziland

26. Which among the following is not a traditional way of observing weather?
A. Behaviour of some animals
B. Observing the sky
C. Shedding of leaves by some trees
D. Use of a windvane

27. Which is not a current cause of migration in Kenya?
A. Transfers B. Refugees
C. Increased crimes D. Colonisation

28. Three of the following communities belong to Mijikenda. Which one does not?
A. Chonyi B. Pokomo C. Ribe D. Digo

29. Africa lies between longitudes _____.
A. 17°E and 51°W B. 51° E and 17°W
C. 35°S and 37°N D. 37°S and 35°N

30. In Kenya laws are made by _____.
A. The High Court
B. Judicial Service Commission
C. National Assembly
D. Public Service Commission

31. Soda ash in Lake Magadi is mined using a machine known as a _____.
A. derrick B. shaft C. open cast D. dredger

32. ***- Grows in the equatorial***
- Requires humid temperature
- Need sheltering from heavy rain and wind
- Deep well drained fertile soils
The crop that does well in the above condition

is _____.

A. cotton B. sugarcane
C. cloves D. cocoa

33. The following are soil conservation measures. Which one is **not**?
A. Afforestation
B. Cultivating up and down the slope
C. Contour ploughing
D. Terracing

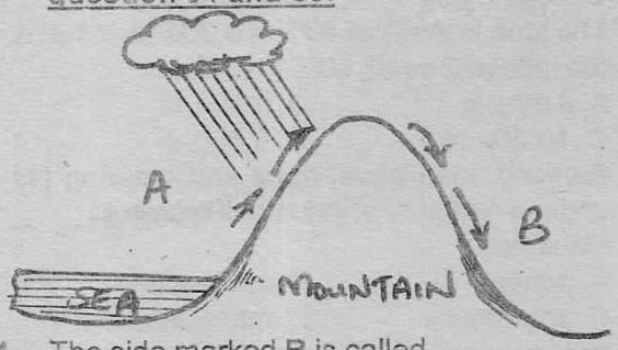

Use the diagram below to answer question 34 and 35.

34. The side marked B is called _____.
A. windward side B. leeward side
C. wind shadow side D. rainfall side

35. In which of the following counties is above rainfall **likely** to occur?
A. Nyandarua B. Lamu
C. Homabay D. Mombasa

36. Three of the following communities were ruled by a council of elders **except.**
A. Agikuyu B. Ameru
C. Abawanga D. Abagusii

37. The following are duties of the school management committee. Which one is **not**?
A. Initiating development projects in the school
B. Employing non teaching staff
C. Ensuring good utilization of school funds
D. Disciplining teachers in the school

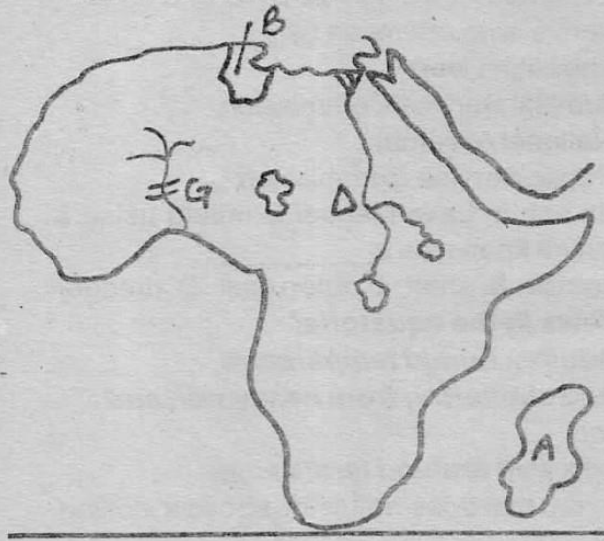

Use the map of Africa below to answer questions 38 42.

38. The **main** objective of establishing the river project marked **G** was to _____.
A. attract tourists
B. provide water for irrigation
C. provide good fishing ground
D. produce hydro electric power

39. The major crop grown in the irrigation scheme marked **D** is _____.
A. sugarcane B. rice
C. seed maize D. cotton

40. The country marked **A** was colonized by _____.
A. France B. Britain
C. Germany D. Portugal

41. The feature formed at the mouth of the river marked **C** is called _____.
A. estuary B. lagoon C. confluence D. delta

42. The country marked **B** has its capital at _____.
A. Tripoli B. Algiers C. Tunis D. Cairo

43. The following are principles of democracy **except.**
A. to promote freedom of the people
B. to encourage equal opportunity for investment for all
C. to ensure just and fair trial for all
D. to ensure the gap between the rich and the poor widens

44. The following are ways of demonstrating patriotism **except**.
A. criticizing bad government policies and suggesting solutions
B. paying taxes promptly
C. participating in conservation of environment
D. encouraging smuggling of goods

45. The following are problems facing forestry in Kenya today. Which is the **main** one?
A. Fire outbreaks B. Human activities
C. Pest and diseases D. Mono cropping

46. The **main** reasons why newspapers are **mainly** sold in towns is because _____.
A. there's good market
B. more people are learned
C. town dwellers are near the printing
D. many people in rural areas do not like reading

47. The following are pre-historic sites. Which one is **not**?
A. Olduvai Gorge B. Ntusi
C. Malka Mari D. Kariandusi

48. A situation where days and nights are equal is known as _____.
A. winter solstice B. summer solstice
C. equinox D. autumn

49. The following are benefits and problems of dairy farming.
(i) Pest and diseases
(ii) Promotes the growth of industries
(iii) Delayed payments
(iv) Poor infrastructure
(v) Competition from imported dairy products
(vi) Creates employment
Which one is the combinations of problems only?
A. iii, i, v B. i, vi, iv C. iii, ii, i D. v, iii, vi

50. The main cause of Bantu movement from their original settlement area was _____.
A. lack of fertile lands
B. overpopulation in the region
C. harsh climatic conditions
D. need for grazing lands

51. The following are positive ways through which people interacted in the past except.
A. games and sports B. trading
C. wars and raids D. intermarriages

52. The following are functions of a clan in the past. Which one is not?
A. Comforting one another during sad occasions
B. Giving someone a sense of belonging
C. Assisting the needy among clan members
D. Providing formal education to the children of the clan

53. The main reason why ECOWAS was formed in 1975 was _____.
A. to expand transport among member states
B. to facilitate movement of people
C. promote trade among member states
D. enable members assist each other in times of need

54. The system used by British to administer Northern Nigeria was known as _____.
A. Association B. Assimilation
C. Indirect rule D. Direct rule

55. The following factors led to expansion of the Old Ghana kingdom. Which one is not?
A. They were sorrounded by weak neighbours
B. They had good fertile land for farming
C. They had a lot of wealth from the Arabs
D. They had efficient administrative strategies

56. As a result of treating the British well, Nabongo Mumia _____.
A. was made a paramount chief
B. was given a lot of cattle
C. was made a custodian of the Wanga culture
D. was made a British governor

57. A factory which imports parts and uses them to make vehicles is an example of _____.
A. service industry
B. processing industry
C. assembling industry
D. manufacturing industry

58. The main reason why natural forest should be preserved is to _____.
A. Preserve sources of timber
B. Preserve sources of herbal medicines
C. Preserve soil fertility
D. Preserve the indigenous trees

59. The following are functions of a school motto. Which one is not?
A. It gives courage to learners
B. It encourages pupils to achieve their goals
C. It outlines the activities in a school
D. It challenges pupils to work hard

60. Beef farming in Kenya is practised in areas that _____.
A. are cool and wet
B. have high population
C. have black cotton soils
D. have open grasslands

C.R.E

61. According to the Genesis stories, why did God create a woman?
A. To work for man
B. To give man companionship
C. To give birth
D. To work for man

62. Who among the following prophets is known as the prophet of doom?
A. Isaiah B. Hosea
C. Jeremiah D. Ezekiel

63. Abraham is an important man in Christian faith mainly because he _____.
A. obeyed God
B. made a covenant with God
C. was the father of Israelites
D. is an ancestor of the Israelites

64. The Lord was angry with Saul because he _____.
A. had disobeyed him
B. wanted to kill David
C. became close to Samuel
D. married many wives

65. According to Christian teaching the greatest fruit of the Holy spirit is _____.
A. love B. faith C. joy D. hope

66. After baptism the Holy spirit came to Jesus in form of a _____.
A. dove B. rainbow C. cross D. fire

67. From the incident when Jesus, washed his disciples feet Christians learn that they should be _____.
A. courageous B. obedient
C. caring D. humble

68. When Moses left Midian to go to Egypt, it shows that he was _____.
A. obedient B. courageous
C. brave D. wise

69. Jesus promised His disciples that they would be filled with the Holy spirit in _____.
A. Bethany B. Jerusalem
C. Nazareth D. Jericho

70. Who among the following judges of Israel offered a human sacrifice?
A. Ehud B. Othniel
C. Ebimelech D. Jephthah

71. The **main** value considered in a girl for marriage in traditional African societies is _____.
A. hardwork B. beauty
C. love D. education

72. Who addressed a large crowd on the day of Pentecost?
A. Paul B. Stephen C. John D. Peter

73. Which one of the following is **not** a fruit of the Holy spirit?
A. Peace B. Joy
C. Faith D. Self control

74. Which one of the following gospel books is the **most** orderly?
A. Luke B. John C. Mark D. Matthew

75. Which of these is **not** a result of fear of God?
A. Blessing B. Fame
C. Courage D. Long life

76. Who among the following was promised the great nation?
A. Moses B. Abraham
C. David D. Peter

77. God gave us talents to _____.
A. please ourselves
B. make ourselves rich
C. laugh at others
D. share with other people

78. The word covenant means _____.
A. punishment B. stealing
C. agreement D. hunger

79. Who among the following disciples of Jesus baptised the Ethiopian Eunuch?
A. John B. Peter C. Philip D. James

80. The names given to God in traditional African communities **mainly** show _____.
A. power and actions B. prosperity and fame
C. anger and revenge D. existence and duty

81. Happy are those who mourn, God will _____.
A. punish them B. comfort them
C. bless them D. reward them

82. Christians work together **mainly** because __
A. they went to be popular
B. they want to be powerful
C. of their belief in Jesus and God
D. they have no choice

83. Which one of the following places did Jesus pray in agony?
A. Jordan B. Egypt
C. Mount Olives D. Golgotha

84. **"This is my own dear son, with whom I am pleased."** These words were heard during _____.
A. death of Jesus
B. birth of Jesus
C. the baptism of Jesus
D. the transfiguration

85. Saint Paul earned his living by making_____.
A. making tents
B. teaching
C. preaching the word of God
D. writing epistles

86. The following were once refugees in Egypt **except.**
A. Jesus B. Isaac C. Joseph D. Mary

87. The **main** reason why we work is _____.
A. get paid
B. fulfil God's command
C. earn money for living
D. conserve the environment

88. In traditional African communities children are taught their customs **mainly** by _____.
A. age mates B. brothers and sisters
C. grandparents D. aunts and uncles

89. Which one of the following books of the new testament is prophetic?
A. Roman B. Revelation
C. Malachi D. Hebrews

90. Which one of the following statements about the church is found in the Apostles Creed?
A. The church is holy
B. The church is the body of Christ
C. The church is a worshipping community
D. The church is the bride of Christ

PRECIOUS STAR EXAM SERIES

STANDARD 8 - YEAR - 2015

SCIENCE

{001}

Time: 1Hr : 40 Min

READ THESE INSRUCTIONS CAREFULLY

1. *You have been given this question paper and a separate answer sheet. the question paper contains 50 questions.*

2. *Do any neccessary rough work in this paper.*

3. *When you have chosen your answer, mark it on the **ANSWER SHEET**,not in this question paper.*

HOW TO USE THE ANSWER SHEET

4. *Use an ordinary pencil only.*

5. *Make sure that you have written on the answer sheet.*

YOUR INDEX NUMBER
YOUR NAME
NAME OF YOUR SCHOOL

6. *By drawing a dark line inside the correct numbered boxes mark your full Index Number (i.e School Code Number and three- figure Candidate's Number) in the grid near the top of the answer sheet.*

7. *Do not make any marks outside the boxes.*

8. *Keep the sheet as clean as possible and **DO NOT FOLD IT.***

9. *For each of the questions 1 - 50 four answers are given. The answers are lettered **A, B, C, D**. In each case only **ONE** of the for answers is correct. Choose the correct answer.*

10. *On the answer sheet the correct answer is to be shown by drawing a dark line inside the box in which the letter you have choosen is written.*

Example:-
In the Question booklet:

17. Which one of the following is **NOT** a reason for lighting a house?
A. To feel warm
B. To read comfortably
C. For safety purposes
D. To discourage pests
The correct answer is C (or)
On the answer sheet:
3. [A] [B] [C] [D] 17. [A] [B] [C] [D] 23. [A] [B] [C] [D] 33. [A] [B] [C] [D] 43. [A] [B] [C] [D]

In the second set, the box with letter A printed in it is marked.

11. *Your dark line **MUST** be within the box.*

12. *For each question **ONLY ONE** box is to be marked in each set of four boxes.*

This question paper consists of 6 printed pages
Candidates should check the question paper to ensure that all the pages are printed as indicated and no questions are missing

TURN OVER

1. When breathing out, the following activities take place.

   (i) Volume of chest cavity decrease
   (ii) Ribs move downwards and inwards
   (iii) Lungs contract
   (iv) Diaphragm muscles relax

   The **correct** order in which these activities occur is _____.

   A. i, ii, iii, iv
   B. ii, iv, i, iii
   C. iv, iii, ii, i
   D. ii, iii, iv, i

2. During breathing the gases exchanged in alveoli are _____.

   A. oxygen and carbon monoxide
   B. nitrogen and air
   C. oxygen and carbon dioxide
   D. hydrogen and oxygen

3. Digestion of food starts in the _____.

   A. stomach
   B. oesophagus
   C. duodenum
   D. mouth

4. From which chamber of the heart is blood pumped to the lungs?

   A. Left ventricle
   B. Right ventricle
   C. Left auricle
   D. Right auricle

5. Amount of rainfall is measured in _____.

   A. millilitres
   B. centimetres
   C. millimetres
   D. cubic metres

6. Some examples of inhalants include _____.

   A. glue and alcohol
   B. petrol and mandrax
   C. petrol and cobblers glue
   D. cocaine and mandrax

7. Which of the following is **not** an important factor to consider when buying medicines?

   A. Required dose
   B. Date of manufacture
   C. Doctor's prescription
   D. Expiry date

8. Which of the following statements about HIV/AIDS is **true**?

   A. During the window period tests do not show the presence of HIV in the blood
   B. HIV and AIDS are the same
   C. Mosquitoes bed bugs and lice can spread HIV
   D. HIV only affects homosexuals and prostitutes

9. The soil has a high water retention capacity is good for _____.

   A. building
   B. farming
   C. modelling
   D. construction

10.

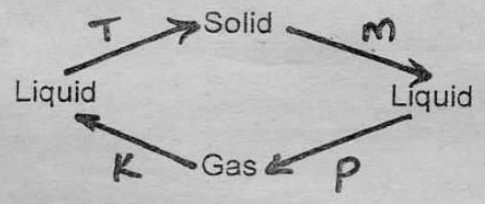

The diagram below shows changes of state in water. Which letter represents the process of condensation?

   A. K
   B. P
   C. M
   D. T

11.

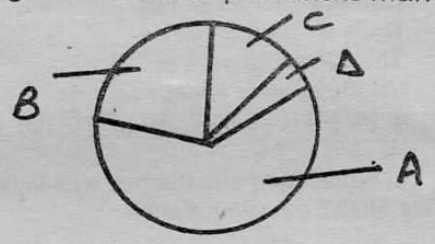

In the diagram below, the gas that is used by legumes to make proteins is marked.

12. Which of the following substances is **not** soluble in water?

   A. Cocoa
   B. Sugar
   C. Salt
   D. Glucose

13. A method of controlling livestock parasites in which medicines are **not** necessary is _____.
A. deworming
B. rotational grazing
C. dipping
D. spraying

14. A weed which produces fruits which are yellow when ripe, have thorns on its stem, branches and on parts of the leaf is _____.
A. wandering jew
B. black jack
C. sodom apple
D. mexican merigold

15. The method of grazing in which animals roam from one place to another looking for pasture is known as _____.
A. tethering
B. herding
C. paddocking
D. strip grazing

16. Which of the following foods should a child of four years eat so as to have healthy teeth?
A. Ice cream
B. Milk
C. Chocolate
D. Spinach

17. Heat energy from the sun reaches the earth's atmosphere **mainly** by _____.
A. electric current
B. convection
C. conduction
D. radiation

18. Which of the following mixtures can be separated by picking?
A. Maize flour and iron fillings
B. Salt and soil
C. Sugar and salt
D. Rice and sand grains

19. Which of the following tools can be maintained by applying oil and grease when in use?
A. File
B. Ladder
C. Wheelbarrow
D. Hammers

20. Among the following which material is the **best** conductor of heat compared to the rest?
A. Liquids
B. Air
C. Metal
D. Wood

21.

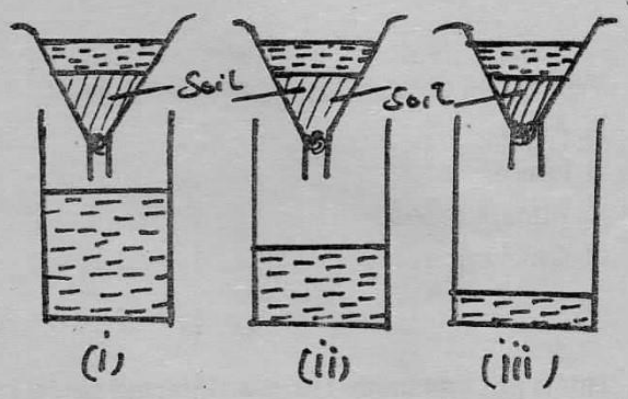

During a science lesson pupils gave the following characteristics of soil. Soil **X** - poor aeration, soil **Q** - best for farming, soil **R** - best drainage. They also did the following experiment and got the results as shown below.

Which soil is **correctly** matched with its results?
A. Q - iii
B. R - i
C. X - ii
D. None

22. Which of the following crops are legumes?
A. Beans and peas
B. Millet and sorghum
C. Groundnuts and cassava
D. Wheat and rice

23. Some pests are classified as field pests while

others are classified as storage pests. Which of the following is a field pest?
A. Weevil
B. Stalk borer
C. Rat
D. Termite

24. The group of drugs taken for the purpose of treating known diseases are _____.
A. curative drugs
B. herbal extracts
C. sedatives
D. stimulants

25. Which of the following is **not** a concentrate?
A. Bone meal
B. Salt lick block
C. Lucerne
D. Fish meal

26. Which one of the following prevent goiter?
A. Fibre
B. Iodine
C. Phosphorous
D. Calcium

27. HIV is **not** transmitted from an infected person to a health person through _____.
A. sexual intercourse
B. blood transfusion
C. visiting V.C.T
D. cutting objects

28. Which one of the following is a leisure use of water?
A. Irrigation
B. Industrial use
C. Watering animals
D. Surfing

29. Three of the following are uses of light in a house. Which one is **not**?
A. Reading
B. Discouraging pests
C. Safety
D. Killing mosquitoes

30. Below are requirements of good health. Which one is **not**?
A. Food
B. Exercise
C. Diseases
D. Sleep

31. Which one of the following is **not** a fodder crop?
A. Cotton seed cake
B. Hay
C. Sweet potato vines
D. Napier grass

32.

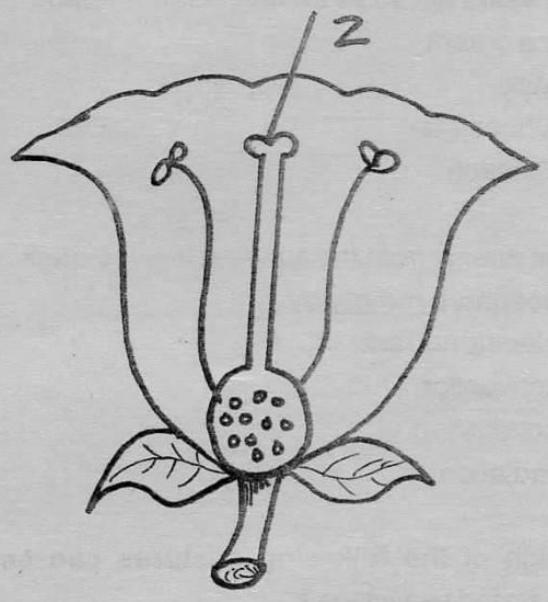

Below is a diagram of a flower. Part 2 helps in _____.

A. producing pollen grains
B. protecting the flower
C. receiving pollen grains
D. fertilization of ovules

33. The pests that burrow in the maize plant while still growing are _____.
A. stalk borers
B. aphids
C. weaver birds
D. cut worms

34. Which one of the following worms can one easily acquire by eating raw meat?
A. Roundworms
B. Tapeworms
C. Liver flukes
D. Hookworms

35. The following statements are **incorrect** about sound **except.**
A. sound travels in a straight line
B. sound does not travel in a vacuum
C. sound travels best in solids
D. sound does not travel in all directions

36. Which one of the following is the **best** method of controlling weeds on a very small plot of vegetables outside the house?
A. Use of herbicides
B. Uprooting
C. Digging out
D. Burning

37. One of the following comprises of a balanced diet. Which one?
A. Apples, eggs, oranges, meat
B. Beans, kales, mangoes, sweet potatoes
C. Rice, banana, maize, cabbage
D. Sausage, potatoes, chicken, cooked bananas

38. Food poisoning can be as a result of_____.
A. poor cooking
B. poor food storage
C. over cooking
D. too much use of salt

39. Which of the following methods of preserving food is modern?
A. Smoking
B. Using honey
C. Canning
D. Salting

40. Which of the following methods of grazing requires the use of temporary fences?
A. Tethering
B. Paddocking
C. Strip grazing
D. Stall feeding

41. One of the following vitamin helps in blood clotting. Which one?
A. Vitamin C
B. Vitamin E
C. Vitamin A
D. Vitamin K

42. What happens when we breath in ?
A. the ribs contract
B. the chest moves upwards and outwards
C. the lungs get inflated
D. the chest moves downwards and outwards

43. The soil that cracks when dry also _____.
A. has the biggest air spaces
B. has the best drainage
C. has the slowest capillarity
D. feels slippery when wet

44. Which one of the following is **not** a beverage crop?
A. Coffee

B. Cotton

C. Cocoa

D. Barley

45.

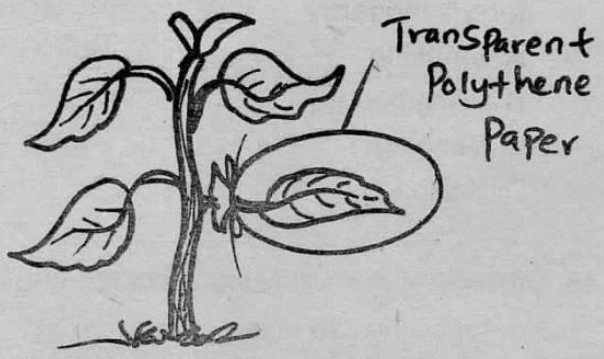

The scientific process that was being investigated in the set up below is known as _____.

A. photosynthesis

B. transpiration

C. fertilization

D. pollination

46. Which one of the following processes **does not** require oxygen for it to take place?

A. Burning

B. Germination

C. Respiration

D. Photosynthesis

47. The following are effects of heat on matter **except.**

A. expansion

B. melting

C. condensation

D. evaporation

48. A solid that dissolve in a given liquid is ____.

A. solute

B. solution

C. soluble

D. solvent

49. A patient suffering from cholera loses a lot of water through _____.

A. sweating and diarrhoea

B. vomiting and diarrhoea

C. diarrhoea and crying

D. tears and sweating

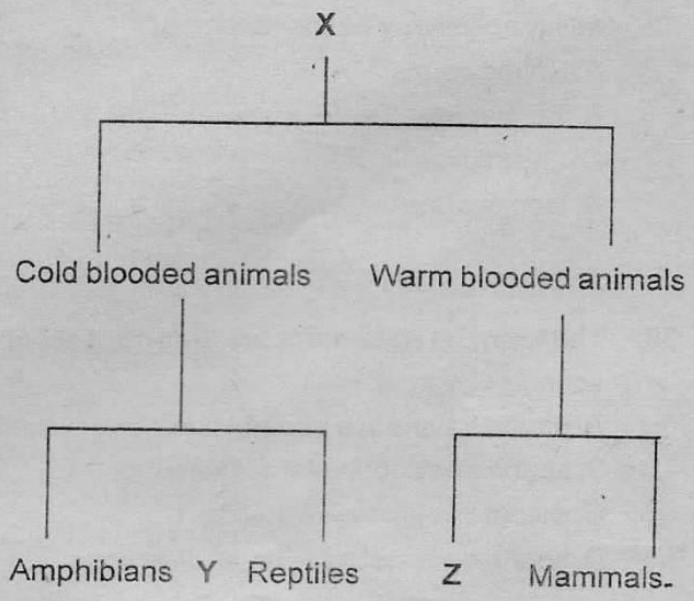

Use the chart below to answer question 50.

50. From the classification shown above X, Y and Z represents.

	X	Y	Z
A.	Living things	Fish	Birds
B.	Animals	Fish	Birds
C.	Invertebrates	Birds	Fish
D.	Vertebrates	Fish	Birds

PRECIOUS STAR EXAM SERIES

DARASA LA NANE - MWAKA - 2015

KISWAHILI : LUGHA

MUDA: 1Saa : Dak 40

SOMA KWA MAKINI MAAGIZO YAFUATAYO

1. *Umepewa karatasi hii ya maswali na karatasi ya kujibia. Karatasi hii ina maswali 50.*
2. *Ikiwa utataka kuandika chochote ambacho si jibu andika katika karatasi hii.*
3. *Ukisha chagua jibu lako lionyeshe katika **KARATASI YA MAJIBU** na wala siyo katika karatasi hii ya maswali.*

JINSI YA KUTUMIA KARATASI YA MAJIBU

4. *Tumia penseli ya kawaida.*
5. *Hakikisha ya kwamba yafuatayo umeandika katika karatasi ya majibu.*

NAMBA YAKO YA MTIHANI
JINA LAKO
JINA LA SHULE YAKO

6. *Kwa kuchora kistari katika visanduku vyenye namba zinazokuhusu, onyesha namba yako kamili ya mtihani (yaani namba ya shule, na zile namba tatu za mtahiniwa) katika sehemu iliyotengwa mwanzo wa karatasi ya majibu.*
7. *Usitie alama zozote nje ya visanduku.*
8. *Iweke safi karatasi yako na usiikunje.*
9. *Kwa kila swali 1-50 umepewa majibu manne. Majibu hayo yameonyeshwa kwa **A,B,C,D**. Ni jibu **MOJA** tu kati ya hayo manne ambalo ni sahihi. Chagua jibu hilo.*
10. *Kwenye karatasi ya majibu, jibu sahihi lionyeshwe kwa kuchora kistari katika kisanduku chenye herufi uliochagua kuwa ndilo jibu.*

Mfano:-
Katika karatasi ya maswali:

19. Mtoto wa mwisho kuzaliwa huitwa _____
A. Bebi
B. Mziwanda
C. Kimwisho
D. Kifungua mimba
Jibu sahihi ni B

9. [A] [B] [C] [D] 19. [A] [B] [C] [D] 29. [A] [B] [C] [D] 39. [A] [B] [C] [D] 49. [A] [B] [C] [D]

Katika visanduku vinavyoonyesha majibu ya swali namba 19, kisanduku cheye herufi B ndicho kilichochorwa kistari

11. *Chora kistari chako vizuri, kistari chako kiwe cheusi na kisijitokeze nje ya kisanduku.*
12. *Kwa kila swali, chora kistari katika kisanduku kimoja tu kati ya visanduku vinne ulivyopewa.*

Kitabu hiki cha maswali kina 6 zilizopigwa chapa.

FUNGUA UKURASA

Soma vifungu vifuatavyo. Vina nafasi 1 - 15. Kwa kila nafasi chagua jibu lifaalo zaidi kati ya yale uliyopewa.

Kilimo ni sekta muhimu ___1___ . Baada ya mimea kuchipuka mkulima hana budi ___2___ ili kuikinga dhidi ya magugu na vimelea vingine ambavyo ___3___ vikawa hatari kwa mimea. ___4___ pia huendelezwa katika sehemu nyingine. Wanyama hawa huogeshwa ndani ya ___5___ ili kuwaua wadudu waharibifu. Kilimo kikiendelezwa sehemu za mashambani tutapunguza ___6___ mijini na watu wanaotafuta kazi. Vijana wanaokipuuza kilimo watiwe ___7___ kuzistawisha sehemu zao.

1. A. kati ya nchi B. katika nchini C. katika nchi D. kati ya nchini
2. A. kuipogoa B. kuipalilia C. kuipura D. kuipulizia
3. A. huja B. vimekuja C. vimeenda D. huenda
4. A. Ufugaji B. Ufungaji C. Uwekaji D. Uwekezaji
5. A. vidimbwi B. majosho C. mito D. maziwa
6. A. uhamaji B. uhamishaji C. uhamishwaji D. uhamiaji
7. A. hima B. hamazo C. shime D. kapuni

Mtoto ___8___ haki anuwai. Anastahili ___9___ vizuri ili kuifaa jamii ___10___. Tabia ya mtoto ___11___ na jamii. Hivyo tunaweza kudai kuwa mtoto ni zao la jamii. ___12___ mtoto ana haki ya lishe bora ___13___ nguvu, yaani, ___14___, na kumwezesha kujikinga na maradhi kama vile ___15___. Ugonjwa huu husababishwa na kula mlo ambao una upungufu wa viinilishe.

8. A. hana B. ana C. haina D. bila
9. A. kutuzwa B. kupakatwa C. kukidhiwa D. kupuuzwa
10. A. yetu B. yake C. yangu D. yenu
11. A. huathirika B. huathiri C. huathiriana D. huathiriwa
12. A. Aidha B. Aghalabu C. Yamkini D. PSengine
13. A. litakaompa B. itakaompa C. litakalompa D. itakayompa
14. A. azma B. ilhamu C. siha D. hima
15. A. safura B. utapiamlo C. surua D. tetekuwanga

Kutoka swali la 16 mpaka 30, chagua jibu lililo sahihi.

16. "Kazi yangu ilifanywa vyema." Mwalimu alisema. Sentensi hii katika usemi wa taarifa ni _____.
    A. Mwalimu alisema kuwa kazi yangu ilifanywa vyema
    B. Kazi yangu ilifanywa vyema ndivyo mwalimu alisema
    C. Aliuliza ikiwa kazi yake ilifanywa vyema
    D. Mwalimu alisema kuwa kazi yake ilifanywa vyema

17. **Ukubwa na wingi wa:-**
    Mtoto anacheza ngoma ni _____.
    A. Toto linacheza goma
    B. Vitoto vinacheza vigoma
    C. Matoto yanacheza magoma
    D. Watoto wacheza goma

18. Ni methali gani kati ya hizi ina maana tofauti?
    A. Udongo uwahi uli maji
    B. Samaki akioza ni mtungo pia
    C. Samaki mkuje angali mbichi
    D. Ngozi ivute uli maji

19. Neno 'uteo' liko katika ngeli gani?
    A. U - I
    B. U - ZI
    C. U - U
    D. I - ZI

20. Sentensi isiyotoa kitawe cha shinda ni _____.
    A. Debe shinda haliachi kutika
    B. Tumeshinda hapa kutwa nzima
    C. Tumeshinda hapa usiku kucha
    D. Tulishinda mbio za masafa marefu

21. Carol na Ben ni wana wa Bi. Winnie. Carol na Ben wataitana _____.
    A. mpwa
    B. umbu
    C. mkoi
    D. shemeji

22. Lo! Masalale! ni mfano ya _____.
    A. vihisishi
    B. viulizi
    C. vihusishi
    D. viwakilishi

23. Malale huambukizwa na_____ nayo matende husababishwa na _____.
    A. mbu, utitiri
    B. mbung'o, mbu
    C. utiriri, mbung'o
    D. mbung'o, funza

24. Jua huchwea _____.
    A. Mashariki
    B. Magharibi
    C. Kusini
    D. Kaskazini

25. Tusui tatu huandikwa _____.
    A. $^3/_9$
    B. $^3/_6$
    C. $^3/_1$
    D. $^3/_7$

26. **Kanusha:-**
    Wewe husoma kila siku.
    A. Wewe hausomi kila siku.
    B. Wewe husomi kila siku.
    C. Wewe husomwi kila siku.
    D. Wewe sikusoma kila siku.

27. Ni methali ipi yenye maana sawa na samaki akioza ni mtungo pia?
    A. Samaki mkunje angali mbichi.
    B. Mkulima ni mmoja walaji ni wengi.
    C. Nazi mbovu harabu ya nzima.
    D. Wengi wape.

28. Gari limeegeshwa kando ya barabara. Kando ya ni sehemu ya sentensi iitwayo _____.
    A. kihisishi
    B. kielezi
    C. kiwakilishi
    D. kihusishi

29. Ndege kumi walitua. Kerubo alitupa jiwe na kumwua mmoja. Walibaki wangapi mtini?
    A. 1
    B. 9
    C. 10
    D. 0

30. Mwalimu wetu ana gari _____.
    A. ingine mpya
    B. jingine jipya
    C. zingine mpya
    D. lingine mpya

Soma habari hii kisha ujibu maswali 31 - 40.

Ulikuwa usiku wa aina yake na kila mmoja alikuwa na furaha isiyo na mizani wala vipimo katika kusubiri kuuona mwaka mpya. Siku hii **daima dawamu** huwa yenye shamrashamra za kukata na shoka duniani kote.

Wenye akili razini hujibwagaza na kutafakari ni mambo yapi waliyofanikiwa kuyatekeleza na kuyatimiza katika mwaka mzima unaomalizika na kujiwekea malengo watakayoyafanya katika mwaka mpya utakaobisha hodi.

Wale ambao yaliwaendea shwari, huwa na muda mwafaka wa kujihongera wenyewe kwenye ufanisi wao. Wengine humshukuru Mungu kwa nderemo na bashasha kwa kuwa na siha njema mwaka wote na kuwaweka katika hali ya **hamsa wa ishirini**, kwani kuishi ni suna na mapenzi ya jaua. Isitoshe wakati waliofanikiwa wakishangilia chuma yao ya mwaka mzima na kuomba mwaka mpya ulete neema zaidi, kwa waliomaliza mwaka mikono mikavu kwa sababu kuwaendea mvange husherehekea kuondoka kwa mwaka huo ambao kwao ni nuksi feli mbi. Hawalipui fataki kwa sababu hizo, kila mwenyenacho na msonacho hujimwayamwaya kwa ufurufu na starehe zake. Ama kweli ukipata na kukosa shukuru Muumba wa nyote.

---

31. Kila mmoja alikuwa mwenye furaha kwa sababu gani?
    A. Alikuwa amechoshwa na mwaka uliopita
    B. Ilikuwa kawaida watu kufanya hivyo
    C. Alikuwa nwenyenacho
    D. Alikuwa na furaha ya kuulaki mwaka mpya

32. Ulikuwa ni usiku wa aina yake kumaanisha kuwa ulikuwa usiku _____.
    A. wa mwisho
    B. wa kipekee
    C. wa kwanza
    D. wa manane

33. Mwenye akili razini ni mtu yupi?
    A. Timamu
    B. Wazimu
    C. Kichaa
    D. Mjinga

34. **Daima dawamu** kama ilivyotumika humaanisha _____.
    A. kidogo tu
    B. siku nzuri
    C. zamani
    D. milele

35. Ni usemi upi sahihi kulingana na ufahamu huu?
    A. Wote walisherehekea namna ya uwezo wao
    B. Wote walisherehekea sawa
    C. Wenye nacho hawakusherehekea ipasavyo
    D. Wanacho walisherehekea ufanisi wao mwaka uliopita

36. Mambo **kuwaendea mvange** ni sawa na kusema mambo kuwaendea _____.
A. vizuri
B. kombo
C. vyema
D. walivyotaka

37. Mwenyenacho ni _____.
A. kapera
B. maskini
C. tajiri
D. hohehahe

38. Jina lingine lenye maana sawa na Mungu si _____.
A. Mola
B. Rabana
C. Maulana
D. Mtume

39. Wengi walimshukuru Mungu kwa kuwaweka hali ya **hamsa wa ishirini** yaani _____.
A. kujiweza kikamilifu
B. kuishi tena wangali hai duniani
C. buheri wa afya
D. kuwa na pesa nyingi

40. Habari hii ingethibitiwa kwa methali ipi?
A. Akufaaye kwa dhiki ndiye rafiki
B. Mbio za sakafuni huishia ukingoni
C. Mwenye shibe hamjui mwenye njaa
D. Mnyonge kupata ni mwenye nguvu kupenda

Soma habari hii kisha ujibu maswali 41 - 50.

Taarab ni aina ya muziki wenye asili ya mahadhi ya mwambao wa pwani wa Afrika Mashariki. Ni muziki unaopendwa hasa katika miji ya Mombasa, Lamu, Malindi, Kwale, Unguja, Pemba, Tanga na Dar-es-Salaam. Katika taarab huwa kuna bendi (kikosi cha wapigaji ala za muziki). Ala zenyewe huwa tele lakini zisizokosekana ni : udi, fidla, vayolini, nzumari, kodiani, vijigoma na vitari.

Wapigaji ala hizi huwa takribani korija au zaidi kidogo. Huvaa nguo sare moja, isipokuwa kiongozi wao. Wapigaji wote aghalabu ni wanaume, ingawaje waimbaji mara nyingi huwa wanawake. Hii ni kutokana na sauti zao nyororo au mwanana zinazoingia mpaka nyoyoni na kumtoa nyoka pangoni.

Uzuri wa taarab na sifa zake ni katika mambo matatu. Kwanza, ni ule uwiano wa wapigaji wa ala hizo, jinsi chombo kinavyotembea na mwisho kuungana pamoja. Pili, jinsi mbalimbali zinavyopewa fursa ya

kujitokeza ili mpigaji yule aonyeshe ubingwa wake. Tatu, ni wimbo wenyewe jinsi mashairi yalivyopangwa na kufuma kitu fulani mbali na muziki na sauti ya mwimbaji.

Taarab asili haichezwi kata bali wasikilizaji hukaa tuli kama maji ya mtungini. Lakini maneno yakiwalewesha na kuwagusa nyoyo, basi wasikilizaji huenda jukwaani ili kumtuza mwimbaji pesa au mpigaji au fulani aliyewavutia kwa kuonyesha uhodari wa kupiga ala au utamu wa muziki . Siku hizi ala za kisasa zimeingizwa ndani ya taarab ingawa hazipewi umbele mkubwa. Tarumbeta, saksofoni, gitaa, klaraneti na ogani ni katika hizo zinazojiingiza kimabavubavu. Pamoja na hayo, taarab bado inaendelea kuwa ni pumbao au pumbazi harusini na katika hafla mbalimbali za furaha na **taadhima.**

41. Kwa nini kiongozi huvaa nguo tofauti na wenzake?
A. Ili kumtofautisha na wengine
B. Ili kufurahisha wasikilizaji
C. Ili aweze kupiga ngoma
D. Ili awe mrembo sana

42. Wanawake hufanya nini katika kikosi?
A. Hupiga ngoma
B. Huimba taarabuni
C. Hupika mlo
D. Huwatuza wanaume

43. Sentensi ipi si kweli?
A. Gitaa si kati ya ala za asili za taarab
B. Taarab hutumiwa pia katika misiba
C. Wanawake si wapigaji ala bali ni waimbaji
D. Wasikilizaji taarab za asili hawachezi jukwaani

44. Ala hizi za muziki huchezwaje?
Tarumbeta, nzumari na saksofoni
A. Kupigwa
B. Kupulizwa
C. Kufuma
D. Kukwaruza nyuzi

45. Ni ala gani zinazopatikana katika taarab?
A. Vigoma, vitari, marimba, zeze
B. Filimbi, marimba, vayolini, zeze
C. Njuga, kodiani, ngoma, udi
D. Udi, fidla, vayolini, nzumari, kodiani

46. Kisawe cha neno **taadhima** ni _____.
A. heshima
B. huzuni
C. masikitiko
D. mawazo

47. Tunasema kuringa kama tausi, pia tunasema sauti nyororo kama _____.
A. kasuku
B. njiwa
C. chiriku
D. ninga

48. **Kamilisha methali ifuatayo:-**
_____ hazilii ila kwa viganja viwili.
A. Miguu
B. Miundi
C. Kofi
D. Meno

49. Kinyume cha neno **"pwani"** ni _____.
A. bonde
B. bara
C. mlima
D. miinuko

50. Mada mwafaka ya ufahamu huu ni _____.
A. Taarab
B. Zana za vita
C. Vifaa vya ufundi
D. Ala za zaraa

Read the passage below. It contains blank spaces . Choose the best alternative from the choices given.

One of the first parents of the Agikuyu were Gikuyu and Mumbi. __1__ first child, a son, was called Mwangi. The second son was called Mwaura. __2__ were followed by __3__ daughters and other sons.

__4__ these children grew up, Mwene Nyaga (God) __5__ them with wives and husbands __6__. __7__, they multiplied and __8__ in number, __9__ the population grew large enough to __10__ a chiefdom. Gikuyu became their first chief __11__ ruled justly for many years.

When Gikuyu died __12__ old age, Mwangi __13__ the chiefdom and __14__ his father, he was a fair ruler. Mwaura his brother enjoyed hunting and looking __15__ the animals.

1.	A. Their	B. They	C. The	D. There
2.	A. He	B. That	C. Those	D, Those
3.	A. more	B. many	C. much	D. a few
4.	A. While	B. As	C. When	D. Then
5.	A. provided	B. got	C.gave	D. offered
6.	A. consecutively	B. consequently	C. concurently	D. respectively
7.	A. On time	B. In time	C. Into time	D. With time
8.	A. decreased	B. diminished	C. added	D. increased
9.	A. untill	B. unless	C. until	D. lest
10.	A. build	B. form	C. construct	D. give
11.	A. but	B. and	C. which	D. then
12.	A. of	B. at	C. in	D. on
13.	A. took under	B. took on	C. took over	D. took by
14.	A. as	B. like	C. unlike	D. alike
15.	A. for	B. at	C. into	D. after

For questions 16 - 17, choose the correctly spelt word.

16. A. Proffession
    B. Profesion
    C. Profession
    D. Proffesion

17. A. Recommendation
    B. Reccomendation
    C. Recomendation
    D. Reccommendation

In questions 18 - 20, choose the word that means the same as the underlined word.

18. Sunday is usually a **bright day.**
    A. clear
    B. hot
    C. warm
    D. calm

19. The present he bought for me was **cheap.**
    A. easy
    B. faulty
    C. inexpensive
    D. ugly

20. It is **unkind** to kill animals unnecessarily.
    A. wrong
    B. cruel
    C. evil
    D. unforgivable
    D. Many cows, in the country however, have humps.

In questions 21 - 22, choose the correctly punctuated sentence.

21. A. She said, "We are going home.?
    B. She said, "We are going home."
    C. "She said We are going home."
    D. She said "We are going home."

22. A. Many cows in the country, however, have humps.
    B. Many cows in the country however, have humps.
    C. Many cows in the country, however have humps.

24. We have to put _____ his slow reading.
    A. up
    B. with
    C. up with
    D. on

Give the correct tense in question 25.

25. The athletes had _____ round the field twice.
    A. run
    B. ran
    C. runned
    D. ranned

Read the following passage carefully and then answer questions 26 - 37.

The work place is full of examples of people who are highly motivated and easily move loads of work **enthusiastically.** At the other end is a group of employees who do not engage in any serious work throughout the day but always give the picture of someone who has just been **liberated** from war tired, rugged and demotivated. The clearest explanation for all this is the employees mind set.

There are some employee's whose motivation levels are so high that their working day always turns out successfully. We also sometimes have a nervous breakdown for reasons not related to the workplace. Intense stress or loss easily causes a nervous breakdown. Job insecurity, harassment and loss of health might lead to extreme mental and physical exhaustion. People who complain about burnout or exhaustion are, therefore not necessarily overworked.

Rather, it is indicated that there has been loss of something which **triggers** their feelings of being overwhelmed. We therefore need to recognise that each individual worker has a different threshhold for stress and burn out.

We also need to appreciate that some people are likely to feel as if they are suffering from burn out when in reality it is just that something at the work place is not right. The working environment might not be conducive or the employee might be engaged in the wrong work for him. The management of the company should identify and rectify the problem before things get worse.

The challenge is on managers to ensure they consistently monitor their team members performance and get the best out of workers. At the same time, the managers should maintain excellent welfare activities around their workers.

26. According to the passage, who does more work?
A. All employees
B. Motivated employees
C. Young and energetic employees
D. Experienced employees

27. The word **enthusiastically** in paragraph one means _____.
A. with energy and interest
B. aggressively
C. exhaustedly
D. wearily

28. How does the writer explain the presence of both motivated and demotivated employees?
A. High motivation
B. The work place
C. Employees mind set
D. Poor working conditions

29. Why do some employees working day turn out successful?
A. They earn more money
B. They have more expenses
C. They are not successful in future
D. They are highly motivated

30. What can easily cause a nervous breakdown?
A. Great stress
B. Great loss
C. Too little work
D. Intense stress or less

31. Which of these cannot lead to extreme mental and physical exhaustion?
A. Job
B. High salary
C. Loss of health
D. Harassment

32. People who complain about being burntout?
A. are always overworked
B. are not necessarily overworked
C. are lazy
D. are very hardworking

33. According to the passage, what does the word **triggers** in the paragraph three mean?
A. Set off
B. Sets out
C. Sets into
D. Sets about

34. All the following statements are false **except.**
A. each worker has the same motivation
B. some workers are less motivated than others
C. motivation at work place is not vital
D. different workers have different levels of motivation

35. The work of management when things get worse is to _____.
A. sack workers
B. listen to personal problems
C. rectify things before they get worse
D. none of above

36. Which one cannot be used in place of monitor?
A. Assess
B. Evaluate
C. Motivate
D. Observe

37. All these are forms of motivation **except.**
A. good salary
B. conducive environment
C. harassment
D. amicable workmates

Read the following passage carefully and then answer questions 38 - 50.

One of the reasons why students fail to study effectively and do their assignments as expected is because they put off to the last possible minute. On any given day, there are a number of things you have in plan to do. However, lack of drive to start doing even the first one could stall the doing of all the others. Students always say, "I'll do it soon ..... I'll do it after break. In the end, everything is postponed and carried forward to the following day. This problem is called procrastination.

If procrastination is not checked, it could ruin your school, personal or social life so is a common problem and is referred to as "the thief of time." One major cause of this is poor time management. This occurs when you fail to plan your time well and establish what you need to do in a given time frame. Planning how to start as time ticks away is failure to utilise the time well. If you did not plan to plan, then you have no business using time to plan-just get started.

Laziness can also make one procrastinate. Simple tasks will look overwhelming as long as you have not got started. Almost always postponing it will seem the better **option.** Another major cause is stress. Many people cannot start doing even simple things when they have some worries or are anxious over something.

Overcoming procrastination is not a major problem. The first thing is for you to accept that procrastination is there. Set yourself realistic goals and develop a strong will to remain focused on what you intend to do. Look for other ways of reducing stress in your life by ensuring you have time off to relax.

Learn to motivate yourself by moving. You may also reward yourself after completing a specific task and you could also punish yourself for failing to complete a task.

38. The word **postponed** as used in the first paragraph can be replaced by the phrasal verb _____.
A. put out
B. put off
C. put away
D. put into

39. Failure to study effectively and do assignments is _____.
A. the main cause of procrastination
B. the only reason why students fail
C. one of the reasons why students fail
D. what makes students fail to work hard

40. How can procrastination ruin a pupil's life?
A. Starting to do the work when you are expected to have finished
B. Doing the exercise not given by the teacher
C. Doing less important things first before accomplishing given work
D. Walking at a slower pace than expected

41. Poor time management is given in the passage as _____.
A. a contributer to the causes of procrastination
B. one of the causes of procrastination
C. the result of procrastination
D. the only cause of procrastination

42. For you to avoid procrastination, you need not only to plan what to do but also _____.
A. finish promptly
B. do it well
C. finish it hastily
D. do it at your own pace

43. Failure to plan can easily result into _____.
A. establishing your need to do work
B. slow speed of doing work
C. wastage of time
D. allowing others to plan for you

44. Why do you think procrastination is referred to as "the thief of time?"
A. It breeds laziness and leads to stealing
B. It is liked by children who steal
C. It is the best way to steal your own time
D. It denies you time to do useful work

45. Which of the four words below would **best** replace the word option as used in the passage?
A. Reserve B. Similar
C. Alternative D. Replacement

46. Worry and anxiety would **best** be avoided for _____.
A. we do not feel like doing any work
B. we have other problems related to our work
C. we have less work to do
D. we need to start and finish our work well

47. What does the writer think of overcoming procrastination?
A. It depends on how major it is
B. It is avoidable without much effort
C. It should be addressed only when it is too much
D. It is almost impossible

48. Reducing stress in your life _____.
A. will enable you work better
B. can make you get time off to relax
C. is the best way to set your goals
D. is as good as accepting procrastination

49. By motivating yourself, you should _____.
A. ensure you do not give yourself more work than you could do
B. get ideas from others on how they do the same to themselves
C. take care to watch a television programme after completing work
D. give yourself regular work and ensure you finish it

50. Which of the following would be the **best** title for this passage?
A. Living a stress free life
B. Effects and controls of procrastination
C. Robbers of time
D. Control of time and given work

PRECIOUS STAR EXAM SERIES

STANDARD 8 - YEAR 2015

MATHEMATICS {001}

Time : 2Hrs

READ THESE INSRUCTIONS CAREFULLY

1. *You have been given this question paper and a separate answer sheet. the question paper contains 50 questions.*
2. *Do any neccessary rough work in this paper.*
3. *When you have chosen your answer, mark it on the **ANSWER SHEET**,not in this question paper.*

HOW TO USE THE ANSWER SHEET

4. *Use an ordinary pencil only.*
5. *Make sure that you have written on the answer sheet.*

YOUR INDEX NUMBER
YOUR NAME
NAME OF YOUR SCHOOL

6. *By drawing a dark line inside the correct numbered boxes mark your full Index Number (i.e School Code Number and three- figure Candidate's Number) in the grid near the top of the answer sheet.*
7. *Do not make any marks outside the boxes.*
8. *Keep the sheet as clean as possible and **DO NOT FOLD IT.***
9. *For each of the questions 1 - 50 four answers are given. The answers are lettered **A, B, C, D**. In each case only **ONE** of the for answers is correct. Choose the correct answer.*
10. *On the answer sheet the correct answer is to be shown by drawing a dark line inside thde box in which the letter you have choosen is written.*

Example:-
In the Question booklet:

27. Convert 352 into a percentage
A. 352%
B. 351/5%
C. 3.52%
D. 35%
The correct answer is C (or)
On the answer sheet:
7. [A] [B] [C] [D] 17. [A] [B] [C] [D] 27. [A] [B] ~~[C]~~ [D] 33. [A] [B] [C] [D] 43. [A] [B] [C] [D]

In the second set, the box with letter A printed in it is marked.

11. *Your dark line **MUST** be within the box.*
12. *For each question **ONLY ONE** box is to be marked in each set of four boxes.*

This question paper consists of 6 printed pages.

- *Candidates should check the question paper to ensure that all the pages are printed as indicated and no questions are missing*

TURN OVER

1. Which of the following numbers is seventy million, nine hundred and sixty four thousand two hundred and five in figures?
A. 7096205
B. 7906205
C. 70964205
D. 70960425

2. What is the total value of **8** in the values of:-
8.7 - (0.07 + 0.65 + 1.3) ?
A. Hundredths
B. 0.68
C. 0.08
D. Thousandths

3. Round off **26,431** to the nearest ten thousand.
A. 30,000
B. 26,000
C. 20,000
D. 26,400

4. What is the value of:-
$\frac{1}{3}$ of $5\frac{1}{4} - 5\frac{1}{2} \div 4\frac{2}{5}$?

A. $1\frac{3}{4}$

B. $\frac{1}{2}$

C. $\frac{1}{3}$

D. $\frac{3}{5}$

5. Convert $12\frac{1}{2}$% to a ratio.
A. 1:4
B. 1:8
C. 12.5 :100
D. 8:3

6. What is the sum of the L.C.M and the G.C.D of **24, 36** and **60** ?
A. 360
B. 72
C. 372
D. 84

7. The following are properties of a rhombus. Which one is <u>not</u>?
A. All sides are equal and parallel
B. Opposite angles are equal
C. Diagonals bisect each other at 90^0
D. Diagonals are not equal

8.

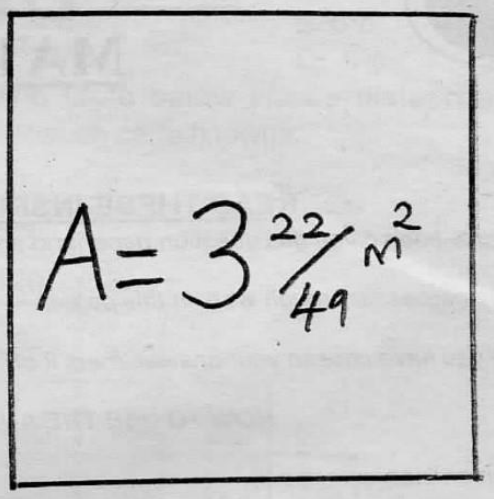

The figure below is a square. Its area is $3\frac{22}{49}$ m^2. Find its perimeter.

A. $13\frac{39}{49}$m

B. $7\frac{3}{7}$m

C. $1\frac{6}{7}$m

D. 13m

9.

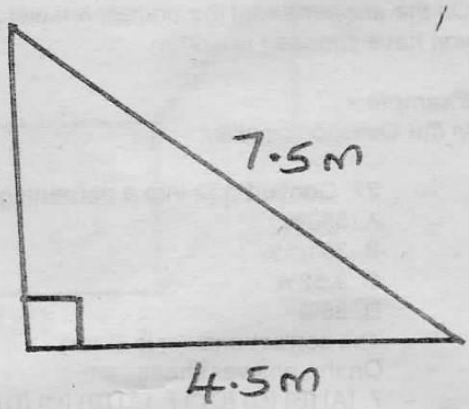

Find the area of the figure below.

A. $6m^2$
B. $13.5m^2$
C. $27m^2$
D. $15m^2$

10. Find the next number in the sequence below.
0.04, 0.09, 0.25, 0.49, _____
A. 0.36
B. 1.21
C. 0.81
D. 0.64

11. **Find the value of :-**

$$\frac{3p^2q - 2q^2r + 2r}{4r^2p}$$

If p = 3, q = 4, r = 2

A. $^1/_6$

B. $1\,^2/_3$

C. 1

D. 2

12. Mageto bought a pair of shoes at sh. 2700 after getting a discount of 10%. Calculate the price of the shoes before the discount.
A. 2650
B. 3700
C. 3000
D. 3500

13.

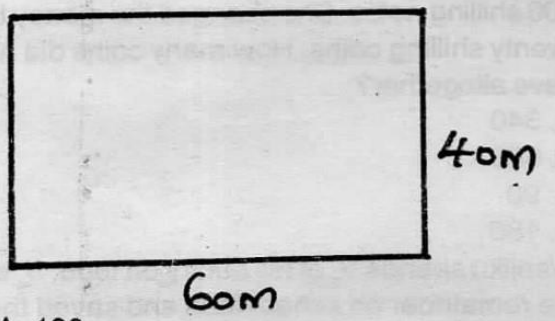

The figure below represents Kamau's plot of land. He intends to fence it using poles 2m apart leaving a gate of 4m wide. How many poles will he require?

A. 100
B. 101
C. 50
D. 99

14. Esther deposited sh. 10,000 in a bank which paid simple interest at the rate of 5% per annum. If she withdrew all the interest that had been earned during a duration of 2 years, how much did she withdraw?
A. Sh. 1000 B. Sh. 525
C. Sh. 1025 D. Sh. 500

15. What is the next fraction in the pattern?
4, $3\,^7/_8$, $3\,^3/_4$, $3\,^5/_8$, _____

A. $3\,^1/_2$

B. $3\,^1/_4$

C. 3

D. $3\,^3/_8$

16. A road 30km long is represented by 15cm on a map. What is the scale of the map?
A. 1:2000
B. 1:20000
C. 1:200000
D. 1:200

17.

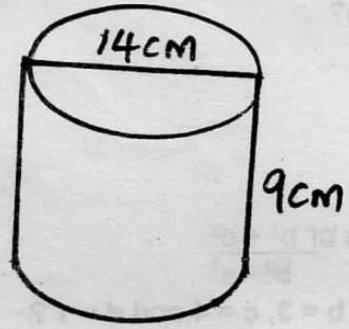

The diagram below is a cylindrical container. What is the volume of the container?

A. 1356
B. 396
C. 1386cm
D. 154cm

18. What is the value of **k** in:-

$$\frac{k-5}{3} + 3 = 4 \ ?$$

A. 8
B. 12
C. 2
D. 14

19. Nyatundo's family used three 500ml packets of milk daily. How many litres did the family use in February 2004?
A.42
B. 14.5
C. 3135
D. 43.5

20.

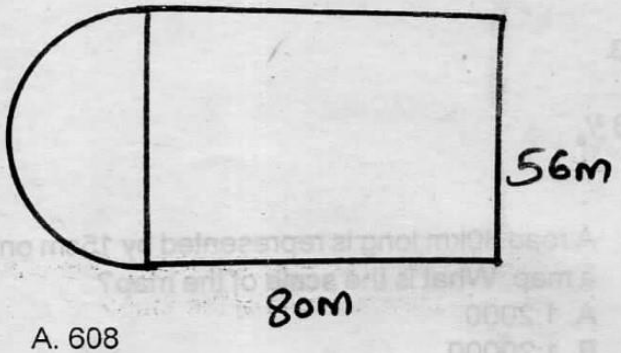

Kemuma went round the farm shown below twice. What distance did he cover?

A. 608
B. 304
C. 272
D. 136

21. Bosire bought a radio at sh. 6800 after being given 15% discount. What was the marked price of the radio?
A. 5780
B. 8000
C. 1020
D. 8400

22. What is the value of $\frac{b^2 + c^2}{b^2 - a^2}$ given that **a = 2, b = 3, c = 4** and **d = 1 ?**

A. $1\,^{12}/_{13}$

B. $1\,^{3}/_{4}$

C. $1\,^{2}/_{5}$

D. 5

23.

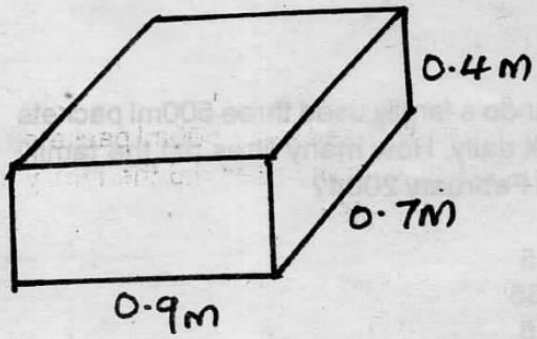

The diagram below is a rectangular water tank. What is the volume of the tank in cm^2?

A. 252
B. 252000
C. 2520
D. 25200

24. The hire purchase price of a motor bike was sh. 72,000. Kanyua paid a deposit of sh. 18000 and the remaining amount in 18 months. How much was he paying per month?
A. 4000
B. 54000
C. 3000
D. 3200

25. What is the value of:-

$\sqrt{7\,^{1}/_{9}} + (^{1}/_{3})^{2}$?

A. $7\,^{2}/_{9}$
B. $2\,^{7}/_{9}$
C. $2\,^{4}/_{9}$
D. 3

26. Four men did a piece of work for 12 days. How many more men were required to complete the work in 8 days?
A. 4
B. 20
C. 2
D. 6

27. Musa had three 1000 shilling notes, four 500 shilling notes, four 200 shilling notes and ten 100 shilling notes. She changed the money to twenty shilling coins. How many coins did he have altogether?
A. 340
B. 680
C. 90
D. 180

28. Wanjiku spends $^{1}/_{3}$ of his salary on food, $^{1}/_{4}$ of the remainder on school fees and saved the rest. If he saved sh. 3000, how much did he spend on foods?
A. 2000
B. 1000
C. 2100
D. 4000

29.

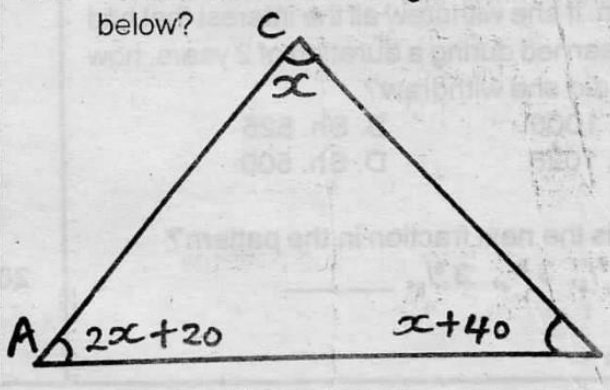

What is the value of angle **CBA** in the figure below?

A. 140^0 B. 120^0
C. 70^0 D. 80^0

30. Which one of the following measurements will be used to construct a right angled triangle?
A. 7cm 12cm 15cm
B. 9cm 12cm 15cm
C. 10cm 12cm 13cm
D. 4cm 5cm 6cm

31. **Simplify:-**
$4(2a - 3b) + 2(3a + 7b)$
A. $14a + 2b$
B. $14a - 2b$
C. $2a + 14b$
D. $2a - 14b$

32. Write **0.4** as a percentage?
A. 4%
B. 40%
C. 400%
D. 0.04%

33. A bus left Kisumu for Nairobi at 1350hrs on Monday. It took 16 hours to reach Nairobi. When did it reach Nairobi?
A. 5.50a.m Tuesday
B. 5.50 a.m Monday
C. 11.50a.m Monday
D. 11.50a.m Tuesday

34. **Work out:-**

$\sqrt{17\ ^{16}/_{25}}$

A. $17\ ^{4}/_{5}$

B. $^{21}/_{25}$

C. $4\ ^{1}/_{5}$
D. $311\ ^{106}/_{625}$

35.

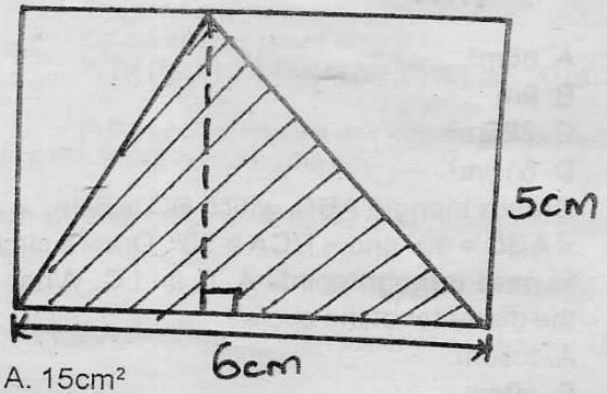

Find the area of the shaded part.

A. $15cm^2$
B. $30cm^2$
C. $7.5cm^2$
D. $10cm^2$

36. A lorry can carry 5.6tonnes of ballast. A load of 3.85 tonnes was put on it. How much more could it take?
A. 9.45
B. 1.75
C. 2.45
D. 10.45

37. A circle has a circumference of 13.2m. What is its area? (Take $\pi = {}^{22}/_{7}$)
A. $55.44cm^2$
B. $55.44m^2$
C. 13.86cm
D. $13.86m^2$

38. What is the value of :-
$^{1}/_{2}(^{5}/_{6} - ^{1}/_{3} \div ^{4}/_{9}) + ^{5}/_{8}$?
A. $^{7}/_{24}$ B. $^{2}/_{3}$
C. $^{13}/_{16}$ D. $^{17}/_{24}$

39. Jesee bought the following items from a kiosk.
2kg of sugar for sh. 120
1 $^{1}/_{2}$kg of meat @ sh. 160
2 loaves of bread @sh. 24
What balance did he receive if he paid for the items using 1000 shilling note?
A. Sh. 472
B. Sh. 552
C. Sh. 408
D. Sh. 592

40. **Solve the inequality:-**
$4.5y - 3 > 2.5y + 5$
A. $y < 4$ B. $y > 4$
C. $y > 1$ D. $y < 1$

41. What is the least number of passengers that can be carried by 15 cars, 20 nissans and 30 buses?
A. 60
B. 15
C. 5
D. 120

42. In a farm cows and goats are in the ratio 7:5 while goats and sheep are in the ratio 3:1. If there are 5 sheep, how many cows are there in the farm?
A. 5
B. 41
C. 15
D. 21

43. If a shopkeeper sells a dress for sh. 4590 he will make a loss of 10%. For how much should he sell the dress to make a 40% profit?
A. Sh. 5100
B. Sh. 4104
C. Sh. 6426
D. Sh. 7140

44. In the year 2008, February 20th was a Sunday. What day was March 16th the same year?
A. Thursday
B. Wednesday
C. Monday
D. Sunday

45. Gikaria can mop the floor of a classroom in 15 minutes. Jane can mop the same floor in 10 minutes. What fraction of the floor can both mop in 1 minute if they work together?

A. $^1/_6$

B. $^1/_{16}$

C. $^1/_{10}$

D. $^1/_2$

46. A salesman is paid a salary of sh. 6500 per month plus a 5 % commission of the sales he make. In one month he sold 300 books at sh. 350 a copy. How much did he earn that month?
A. 9750/=
B. 11,750/=
C. 3250/=
D. 5250/=

47. The temperature of a liquid was 16°c. It was heated until the temperature rose by 22°c. What was the reading on the thermometer after heating?
A. 4°c
B. 6°c
C. 38°c
D. -6°c

48. The table below shows distances in km between certain towns.

	A	B	C	D	E	F
B	120					
C	150	100				
D	180	150	130			
E	220	200	180	120		
F	240	210	190	130	90	

Onderi took 3hrs 45mins to travel from town **B** to town **E**. What was his average speed?
A. 53 $^1/_3$km/hr
B. 750km/hr
C. 66 $^2/_3$ km/hr
D. 64km/hr

49.

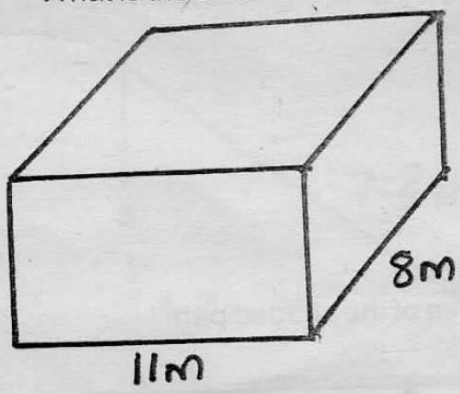

The volume of the closed tank below is 792m³. What is the total surface area of the tank?

A. 88m²
B. 9m
C. 225m²
D. 518m²

50. Draw a triangle **ABC** which **BC** is 6cm, < **ABC** = 60° and < **BCA** = 50°. Draw a circle to pass through points **A, B** and **C.** What is the diameter of the circle?
A. 3.5cm
B. 10cm
C. 9cm
D. 7cm

PRECIOUS STAR EXAM SERIES
MARKING SCHEME STD. 8 (001) 2015

MATHMATICS	ENGLISH	KISWAHILI	SCIENCE	SOCIAL STUDIES/ C. R. E	
1.C	1.A	1.C	1.B	1.A	51.C
2.C	2.D	2.B	2.C	2.D	52.D
3.A	3.B	3.D	3.D	3.D	53.C
4.B	4.B	4.A	4.A	4.C	54.C
5.B	5.A	5.B	5.C	5.A	55.C
6.C	6.D	6.D	6.C	6.B	56.A
7.A	7.D	7.C	7.B	7.B	57.C
8.B	8.D	8.B	8.A	8.D	58.D
9.B	9.C	9.C	9.C	9.C	59.C
10.C	10.B	10.B	10.A	10.D	60.D
11.C	11.B	11.D	11.A	11.C	61.B
12.C	12.B	12.A	12.A	12.B	62.B
13.D	13.C	13.D	13.B	13.D	63.A
14.A	14.B	14.C	14.C	14.C	64.A
15.A	15.D	15.B	15.B	15.D	65.A
16.C	16.C	16.D	16.B	16.B	66.A
17.C	17.A	17.C	17.D	17.B	67.D
18.A	18.A	18.B	18.D	18.B	68.A
19.D	19.C	19.B	19.C	19.A	69.B
20.A	20.B	20.C	20.B	20.D	70.D
21.B	21.B	21.C	21.B	21.B	71.A
22.D	22.A	22.A	22.A	22.D	72.D
23.B	23.A	23.B	23.B	23.A	73.C
24.C	24.B	24.D	24.A	24.A	74.D
25.B	25.B	25.A	25.C	25.D	75.A
26.C	26.B	26.B	26.B	26.D	76.B
27.A	27.A	27.C	27.C	27.D	77.D
28.A	28.C	28.D	28.D	28.B	78.C
29.C	29.D	29.D	29.D	29.B	79.C
30.B	30.D	30.C	30.C	30.C	80.A
31.A	31.B	31.D	31.A	31.D	81.B
32.B	32.B	32.B	32.A	32.D	82.C
33.A	33.D	33.A	33.A	33.B	83.C
34.C	34.A	34.D	34.B	34.B	84.D
35.D	35.D	35.A	35.D	35.A	85.A
36.B	36.C	36.B	36.C	36.C	86.B
37.D	37.C	37.C	37.D	37.D	87.B
38.B	38.B	38.D	38.B	38.D	88.C
39.D	39.A	39.C	39.C	39.A	89.B
40.B	40.A	40.D	40.C	40.A	90.C
41.A	41.B	41.A	41.D	41.D	
42.D	42.B	42.B	42.D	42.C	
43.D	43.C	43.C	43.D	43.D	
44.C	44.D	44.B	44.B	44.D	
45.A	45.C	45.D	45.B	45.B	
46.B	46.B	46.A	46.D	46.A	
47.C	47.D	47.D	47.A	47.C	
48.A	48.B	48.C	48.A	48.C	
49.B	49.D	49.B	49.B	49.A	
50.D	50.B	50.A	50.D	50.A	

PRECIOUS STAR EXAM SERIES
DARASA LA NANE 2015
(001)

KISWAHILI
SEHEMU YA PILI:
INSHA

Muda : Dakika 40

NAMBA YAKO YA MTIHANI	
JINA LAKO	
JINA LA SHULE YAKO	

SOMA MAAGIZO HAYA KWA MAKINI

1. Kwenye nafasi zilizoachwa hapo juu andika namba yako kamili ya mtihani, jina lako na jina la shule yako.
2. Fungua karatasi hii, soma kichwa cha insha kwa makini na uandike insha yako kwenye nafasi ulioachiwa.

Kijitabu hiki kina kurasa 4 zilizopigwa chapa.

Umepewa dakika 40 kuandika insha yako.

Andika insha ya kuvutia ukifuata maelezo yafuatayo .

MWANDIKIE MWALIMU WAKO WA DARASA BARUA UKIMFAHAMISHA SABABU YAKO YA KUCHELEWA KUFUNGUA SHULE

PRECIOUS STAR EXAM SERIES
STANDARD EIGHT 2015
(001)

ENGLISH
SECTION B:
COMPOSITION

Time : 40 minutes

YOUR INDEX NUMBER	
YOUR NAME	
NAME OF YOUR SCHOOL	

READ THESE INSTRUCTION CAREFULLY

1. In the space provided above, write your full index number, your name and the name of your school

2. Open this paper, read the composition subject carefully and write your composition on the lines provided.

This question consist of 4 printed pages.

You have 40 minutes to write your composition

Write an interesting composition beginning with these words.

Though we had been practising regularly throughout the term, the day was a big disappointment as